1.

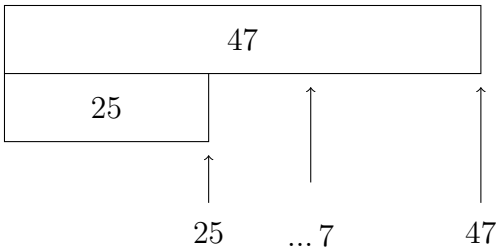

Complete the calculation 47 - 25 = ...

   You **must** show your workings out.

	T	O
-		

40			7
20			5

2.

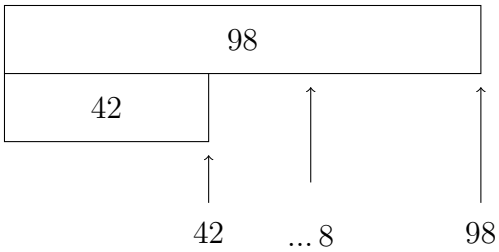

Complete the calculation 98 - 42 = ...

   You **must** show your workings out.

	T	O
-		

90			8
40			2

3.

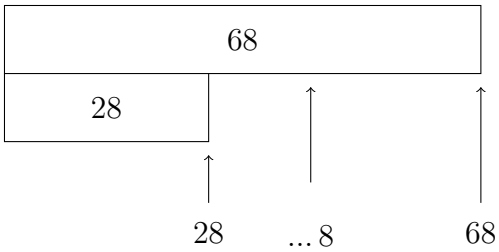

Complete the calculation 68 - 28 = ...

   You **must** show your workings out.

	T	O
-		

60			8
20			8

4.

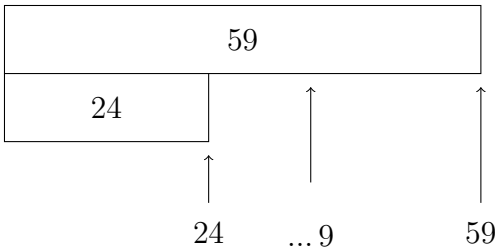

Complete the calculation 59 - 24 = ...

   You **must** show your workings out.

	T	O
-		

50			9
20			4

Answers

1. 22
2. 56
3. 40
4. 35