1.

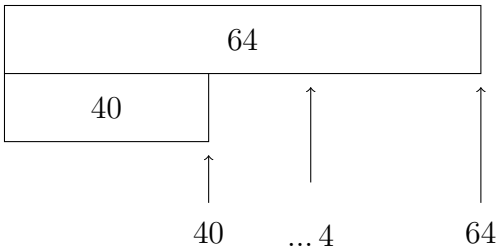

Complete the calculation 64 - 40 = ...

   You **must** show your workings out.

	T	O
-		

60		4
40		

2.

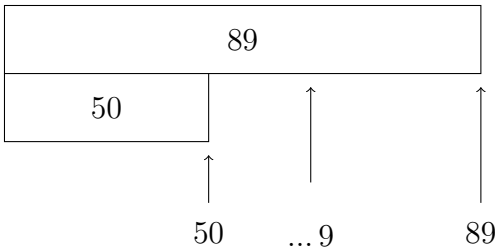

Complete the calculation 89 - 50 = ...

   You **must** show your workings out.

	T	O
-		

80		9
50		

3.

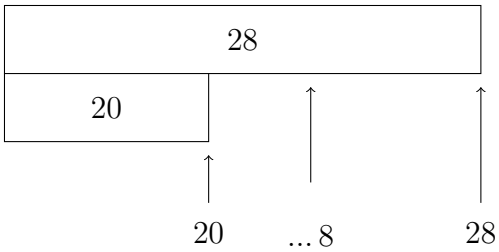

Complete the calculation 28 - 20 = ...

   You **must** show your workings out.

	T	O
-		

20		8
20		

4.

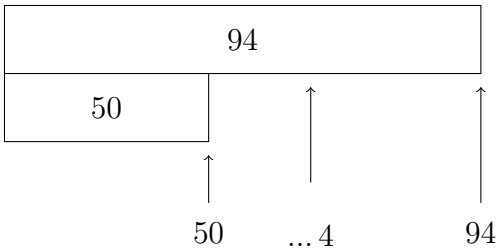

Complete the calculation 94 - 50 = ...

   You **must** show your workings out.

	T	O
-		

90		4
50		

Answers

1. 24
2. 39
3. 8
4. 44