1. Complete these calculations

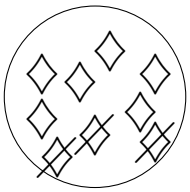

(i) 9 - 3 = ...

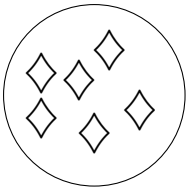

(ii) 6 - 5 = ...

2. Complete these calculations

(i) 7 - 5 = ...

✓ ✓ ✓ ✓ ✓ ✓ ✓

✗ ✗ ✗ ✗ ✗

(ii) 8 - 2 = ...

✓ ✓ ✓ ✓ ✓ ✓ ✓ ✓

3.

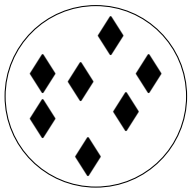

Complete this calculation.

You may use either diagram to help you.

(i) 7 - 4 = ...

✓ ✓ ✓ ✓ ✓ ✓ ✓

4. Complete this calculation 6 - 4 = ...

5.

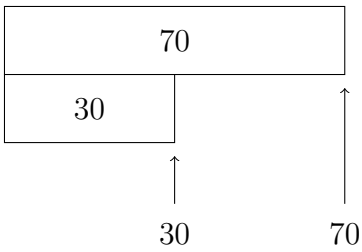

Complete the calculation 70 - 30 = ...

You **must** show your workings out.

	T	O
-		

70	
30	

6. Complete the calculation 90 - 50 = ...

7.

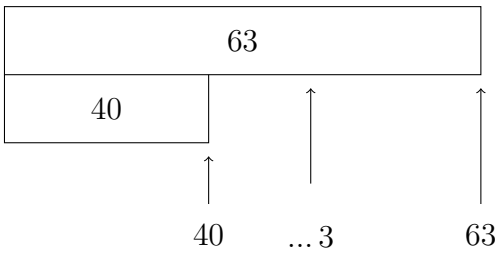

Complete the calculation 63 - 40 = ...

You **must** show your workings out.

	T	O
-		

60		3
40		

8. Complete the calculation 58 - 30 = ...

9.

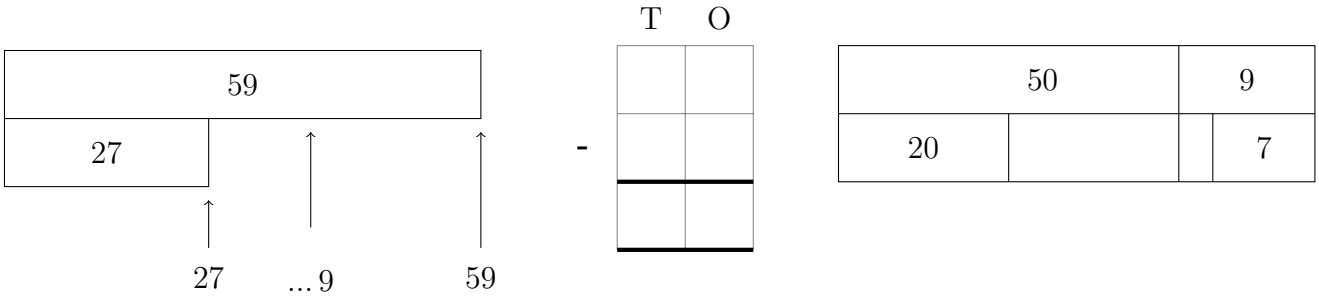

Complete the calculation 59 - 27 = ...

   You **must** show your workings out.

10. Complete the calculation 79 - 26 = ...

11.

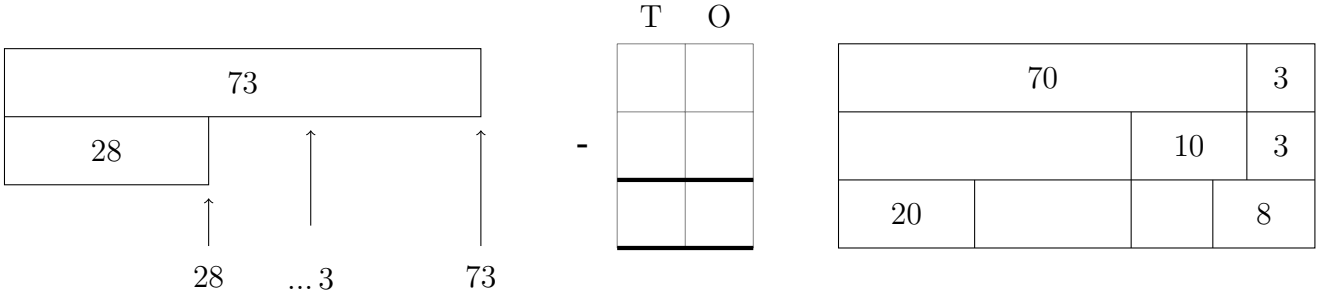

Complete the calculation 73 - 28 = ...

    You **must** show your workings out.

12. Complete the calculation 92 - 58 = ...

13.

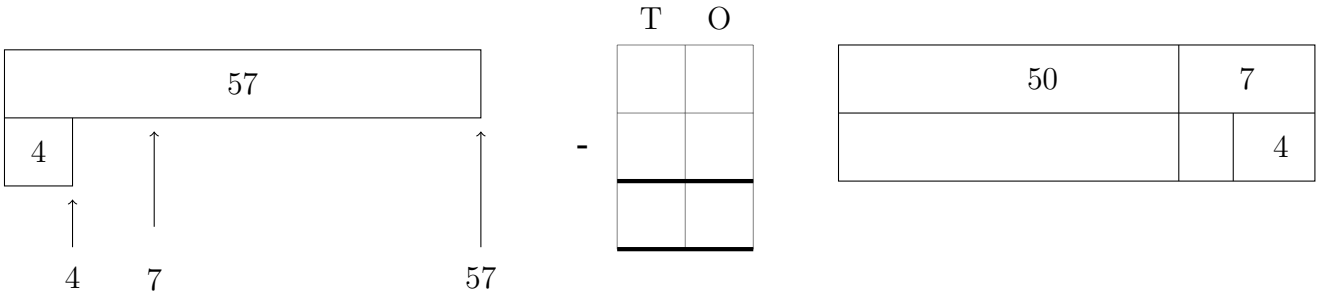

Complete the calculation 57 - 4 = ...

    You **must** show your workings out.

14. Complete the calculation 29 - 5 = ...