1.

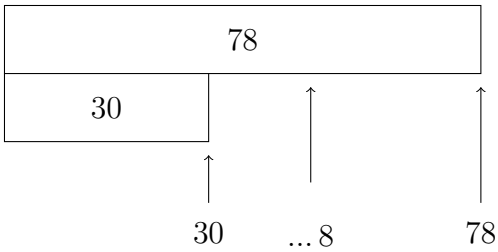

Complete the calculation 78 - 30 = ...

   You **must** show your workings out.

	T	O
-		

70		8
30		

2.

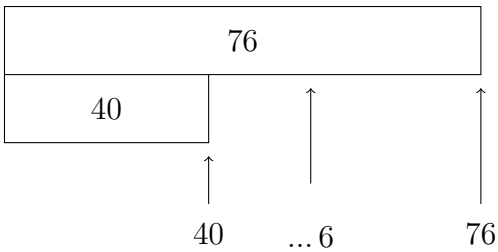

Complete the calculation 76 - 40 = ...

   You **must** show your workings out.

	T	O
-		

70		6
40		

3.

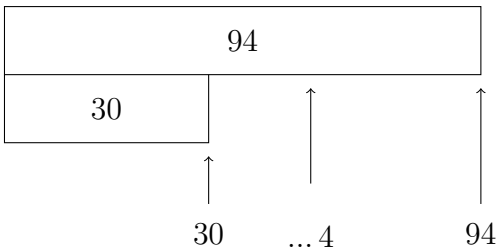

Complete the calculation 94 - 30 = ...

   You **must** show your workings out.

	T	O
-		

90		4
30		

4.

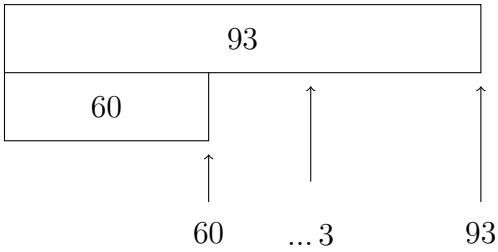

Complete the calculation 93 - 60 = ...

   You **must** show your workings out.

	T	O
-		

90		3
60		

Please turn over for more questions and answers

5.

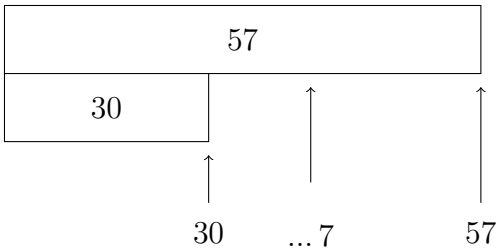

Complete the calculation 57 - 30 = ...

   You **must** show your workings out.

	T	O
-		

50		7
30		

6.

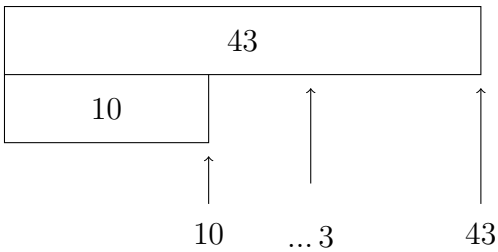

Complete the calculation 43 - 10 = ...

   You **must** show your workings out.

	T	O
-		

40		3
10		

7.

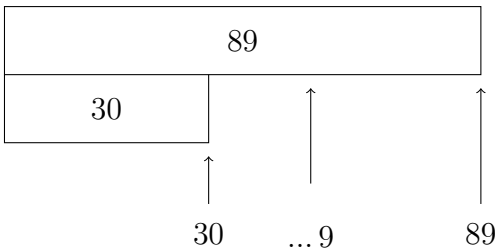

Complete the calculation 89 - 30 = ...

   You **must** show your workings out.

	T	O
-		

80		9
30		

8.

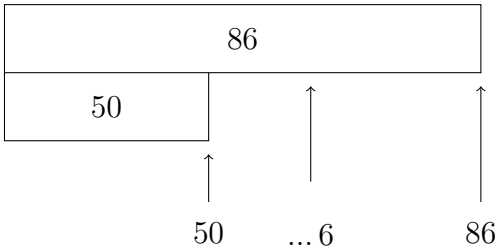

Complete the calculation 86 - 50 = ...

   You **must** show your workings out.

	T	O
-		

80		6
50		

Answers Q1: 48, Q2: 36, Q3: 64, Q4: 33, Q5: 27, Q6: 33, Q7: 59, Q8: 36