1.

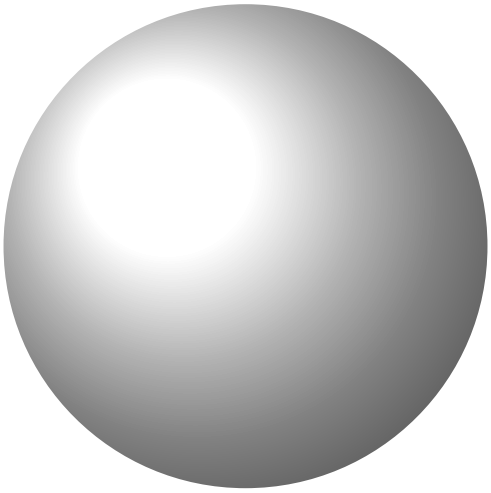

Write down the name of this solid.

1. .....

SRS Learning Limited

2.

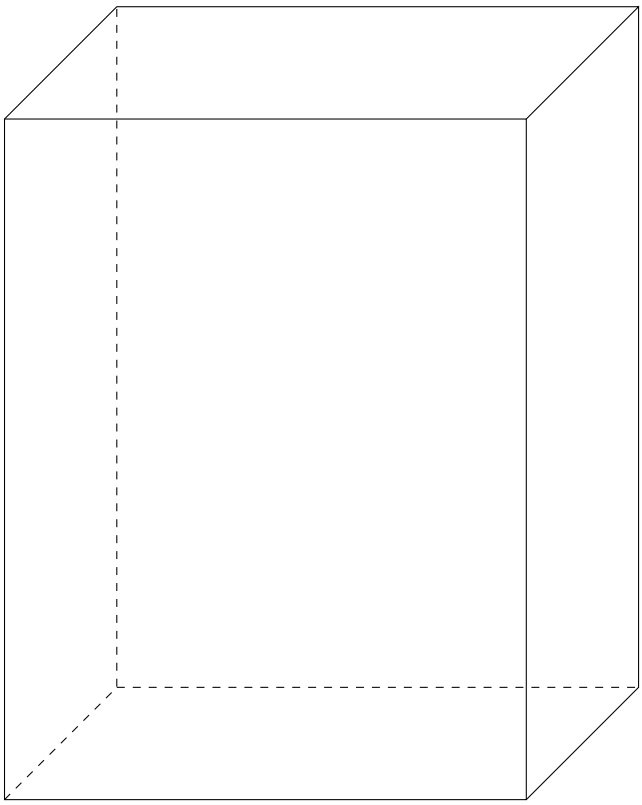

Write down the name of this solid.

2. .....

3.

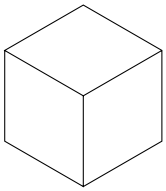

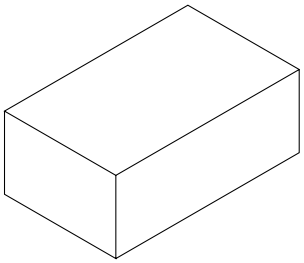

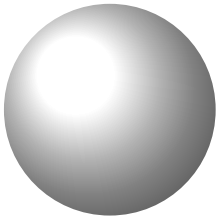

Write down the names of these solids.

....

4.

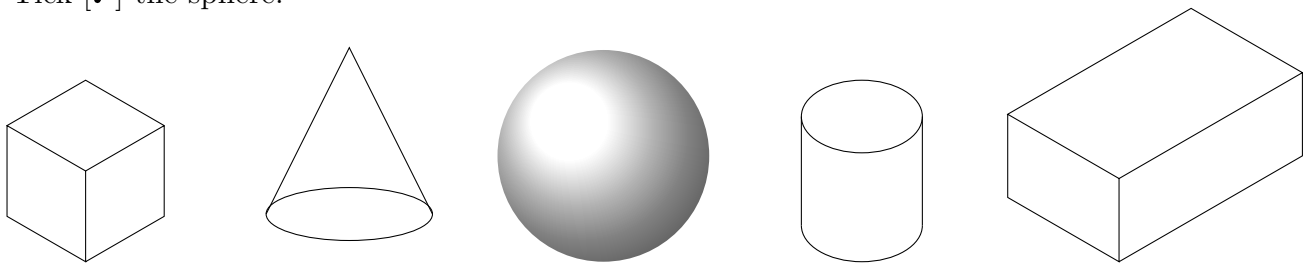

Tick [✔] the sphere.

[ ] [ ] [ ] [ ] [ ]

SRS Learning Limited

Answers

1.

2.

3.

4.

1. . . . **sphere** . . .

2. . . . **cuboid** . . .

3. **cube, cuboid, sphere**

4. **3rd picture**