1.

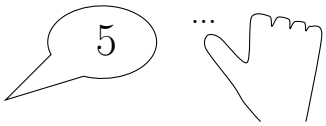

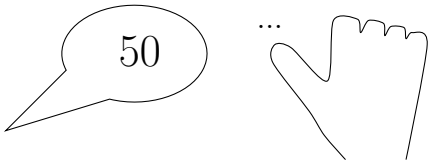

Complete the calculation 50 + 10 = ...

You may either work out 5 + 1 = ... or count on 10

.... and then adjust 50 + 10 = ...

2. Complete the calculation 70 + 20 = ...

You may either work out 7 + 2 = ...

.... and then adjust 70 + 20 = ...

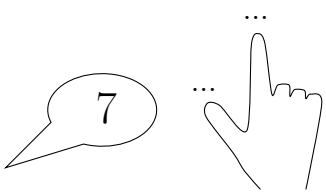

or count on in 10's

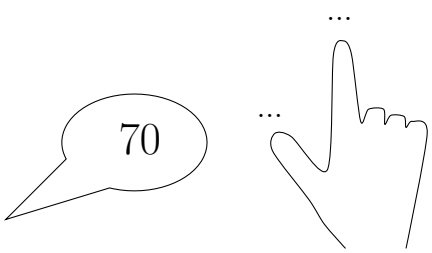

3. Complete the calculation 50 + 30 = ...

You may either work out 5 + 3 = ...

.... and then adjust 50 + 30 = ...

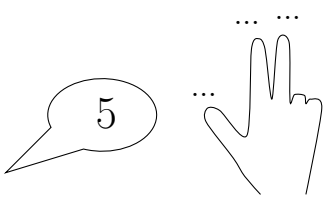

or count on in 10's

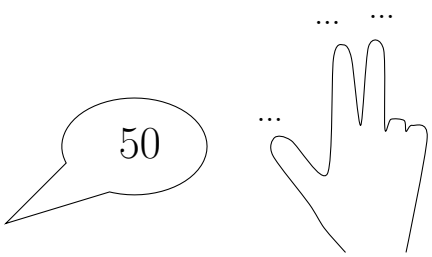

4. Complete the calculation 40 + 40 = ...

You may either work out 4 + 4 = ...

.... and then adjust 40 + 40 = ...

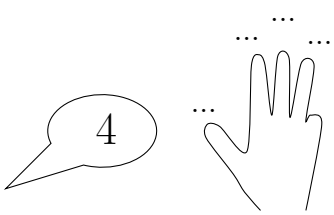

or count on in 10's

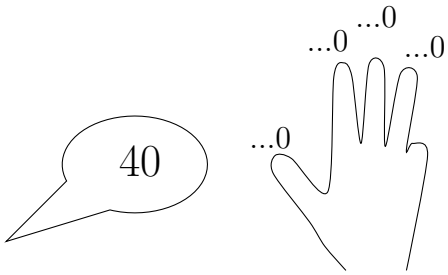

Answers

1. 60
2. 90
3. 80
4. 80