1. Complete the calculation 40 + 60 = ...

   You **must** show your workings out.

TENS	tens

↑ ↑

....

	T	O
+		

TENS	tens

2. Complete the calculation 30 + 30 = ...

   You **must** show your workings out.

TENS	tens

↑ ↑

....

	T	O
+		

TENS	tens

3. Complete the calculation 50 + 40 = ...

   You **must** show your workings out.

TENS	tens

↑ ↑

....

	T	O
+		

TENS	tens

4. Complete the calculation 20 + 40 = ...

   You **must** show your workings out.

TENS	tens

↑ ↑

....

	T	O
+		

TENS	tens

Turn over for more questions and answers

5. Complete the calculation 70 + 30 = ...
   You **must** show your workings out.

TENS	tens

↑ ↑
....

	T	O
+		

TENS	tens

6. Complete the calculation 20 + 60 = ...
   You **must** show your workings out.

TENS	tens

↑ ↑
....

	T	O
+		

TENS	tens

7. Complete the calculation 20 + 30 = ...
   You **must** show your workings out.

TENS	tens

↑ ↑
....

	T	O
+		

TENS	tens

8. Complete the calculation 60 + 30 = ...
   You **must** show your workings out.

TENS	tens

↑ ↑
....

	T	O
+		

TENS	tens

Answers Q1: 100, Q2: 60, Q3: 90, Q4: 60 Q5: 100, Q6: 80, Q7: 50, Q8: 90