1. Complete the calculation 20 + 79 = ...

   You **must** show your workings out.

TENS	tens	ones
.....	.....	.....

	T	O
+		

TENS	tens	ones

2. Complete the calculation 25 + 40 = ...

   You **must** show your workings out.

TENS	tens	ones
.....	.....	.....

	T	O
+		

TENS	tens	ones

3. Complete the calculation 30 + 66 = ...

   You **must** show your workings out.

TENS	tens	ones
.....	.....	.....

	T	O
+		

TENS	tens	ones

4. Complete the calculation 52 + 30 = ...

   You **must** show your workings out.

TENS	tens	ones
.....	.....	.....

	T	O
+		

TENS	tens	ones

Turn over for more questions and answers

5. Complete the calculation 23 + 70 = ...
   You **must** show your workings out.

TENS	tens	ones
↑	↑	↑
.....	.....	.....

	T	O
+		

TENS	tens	ones

6. Complete the calculation 59 + 30 = ...
   You **must** show your workings out.

TENS	tens	ones
↑	↑	↑
.....	.....	.....

	T	O
+		

TENS	tens	ones

7. Complete the calculation 47 + 20 = ...
   You **must** show your workings out.

TENS	tens	ones
↑	↑	↑
.....	.....	.....

	T	O
+		

TENS	tens	ones

8. Complete the calculation 40 + 55 = ...
   You **must** show your workings out.

TENS	tens	ones
↑	↑	↑
.....	.....	.....

	T	O
+		

TENS	tens	ones

Answers Q1: 99, Q2: 65, Q3: 96, Q4: 82, Q5: 93, Q6: 89, Q7: 67, Q8: 95