1.

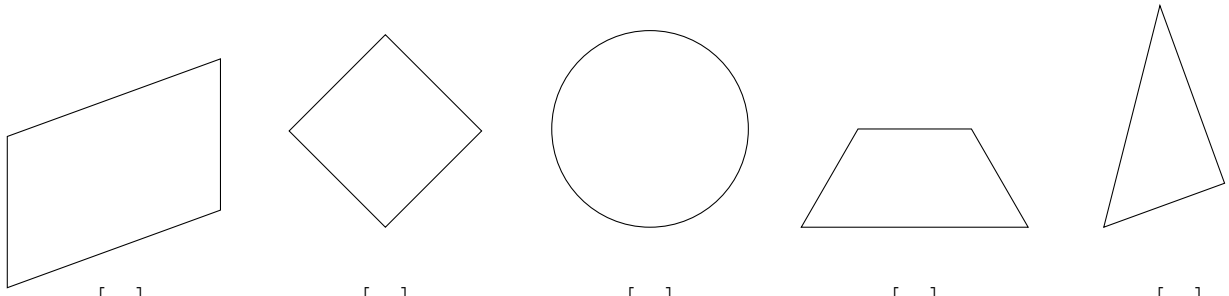

Tick [✔] the triangle.

[ ] [ ] [ ] [ ] [ ]

2.

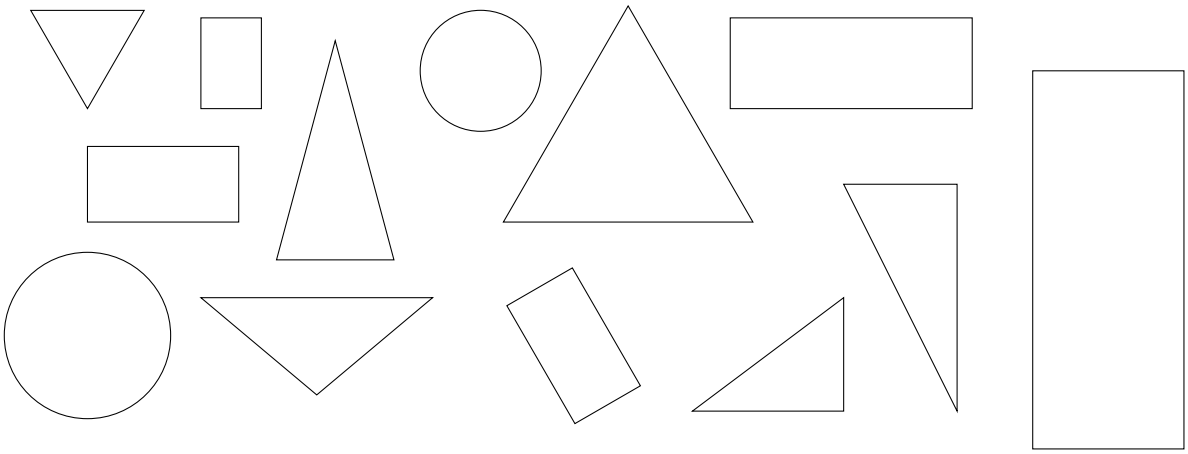

Write down the number of triangles drawn.

2. .....

3.

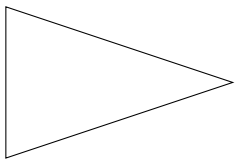

Write down the name of this shape.

3. .....

Answers

1.

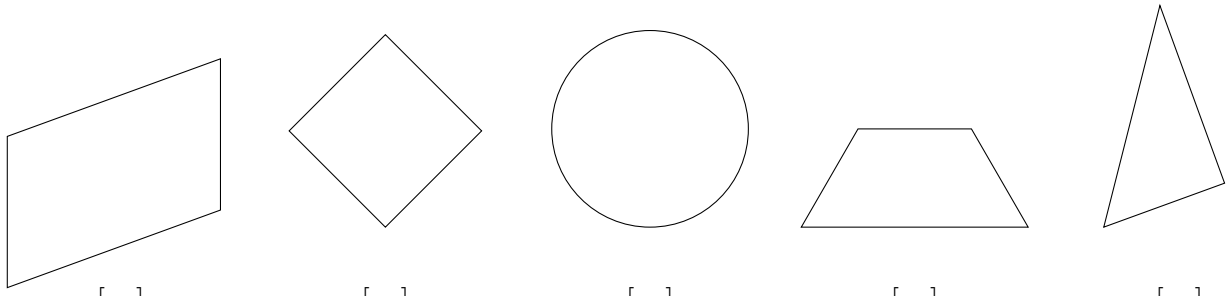

Tick [✔] the triangle.

[ ] [ ] [ ] [ ] [ ]

5th picture

2.

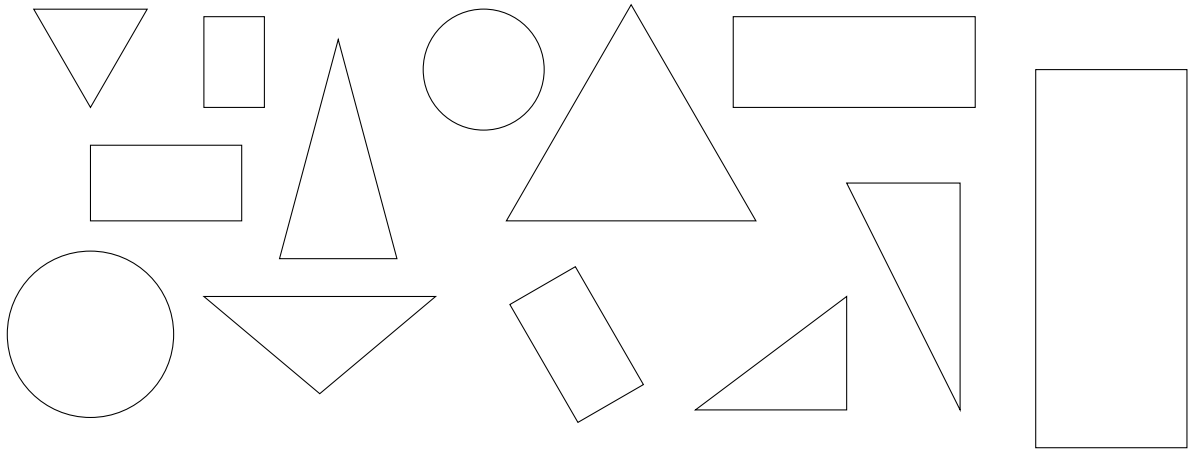

Write down the number of triangles drawn.

2. .....**6**.....

3.

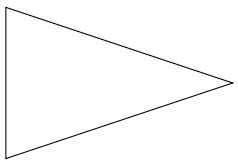

Write down the name of this shape.

3. ..**triangle**..