1.

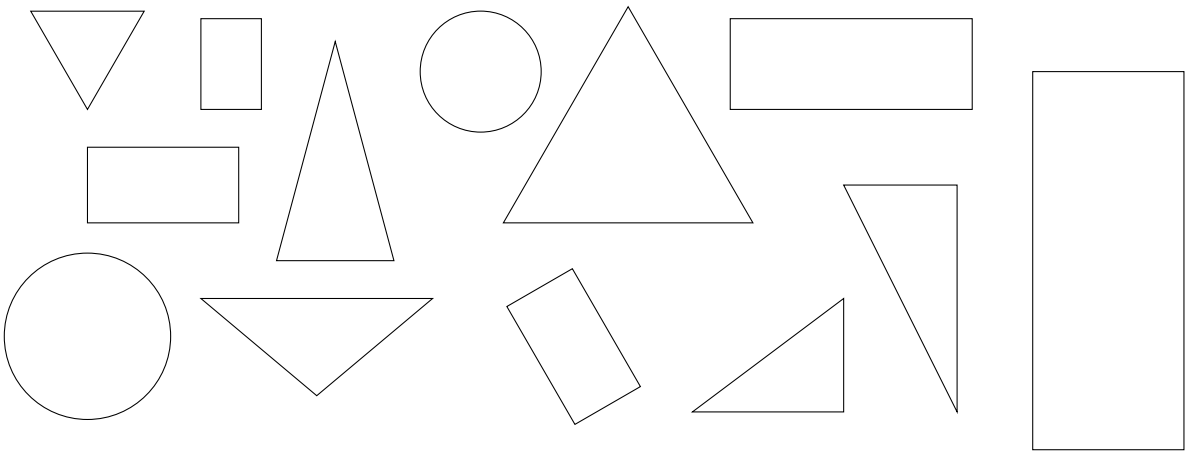

Write down the number of circles drawn.

1. .....

2.

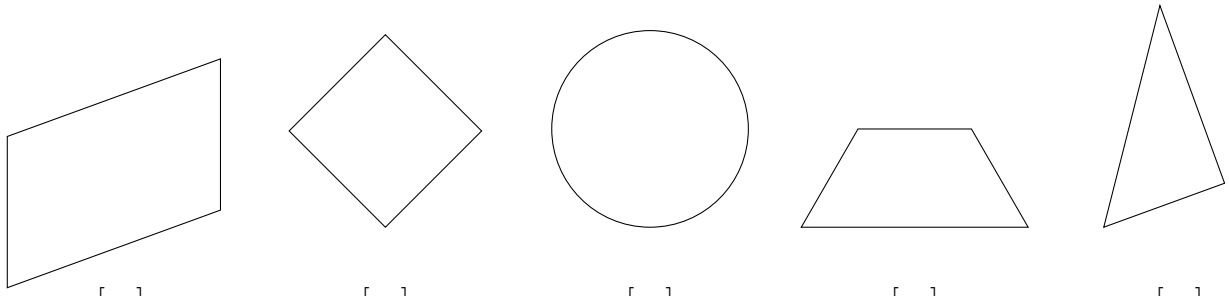

Tick [✔] the circle.

[ ] [ ] [ ] [ ] [ ]

SRS Learning Limited

Answers

1.

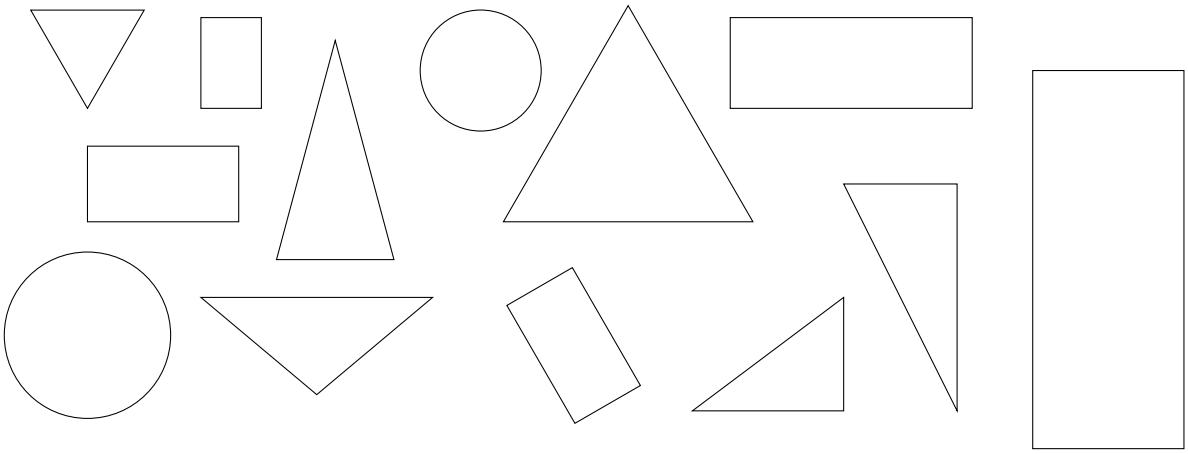

Write down the number of circles drawn.

1. .....**2**.....

2.

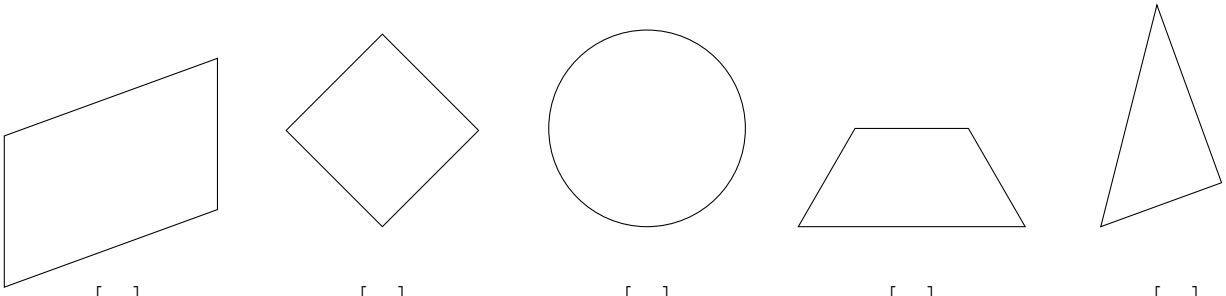

Tick [✔] the circle.

[ ] [ ] [ ] [ ] [ ]

3rd picture