1.

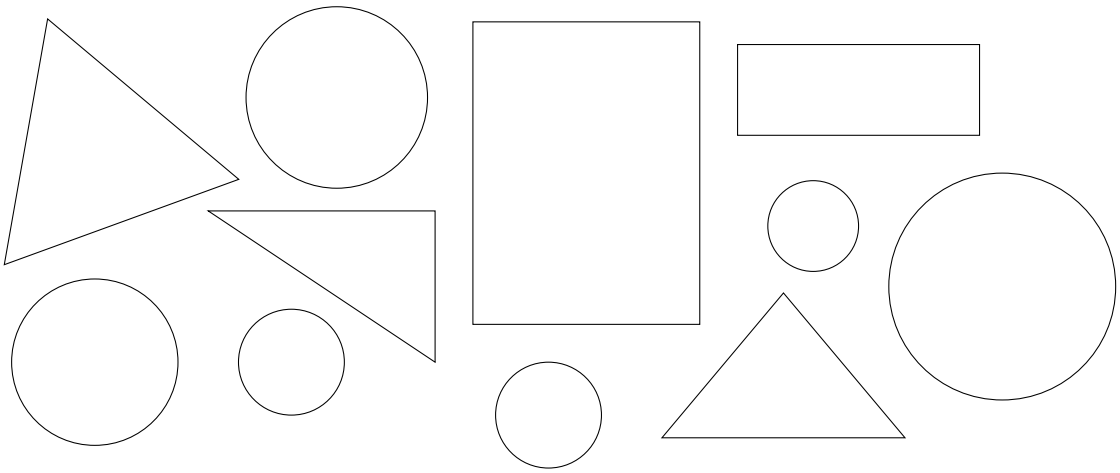

Write down the number of circles drawn.

1. .....

2.

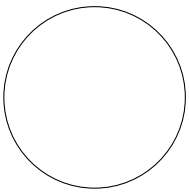

Write down the name of this shape.

2. .....

2D (2) Q1 6, Q2 circle, Q3 the 5th shape, Q4 3 and 4,

1.

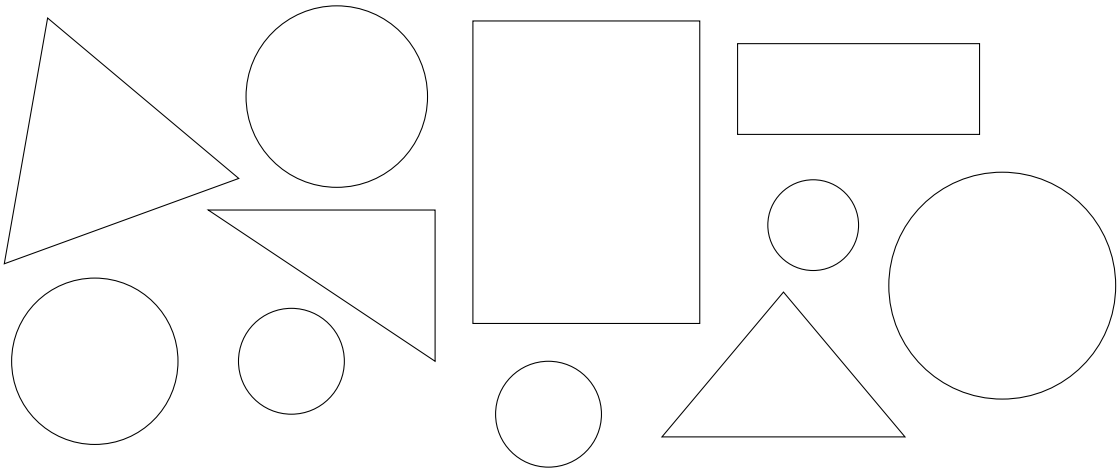

Write down the number of circles drawn.

1. .....

2.

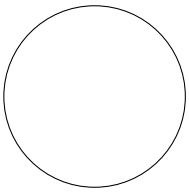

Write down the name of this shape.

2. .....

3.

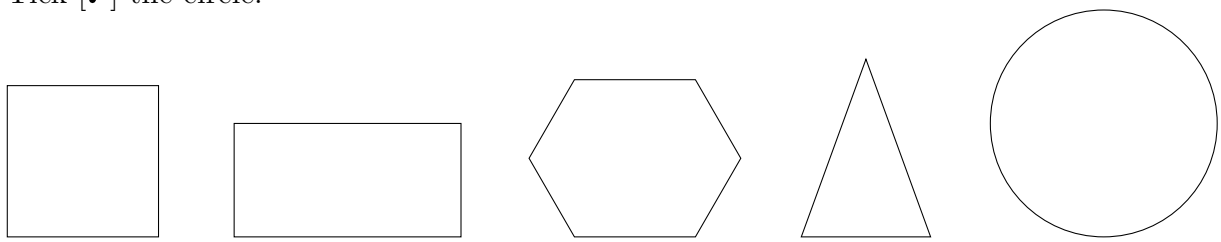

Tick [✔] the circle.

[ ] [ ] [ ] [ ] [ ]

4.

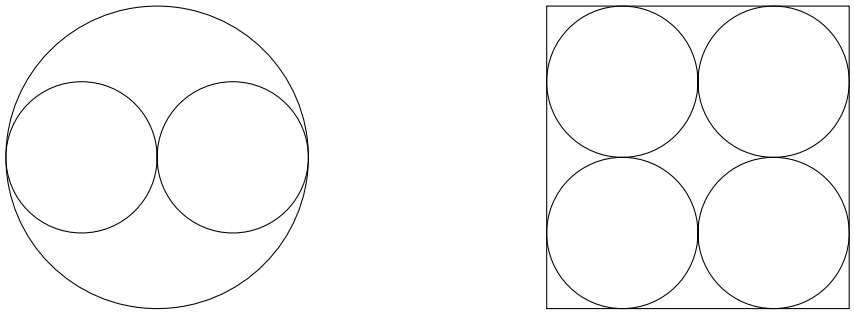

Write down the number of circles in each pattern.

..... circles ..... circles

3.

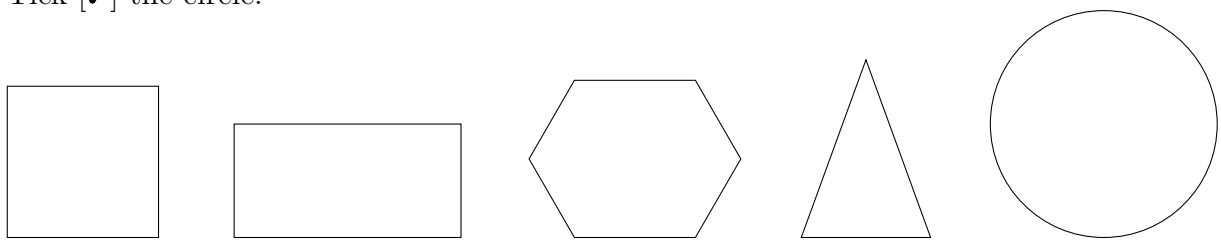

Tick [✔] the circle.

[ ] [ ] [ ] [ ] [ ]

4.

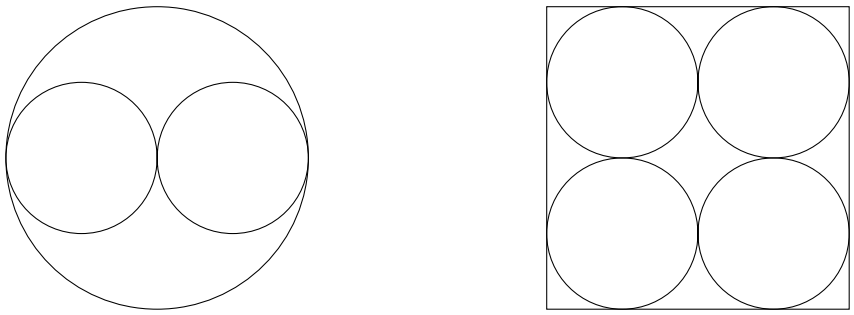

Write down the number of circles in each pattern.

..... circles ..... circles