1.

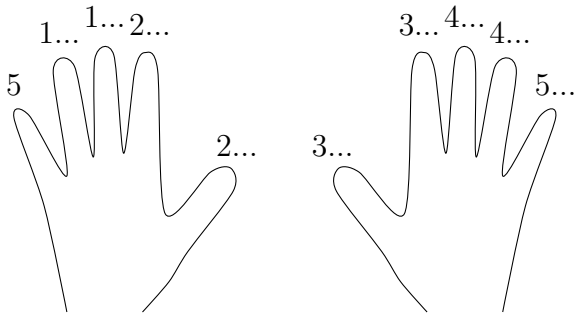

Some people like to use their fingers and thumbs to count on in multiples of 5.

Complete $20 \div 5 =$ ....

2.

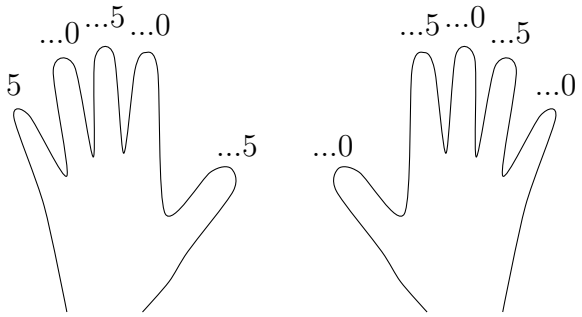

Some people like to use their fingers and thumbs to count on in multiples of 5.

Complete $35 \div 5 =$ ....

3.

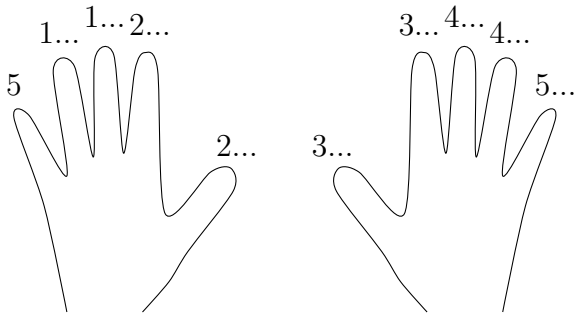

Some people like to use their fingers and thumbs to count on in multiples of 5.

Complete $50 \div 5 =$ ....

4.

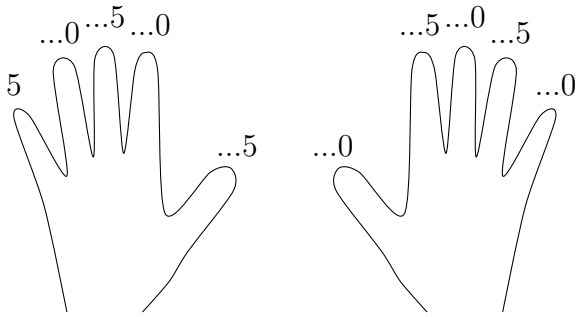

Some people like to use their fingers and thumbs to count on in multiples of 5.

Complete $25 \div 5 =$ ....

Answers

1. 4
2. 7
3. 10
4. 5