1.

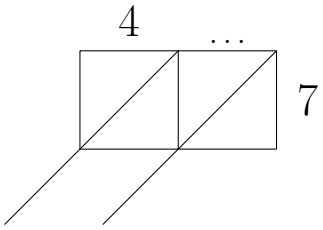

Work out 48×7

   You may use the 7's row of the times table grid:

   You **must** show your workings out.

×	2	3	4	5	6	7	8	9
7	14	21	28	35	42	49	56	63

4	0	×	7	=			
	...	×	7	=			
4	8	×	7	=			

← *hint* $4 \times 7 = \ldots$

1. .....

2.

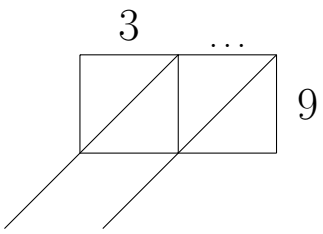

Work out 39×9

You may use the 9's row of the times table grid:

×	2	3	4	5	6	7	8	9
9	18	27	36	45	54	63	72	81

You **must** show your workings out.

3	0	×	9	=			
	...	×	9	=			
3	9	×	9	=			

← *hint* $3 \times 9 = \ldots$

2. .....

3.

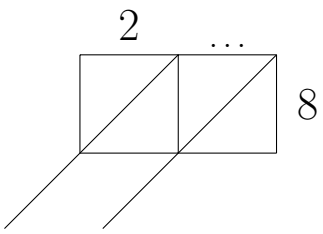

Work out 26×8

You may use the 8's row of the times table grid:

×	2	3	4	5	6	7	8	9
8	16	24	32	40	48	56	64	72

You **must** show your workings out.

2	0	×	8	=			
	...	×	8	=			
2	6	×	8	=			

← *hint* $2 \times 8 = \ldots$

3. .....

4.

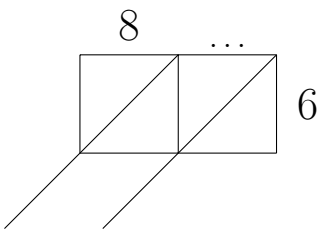

Work out 88×6

You may use the 6's row of the times table grid:

×	2	3	4	5	6	7	8	9
6	12	18	24	30	36	42	48	54

You **must** show your workings out.

8	0	×	6	=			
	...	×	6	=			
8	8	×	6	=			

← *hint* $8 \times 6 = \ldots$

4. .....

Answers

1. 336
2. 351
3. 208
4. 528