1. A caterpillar has half the number of legs on each side
and a butterfly has half the number of spots on each side.
Complete these diagrams and calculations.

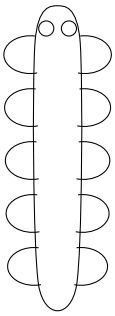

half of 10 = ...

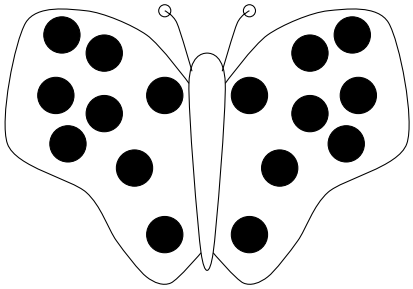

half of 16 = ...

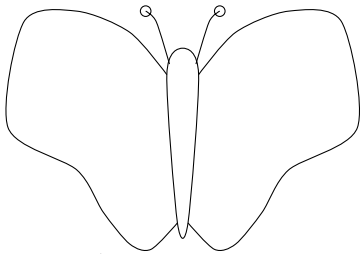

$\frac{1}{2}$ of 12 = ...

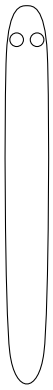

half of 14 = ...

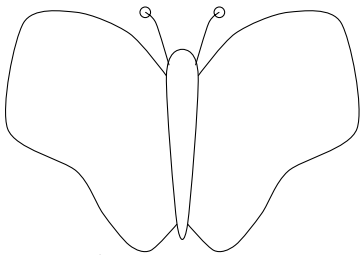

$\frac{1}{2}$ of 18 = ...

---

fractionOF (2) answers Q1 top 5, 8, 6 bottom 7, 9 Q2 4, 7, 9, 6

---

1. A caterpillar has half the number of legs on each side
and a butterfly has half the number of spots on each side.
Complete these diagrams and calculations.

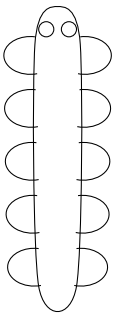

half of 10 = ...

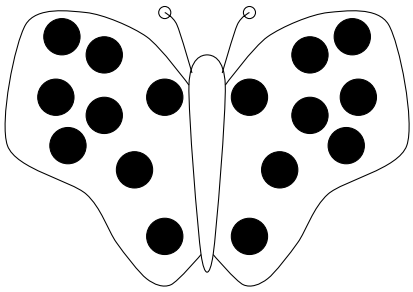

half of 16 = ...

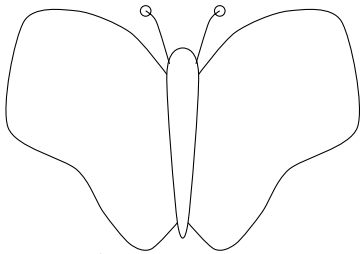

$\frac{1}{2}$ of 12 = ...

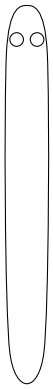

half of 14 = ...

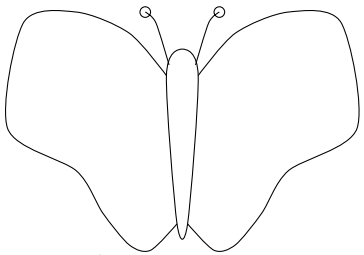

$\frac{1}{2}$ of 18 = ...

2.

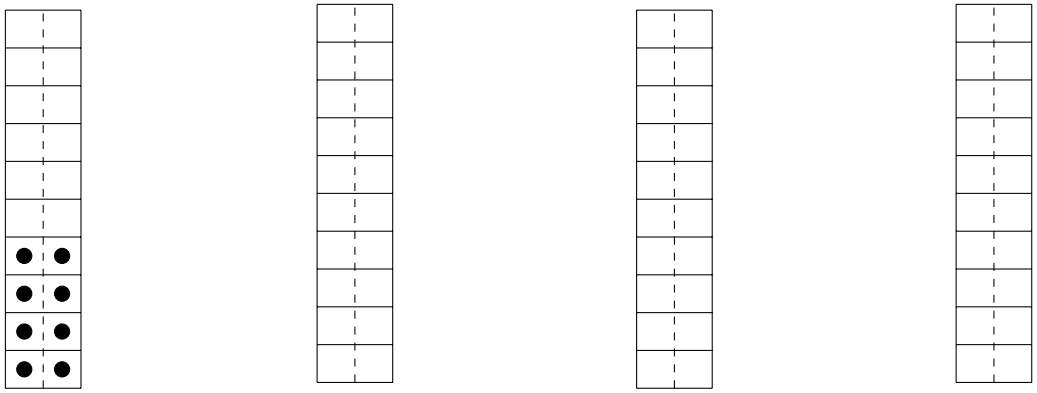

Draw half the dots on each side of the box.

   The first diagram is completed for you.

$\frac{1}{2}$ of 8 = ... half of 14 = ... $\frac{1}{2}$ of 18 = ... half of 12 = ...

2.

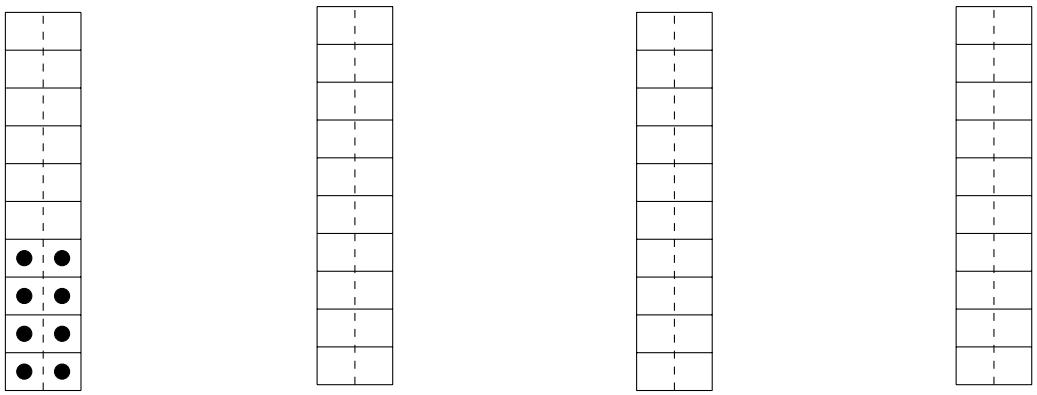

Draw half the dots on each side of the box.

   The first diagram is completed for you.

$\frac{1}{2}$ of 8 = ... half of 14 = ... $\frac{1}{2}$ of 18 = ... half of 12 = ...