1. Share 12 between A and B in the ratio 2 : 1

A : B

Complete: A gets ..... and B gets .....

2. Share 30 between A and B in the ratio 3 : 2

A : B

Complete: A gets ..... and B gets .....

---

ratio (2) answers Q1: 8 and 4, Q2: 18 and 12, Q3: 6 and 18, Q4: 15 and 20

---

1. Share 12 between A and B in the ratio 2 : 1

A : B

Complete: A gets ..... and B gets .....

2. Share 30 between A and B in the ratio 3 : 2

A : B

Complete: A gets ..... and B gets .....

3. Share 24 between A and B in the ratio 1 : 3

A : B

Complete: A gets ..... and B gets .....

4. Share 35 between A and B in the ratio 3 : 4

A : B

Complete: A gets ..... and B gets .....

3. Share 24 between A and B in the ratio 1 : 3

A : B

Complete: A gets ..... and B gets .....

4. Share 35 between A and B in the ratio 3 : 4

A : B

Complete: A gets ..... and B gets .....