No calculator

1. You may use the diagrams to help you answer these questions.

(a)

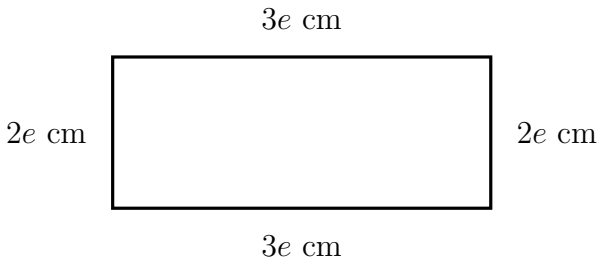

Diagram NOT accurately drawn

Work out the value of P

$P = 10e$

$e = 7$

Perimeter = $10e$ cm

(b)

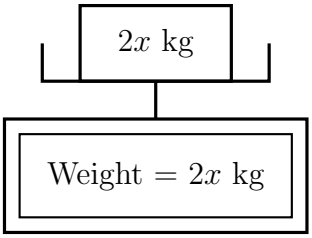

Work out the value of W

$W = 2x$

$x = 15$

(c)

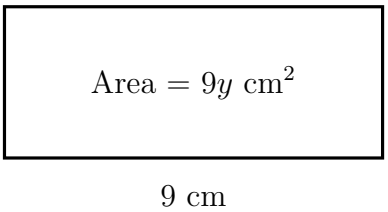

Diagram NOT accurately drawn

Work out the value of A

$A = 9y$

$y = 6$

{You may use the word and algebra problems to help you answer these questions.}

(d) $C = 7w$

$w = 3$

Work out the value of C.

Algebra knitting shop receipt

Wool

quantity 7 at £ w £ $7w$

$w = 3$

What is the total cost?

(e) u = 5w

w = 7

Work out the value of u

Wiktor is w years old.

Ulf is five times as old as Wiktor.

w = 7

How old is Ulf?

(f) $n = 7t$

$t = 10$

Work out the value of n

A hotel buys 7 packs of t hand towels.

Number of towels the hotel buys = 7t

$t = 10$

How many towels did the hotel buy?

To see licence visit http://creativecommons.org/licenses/by-nc-nd/4.0/. SRS Learning Limited

2. {No calculator: Students may use the diagrams / algebra and word problems to help them.}

(a)

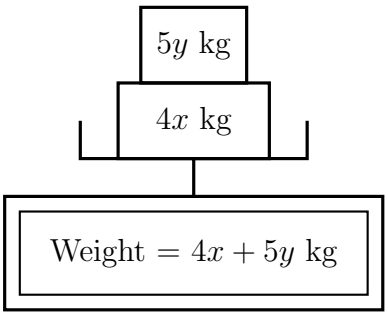

Work out the value of W

$W = 4x + 5y$

$x = 3$

$y = 6$

(b)

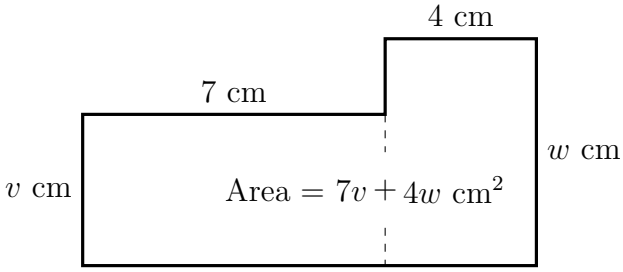

Diagram NOT accurately drawn

$A = 7v + 4w$

$v = 3$

$w = 5$

Work out the value of A

(c)

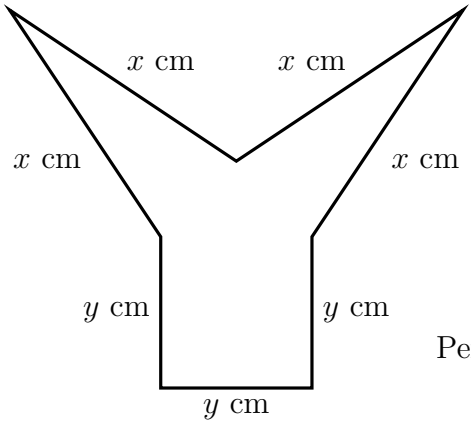

Diagram NOT accurately drawn

$P = 4x + 3y$

$x = 5$

$y = 3$

Work out the value of P

Perimeter = $4x + 3y$ cm

(d)

$T = 10c + 8d$

$c = 5$

$d = 2$

Work out the value of T

A chef makes c chocolate cakes and d Dundee cakes. She cuts the chocolate cakes into 10 slices and the Dundee cakes into 8 slices

Total slices of cake = 10c + 8d

$c = 5$

$d = 2$

How many slices of cake did the chef make?

(e)

n = 2

w = 5

$C = 2n + 9w$

Work out the value of C

Algebra knitting shop receipt	
2 needles at £ n	£ $2n$
9 balls of wool at £ w	£ $9w$
Total	£ $2n + 9w$

What is the total cost when n = 2 and w = 5?

To see licence visit http://creativecommons.org/licenses/by-nc-nd/4.0/. SRS Learning Limited

3. {No calculator similar to strand 1 but no context}
   (a) $u = 4t$

   $t = 9$

   Find the value of u

   (b) $A = 3w$

   Work out the value of A when $w = 5$

   (c) $x = 6$

   Work out the value of $3x$

4. {No calculator similar to strand 2 but no context}
   (a) $p = 3$

   $q = 8$

   Work out the value of $7p + 2q$

   (b) $y = 7n + 3d$

   $n = 2$

   $d = 5$

   Work out the value of y

   (c) $x = 30$

   $y = 9$

   $P = 2x + 3y$

   Find the value of P

5. {No calculator similar to strand 4 but with ONE negative (never negative $\times$ negative)}
   (a) $n = 4$

   $d = -5$

   Work out the value of $7n + 3d$

   (b) $p = -5$

   $q = 3$

   $W = 7p + 2q$

   Find the value of W

To see licence visit http://creativecommons.org/licenses/by-nc-nd/4.0/. SRS Learning Limited