1.

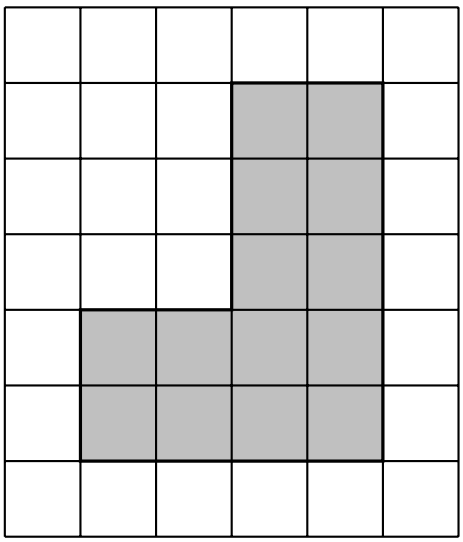

This shape has been drawn on a grid of centimetre squares.

Find the perimeter of the shaded shape.

. . . . . cm

2.

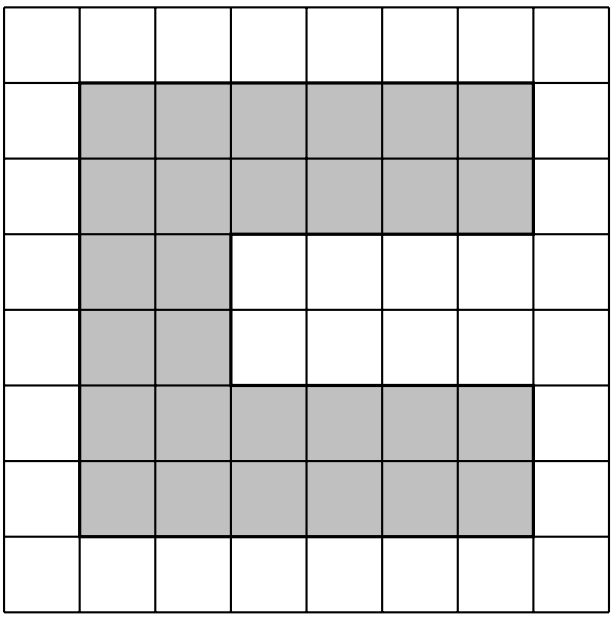

The shaded shape is drawn on a grid of centimetre squares.

Find the perimeter of the shaded shape.

. . . . . cm

3.

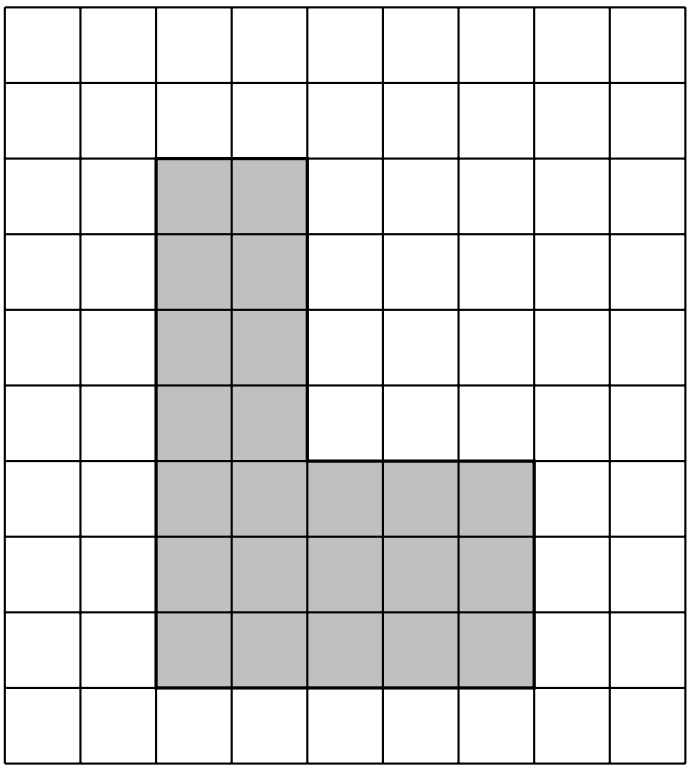

The shaded shape is drawn on a grid of centimetre squares.

Find the perimeter of the shaded shape.

. . . . . cm

4.

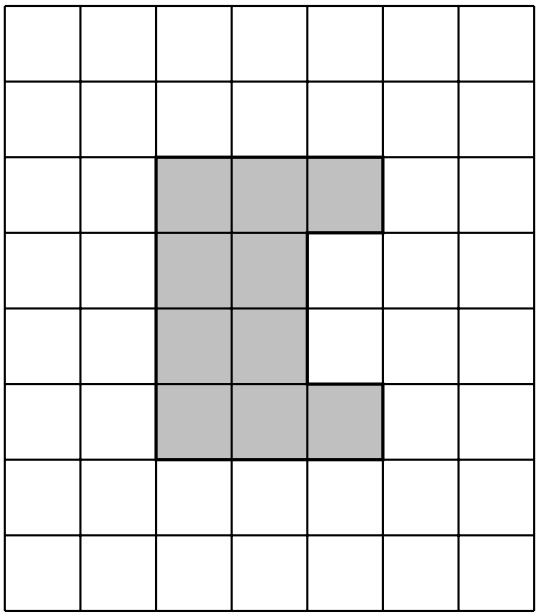

The shaded shape is drawn on a grid of centimetre squares.

Find the perimeter of the shaded shape.

. . . . . cm

Answers

1. 18 cm

2. 32 cm

3. 24 cm

4. 16 cm