1.

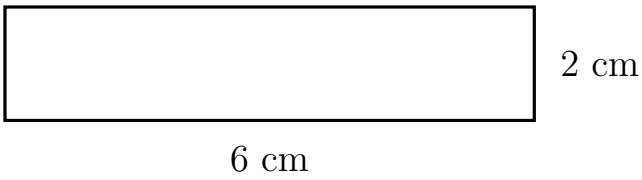

Diagram NOT accurately drawn

Here is a rectangle.

Work out the perimeter of the rectangle.

..... cm

2.

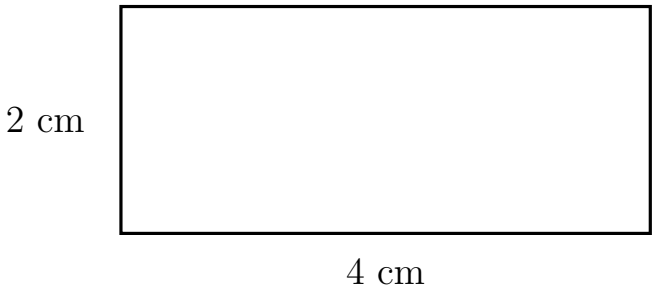

Diagram NOT accurately drawn

Here is a rectangle.

Work out the perimeter of the rectangle.

..... cm

3.

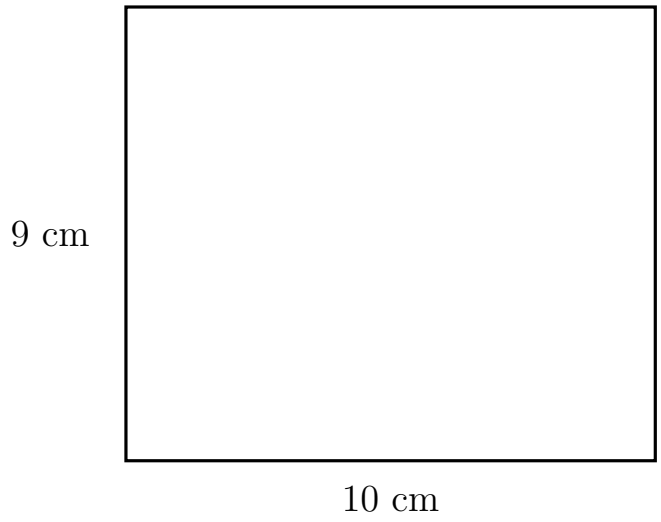

Diagram NOT accurately drawn

Here is a rectangle.

Work out the perimeter of the rectangle.

..... cm

4.

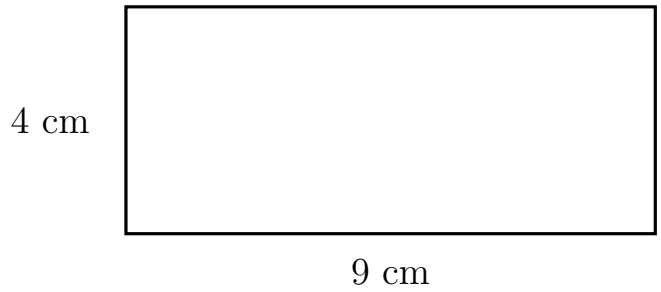

Diagram NOT accurately drawn

Here is a rectangle.

Work out the perimeter of the rectangle.

..... cm

Answers

1. 16 cm
2. 12 cm
3. 36 cm
4. 26 cm