1.

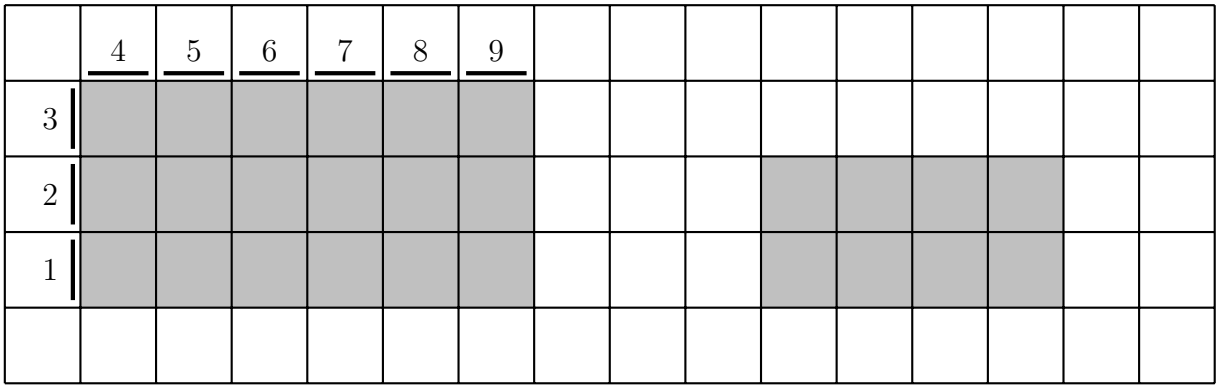

Here are 2 rectangles on a centimetre grid.

   Complete:

(i) perimeter = ... cm (ii) perimeter = ... cm

2.

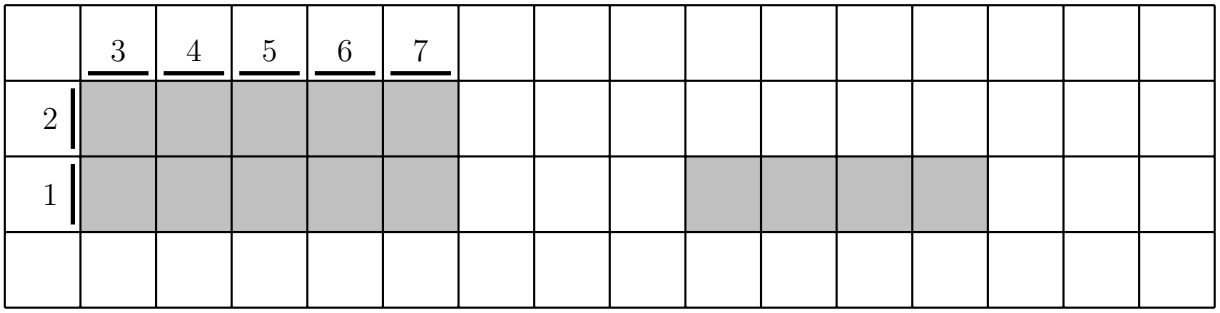

Here are 2 rectangles on a centimetre grid.

   Complete:

   (i) perimeter = ... cm (ii) perimeter = ... cm

3.

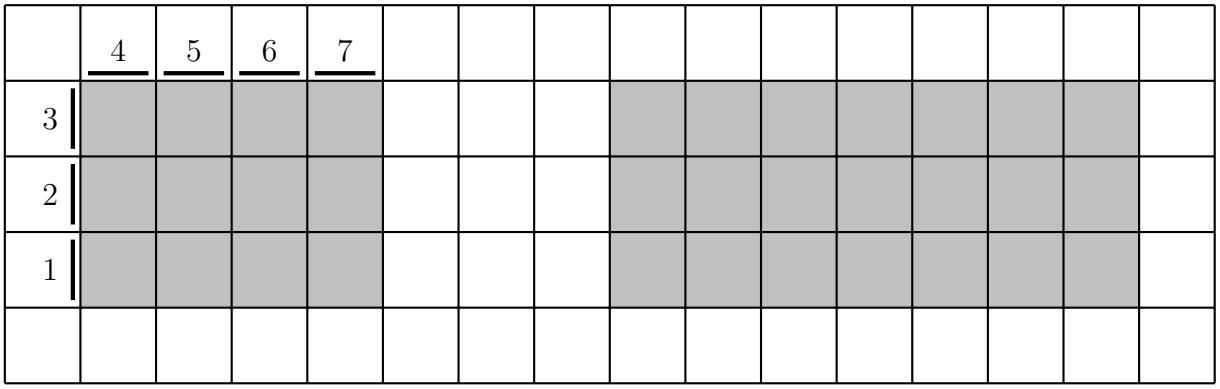

Here are 2 rectangles on a centimetre grid.

   Complete:

(i) perimeter = ... cm (ii) perimeter = ... cm

4.

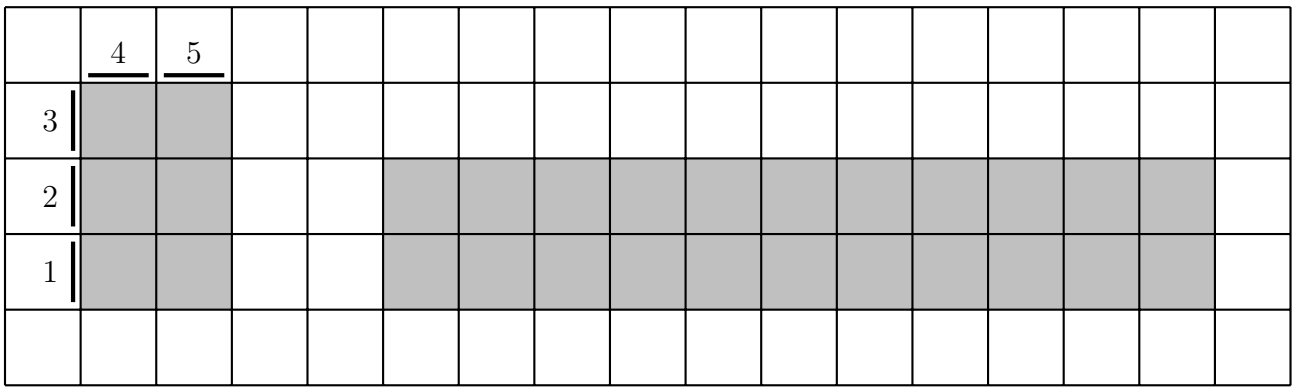

Here are 2 rectangles on a centimetre grid.

   Complete:

(i) perimeter = ... cm (ii) perimeter = ... cm

Answers

1. (i) 18, (ii) 12
2. (i) 14, (ii) 10
3. (i) 14, (ii) 20
4. (i) 10, (ii) 26