1.

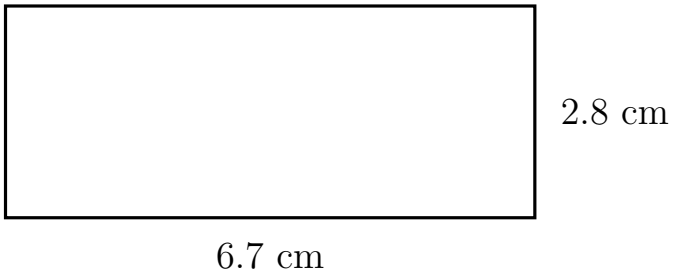

Here is a rectangle.

Work out the perimeter of the rectangle.

..... *cm*

2.

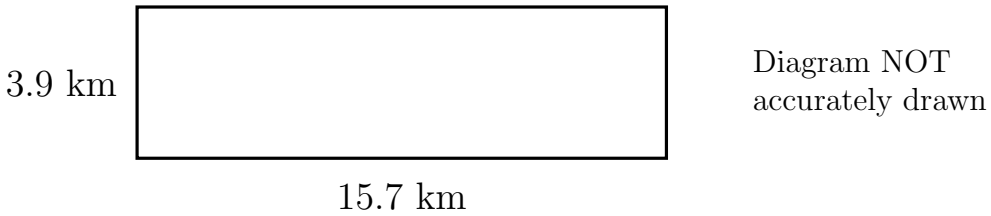

Here is diagram of a piece of forest land, which is in the shape of a rectangle.

Work out the perimeter of the forest land.

..... *km*

3.

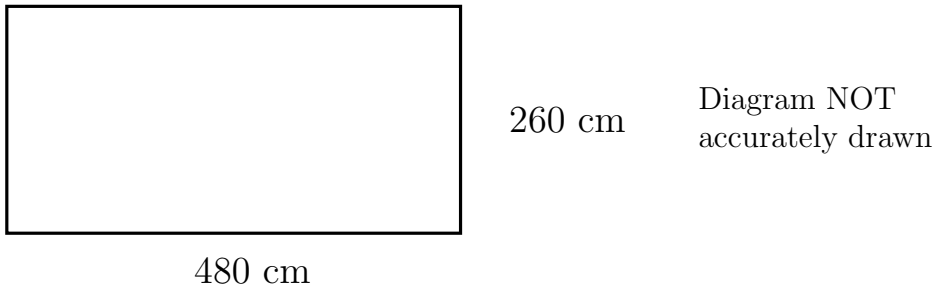

Work out the perimeter of this rectangle.

..... *cm*

4.

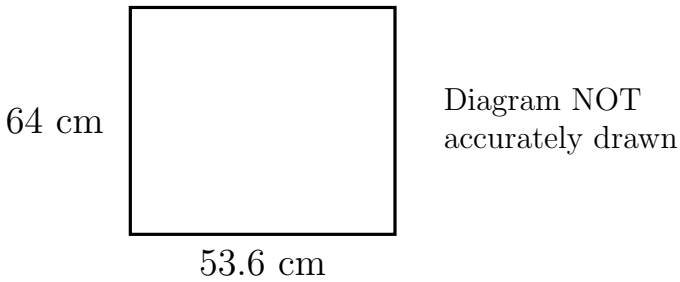

Here is a diagram of a fish pond.
The fish pond is in the shape of a rectangle.

Work out the perimeter of the fish pond.

..... *cm*

Answers 1) 19 2) 39.2 3) 1480 4) 235.2