1.

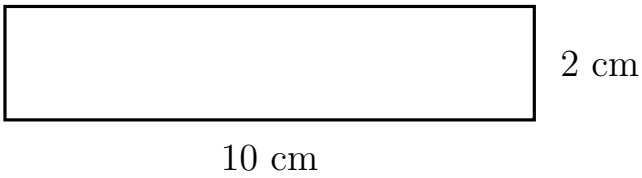

Diagram NOT accurately drawn

Here is a rectangle.

Work out the perimeter of the rectangle.

..... cm

2.

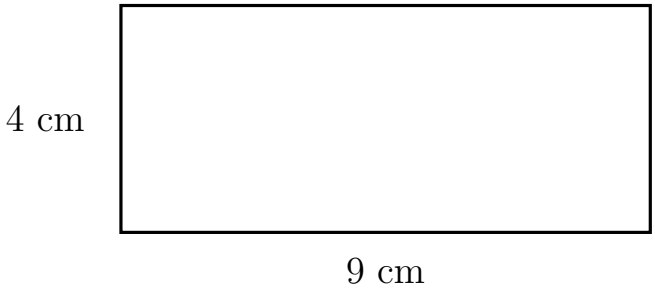

Diagram NOT accurately drawn

Here is a rectangle.

Work out the perimeter of the rectangle.

..... cm

3.

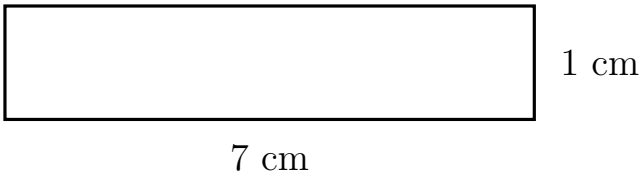

Diagram NOT accurately drawn

Here is a rectangle.

Work out the perimeter of the rectangle.

..... cm

4.

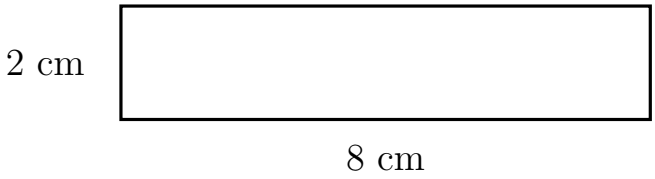

Diagram NOT accurately drawn

Here is a rectangle.

Work out the perimeter of the rectangle.

..... cm

Answers 1) 24 2) 26 3) 16 4) 20

To see licence visit http://creativecommons.org/licenses/by-nc-nd/4.0/. SRS Learning Limited