1.

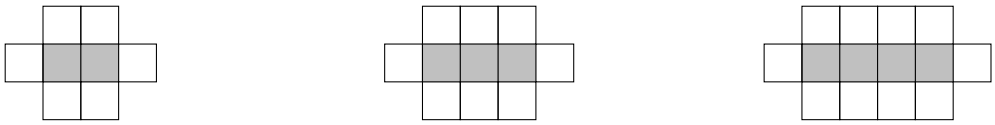

Here are the first three patterns in a sequence.

   The patterns are made of squares.

Pattern number 1 Pattern number 2 Pattern number 3

How many squares are there in pattern number 10?

1. .....

2.

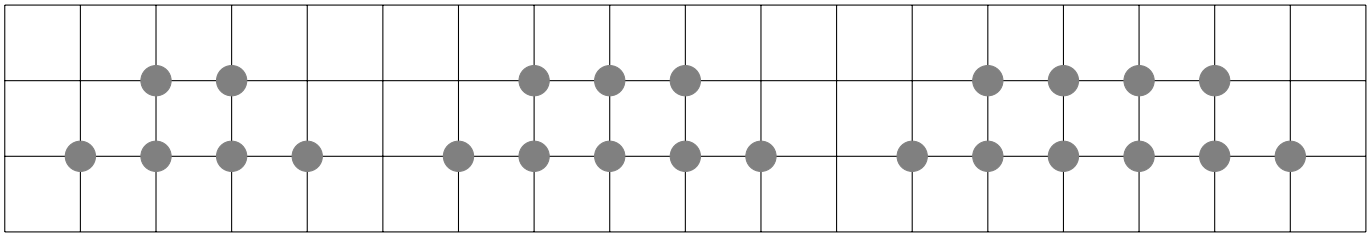

Here are the first three patterns in a sequence.

   The patterns are made of circles.

Pattern number 1 Pattern number 2 Pattern number 3

How many circles are there in pattern number 8?

2. .....

Turn over for more questions and answers

3.

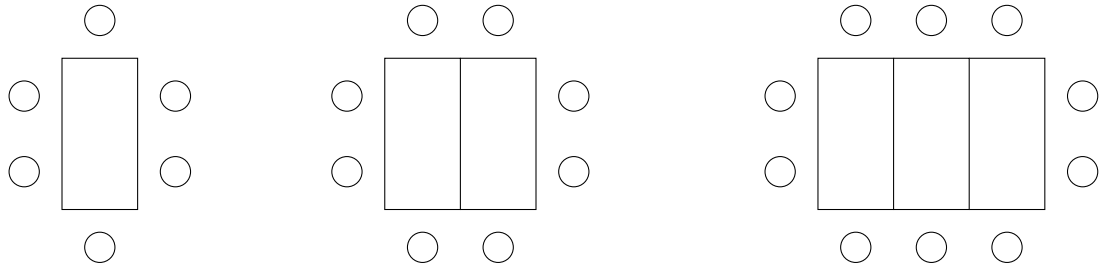

Here are the first three patterns in a sequence.
   The patterns are made of rectangles and circles.

Pattern number 1 Pattern number 2 Pattern number 3

How many circles are there in pattern number 6?

3. .....

4.

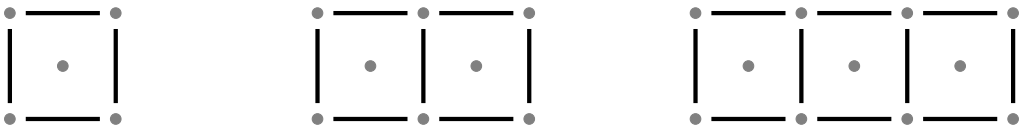

Here are the first three patterns in a sequence.
   The patterns are made of dots and sticks.

Pattern number 1 Pattern number 2 Pattern number 3

How many dots are there in pattern number 9?

4. .....

Answers 1) 35 2) 20 3) 16 4) 29