1. Complete the terms in the speech bubbles of these arithmetic sequences

term to term rule is + 5

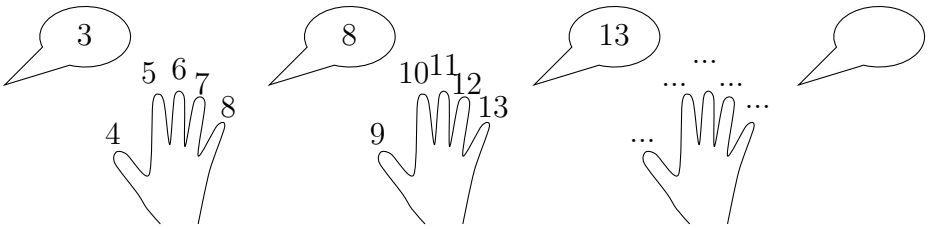


term to term rule is + 3

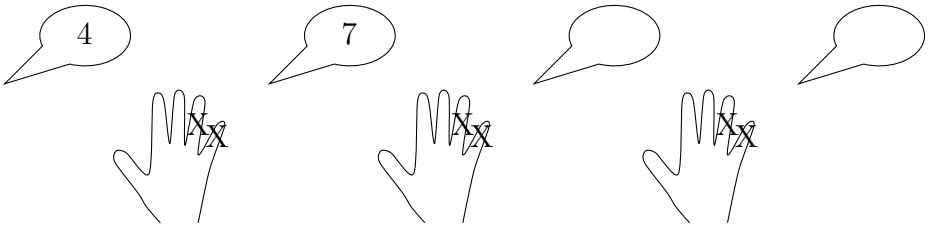


term to term rule is + 2

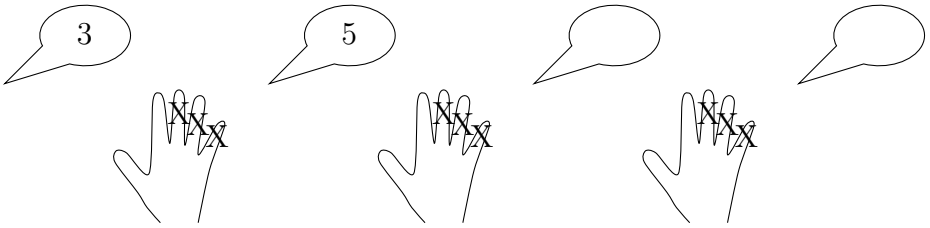


---

sequ.Arith.(2) Q1: (i) 18 (ii) 10, 13 Q2: (i) 21 (ii) 7, 9 Q3 (i) 11 (ii) 15, 19 Q4: (i) 17 (ii) 5, 7

---

1. Complete the terms in the speech bubbles of these arithmetic sequences

term to term rule is + 5

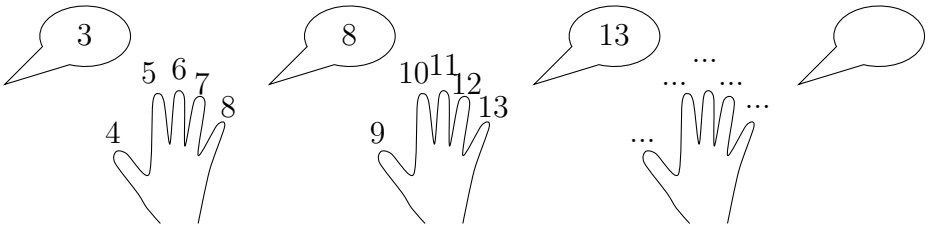


term to term rule is + 3

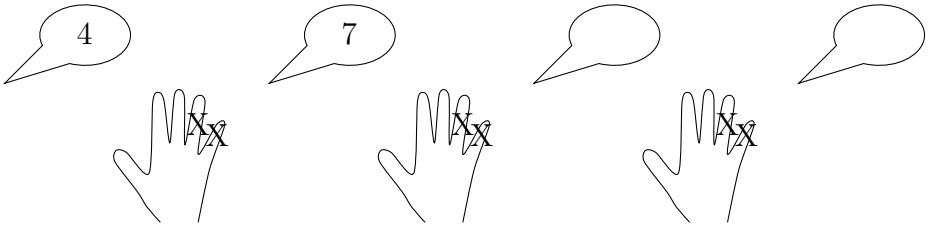


term to term rule is + 2

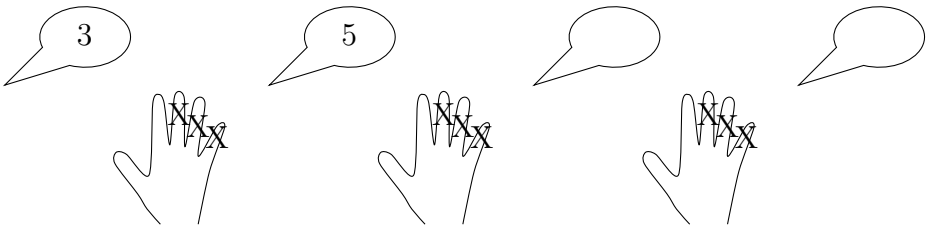

2. Complete the terms in the speech bubbles of these arithmetic sequences

term to term rule is + 3

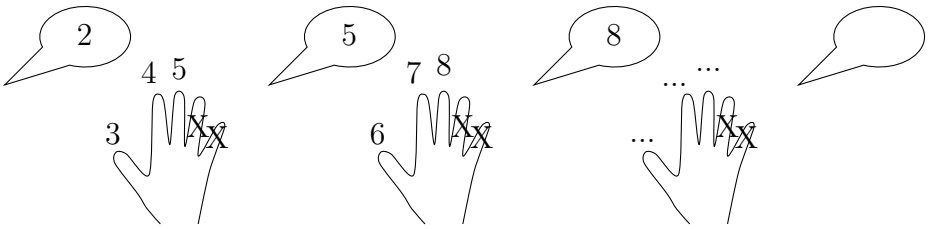


term to term rule is + 2

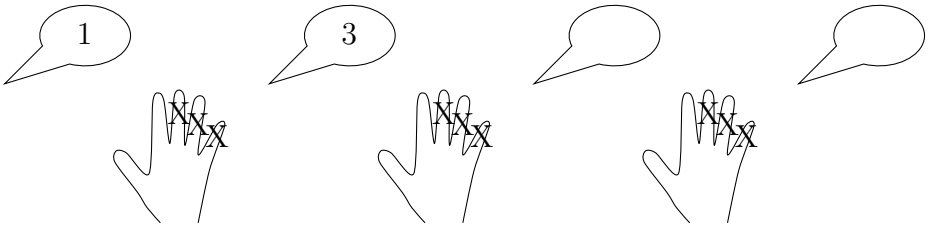


term to term rule is + 4

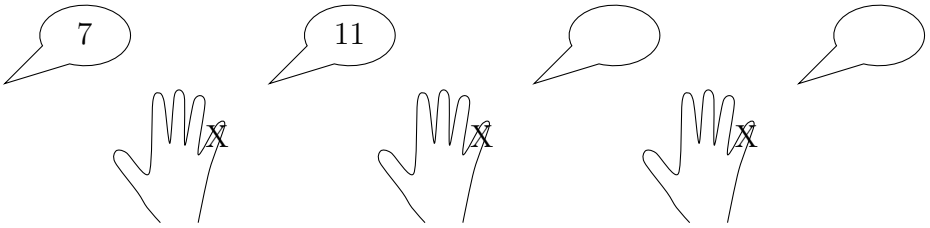


2. Complete the terms in the speech bubbles of these arithmetic sequences

term to term rule is + 3

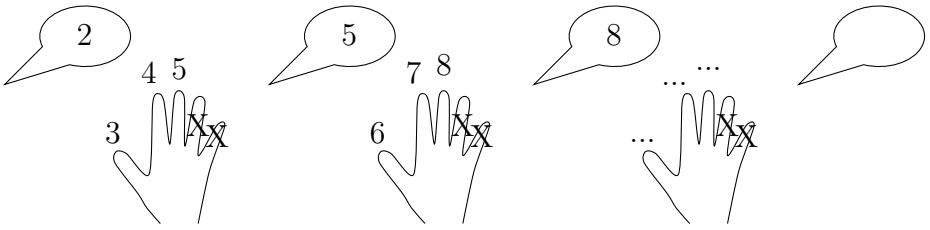


term to term rule is + 2

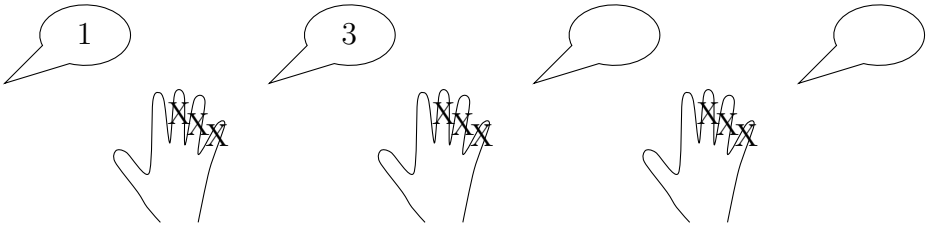


term to term rule is + 4

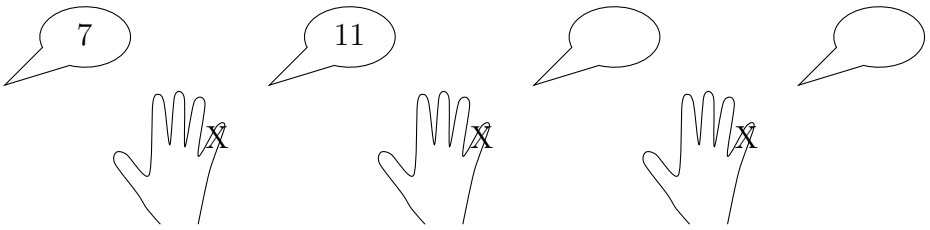