1.

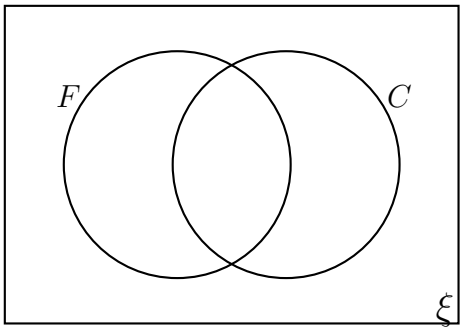

A tourist board carried out a survey of visitors on a seaside trip to find out how many visitors eat fish, F and how many visitors eat chips, C.

   Use the information beside the diagram to complete the Venn diagram below.

90 visitors answered the survey

44 visitors eat fish

43 visitors eat both fish and chips

73 visitors eat fish or chips or both

2.

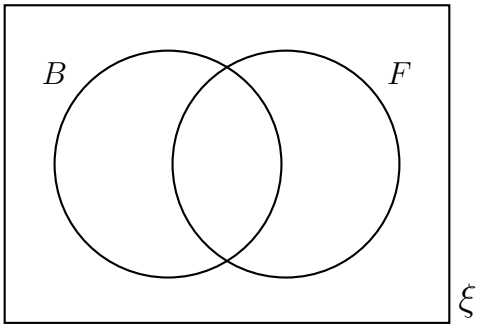

Adnan records the number of library visitors who borrow a biography book, B and the number of library visitors who borrow a fiction book, F.

   16 library visitors borrow a biography book

   98 library visitors borrow a fiction book

   5 library visitors borrow both a biography book and a fiction book

   41 library visitors not borrow either a biography book or a fiction book

   Complete this Venn diagram to show Adnan's data.

3.

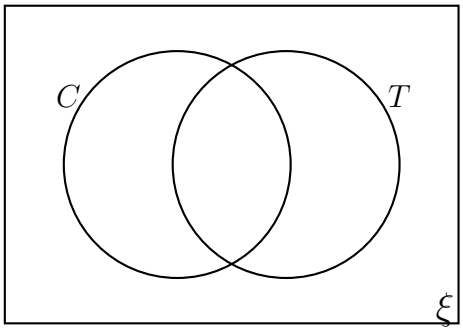

Giulia carried out a survey of customers in a cafe to find out how many customers order cake, C and how many customers order tea, T.

   Use the information beside the diagram to complete the Venn diagram below.

21 customers order cake

33 customers order tea

40 customers order cake or tea or both

12 customers don't order tea

Answers 1)

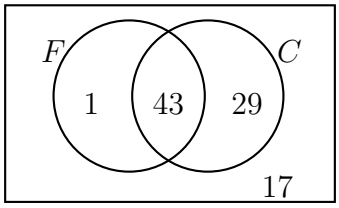

2)

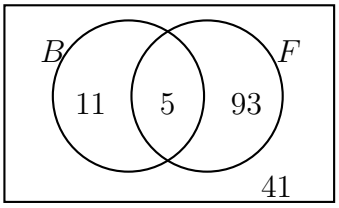

3)

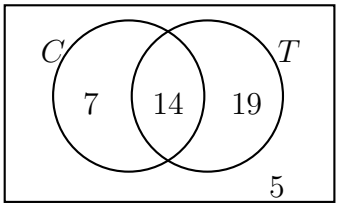