1.

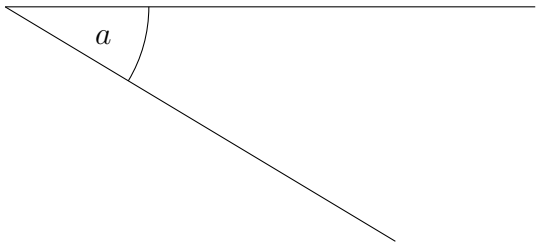

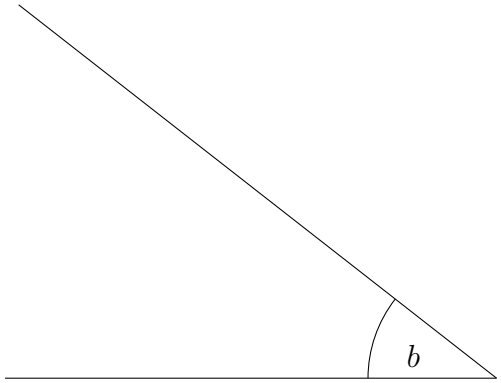

Measure the size of the angles marked a and b.

$a = \ldots\ldots^\circ$ $b = \ldots\ldots^\circ$

2.

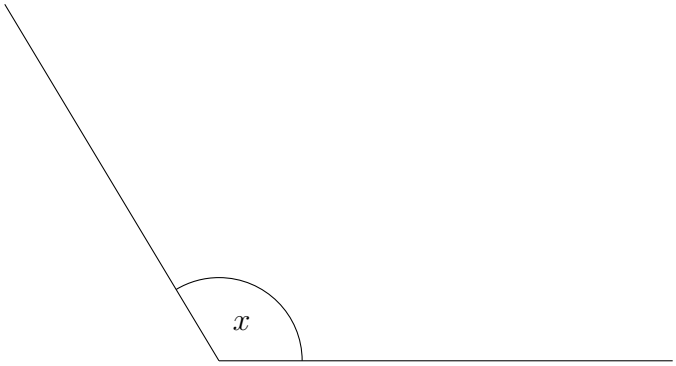

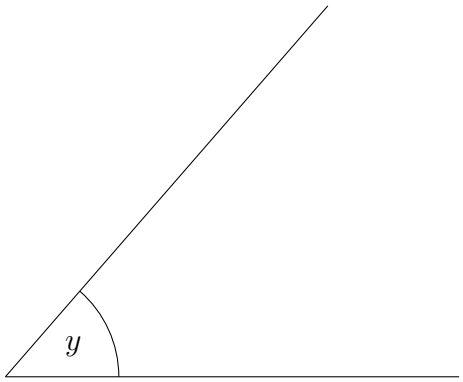

Measure the size of the angle marked x and y.

$x = \ldots\ldots^\circ$ $y = \ldots\ldots^\circ$

3. Measure the sizes of the angles a, b, c, d, e, f, p, q, x and y.

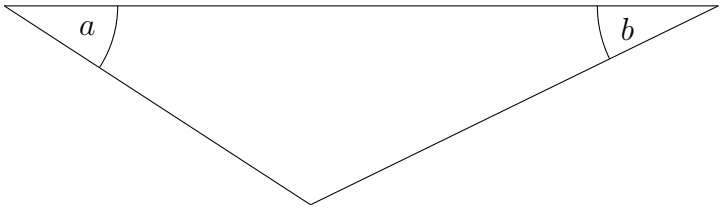

a = ... ° b = ... °

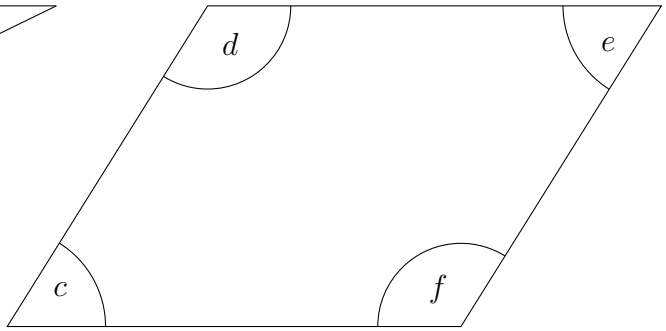

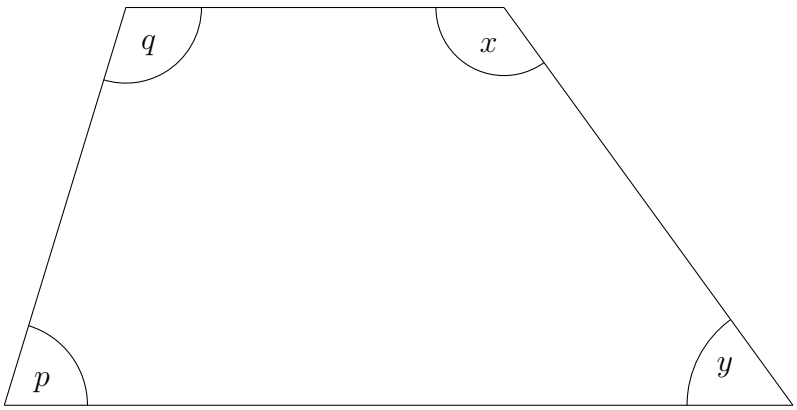

c = ... ° d = ... °

e = ... ° f = ... °

p = ... ° q = ... °

x = ... ° y = ... °

Answers 1a) 31, b) 38 2a) 121, b) 49

3) a = 33, b = 26, c = 58, d = 122, e = 58, f = 122, p = 73, q = 107, x = 126, y = 54