1.

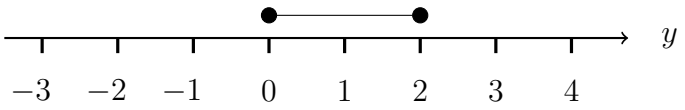

Here is an inequality, in y, shown on a number line.

   y is an integer.

   List all the possible values of y.

1. .....

2.

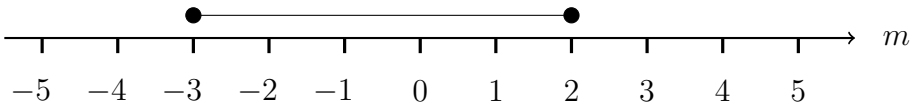

Here is an inequality, in m, shown on a number line.

   m is an integer.

   List all the possible values of m.

.....

3.

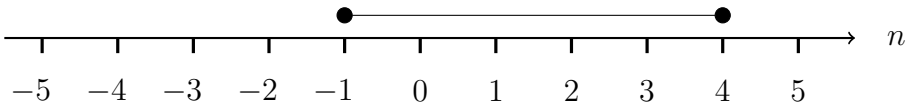

Here is an inequality, in n, shown on a number line.

   n is an integer.

   List all the possible values of n.

   .....

4.

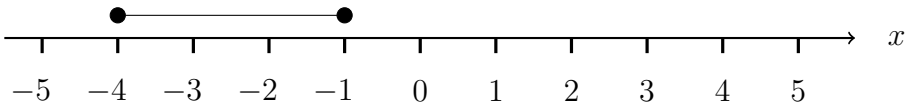

Here is an inequality, in x, shown on a number line.

   x is an integer.

   List all the possible values of x.

.....

Answers

1. 0, 1, 2
2. -3, -2, -1, 0, 1, 2
3. -1, 0, 1, 2, 3, 4
4. -4, -3, -2, -1