1. The probability Inaya wears a black t-shirt is $\frac{4}{7}$

   When Inaya wears a black t-shirt the probability she wears black trainers is $\frac{2}{3}$

   When Inaya doesn't wear a black t-shirt the probability she wears black trainers is $\frac{1}{3}$

   a)

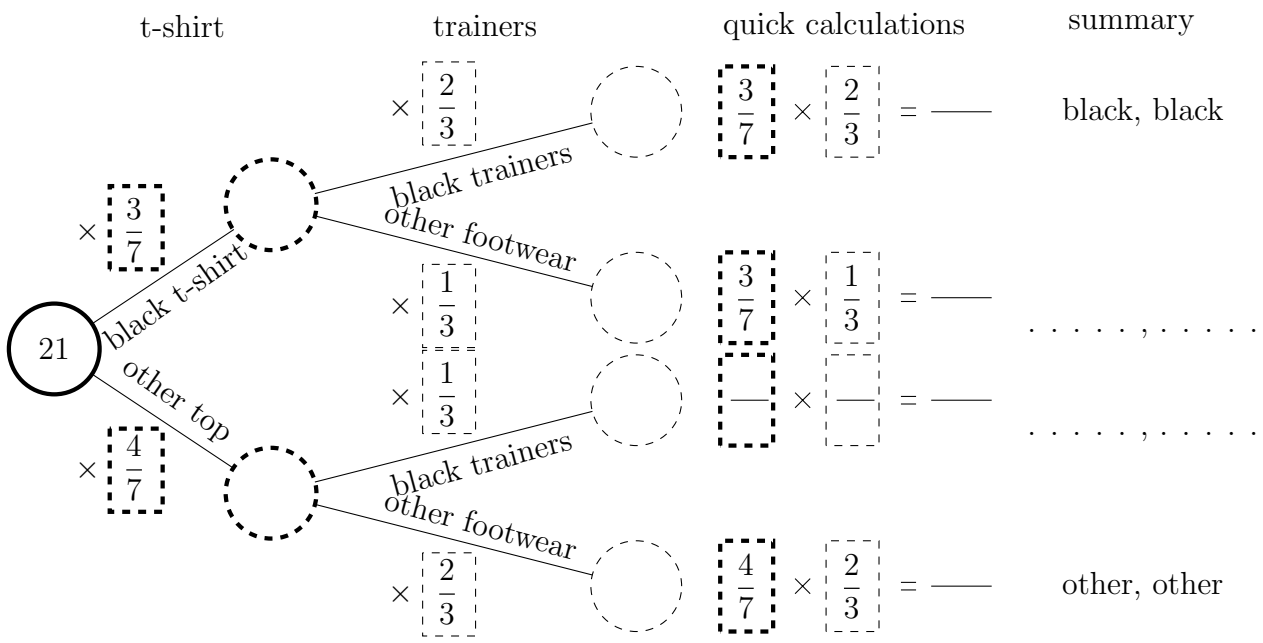

Complete the tree, quick calculations and outcome summary.

   b) Work out the probability of Inaya wearing a black t-shirt without black trainers . . . .

2. a)

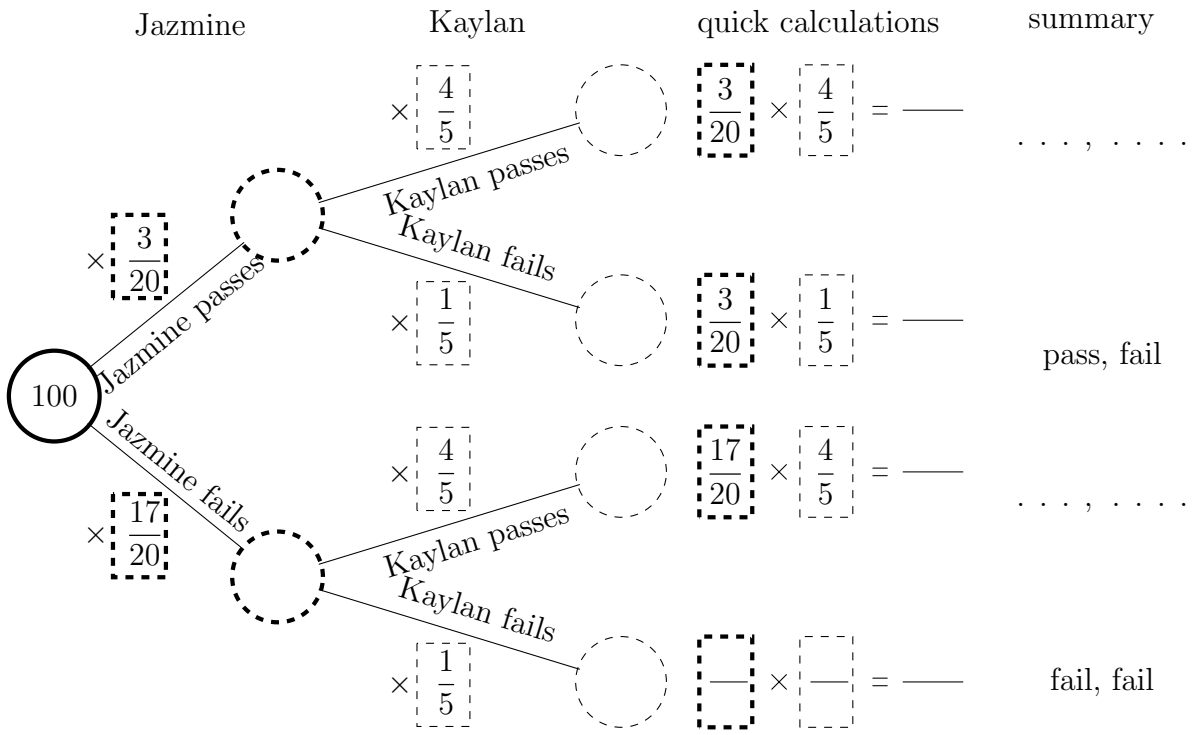

Complete the tree, quick calculations and outcome summary.

   b) Work out the probability of both Jazmine and Kaylan failing the swimming test.

   . . . . . .

   Turn over for more questions and answers

3. Lara will throw a biased coin and a fair coin.

The probability of getting a head with the biased coin is $\frac{7}{9}$

(a)

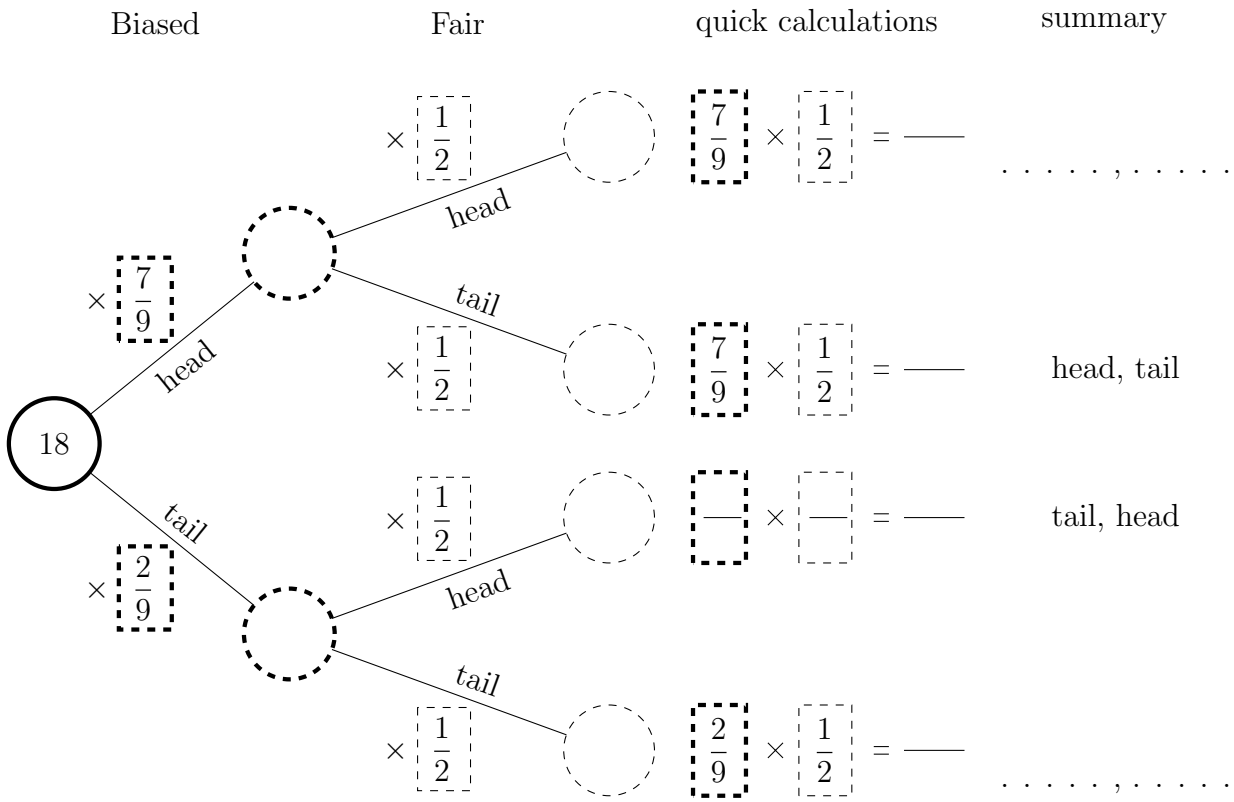

Complete the tree, quick calculations and outcome summary.

(b) Work out the probability of Lara getting tails on both coins. . . . . .

Answers

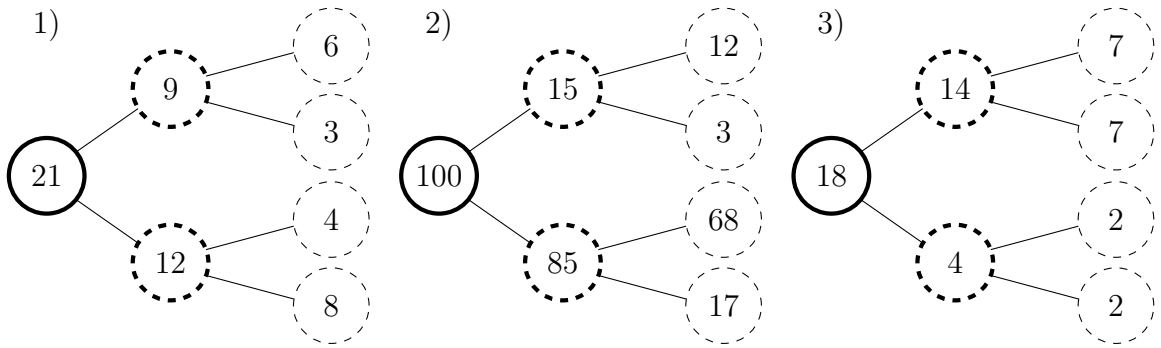


| 1) quick calc | summary |
|---|---|
| $= \frac{6}{21}$ | |
| $= \frac{3}{21}$ | black, other |
| $\frac{4}{7} \times \frac{1}{3} = \frac{4}{21}$ | |
| $= \frac{8}{21}$ | other, other |

| 2) quick calc | summary |
|---|---|
| $= \frac{12}{100}$ | |
| $= \frac{3}{100}$ | |
| $= \frac{68}{100}$ | fail, pass |
| $\frac{17}{20} \times \frac{1}{5} = \frac{17}{100}$ | fail, fail |

| quick calc | summary |
|---|---|
| $= \frac{7}{18}$ | head, head |
| $= \frac{2}{18}$ | |
| $\frac{2}{9} \times \frac{1}{2} = \frac{2}{18}$ | |
| $= \frac{2}{18}$ | tail, tail |

1b) $\frac{3}{21}$ or $\frac{1}{7}$ 2b) $\frac{17}{100}$ 3b) $\frac{2}{18}$ or $\frac{1}{9}$