1.

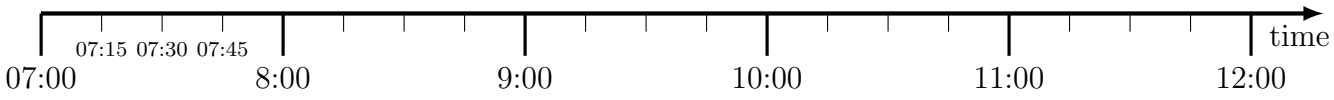

A train journey starts at 08:30 and ends at 11:00

How long is the train journey? ..... hours and ..... minutes

2.

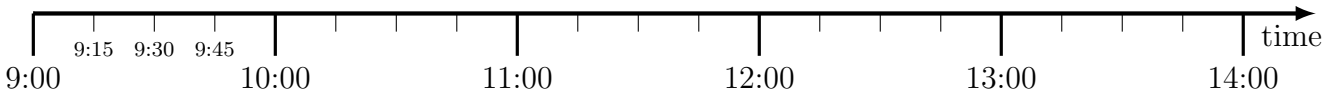

A cycle tour starts at 09:30 and ends at 11:15

How long does the cycle tour last? ..... hours and ..... minutes

3.

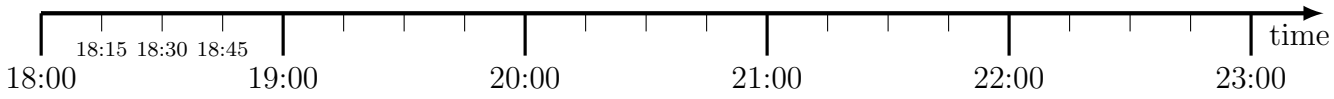

A concert starts at 20:15 and takes 2 hours and 45 minutes.

What time does the concert end? .....

4.

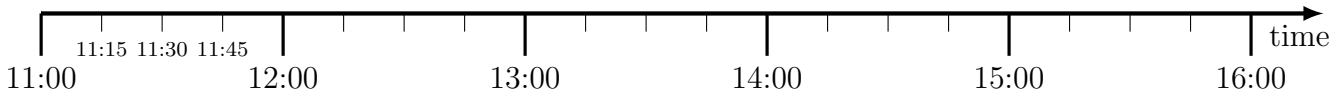

A picnic starts at 12:30 and lasts 3 hour and 15 minutes.

What time does the picnic end? .....

Answers

1. 2 h 30 m
2. 1 h 45 m
3. 23:00
4. 15:45