1.

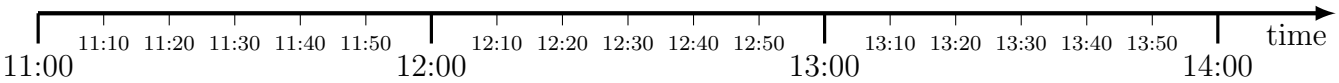

A science lesson starts at 11:10 and ends at 12:30.

How long is the science lesson? ..... hours and ..... minutes

2.

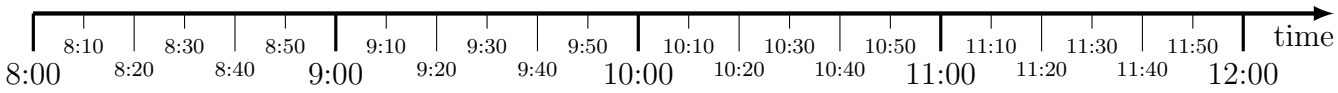

A train journey starts at 08:40 and ends at 11:30.

How long is the train journey? ..... hours and ..... minutes

3.

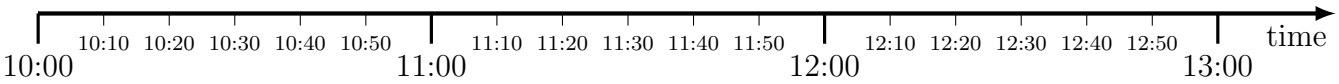

A hairdressing appointment starts at 10:40 and ends at 12:10

How long is the appointment? ..... hours and ..... minutes

4.

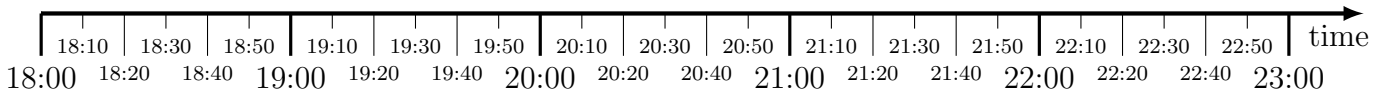

A concert in the park starts at 18:40 and ends at 22:20

How long is the concert? ..... hours and ..... minutes

Answers

1. 1 h 20 m
2. 2 h 50 m
3. 1 h 30 m
4. 3 h 40 m