1.

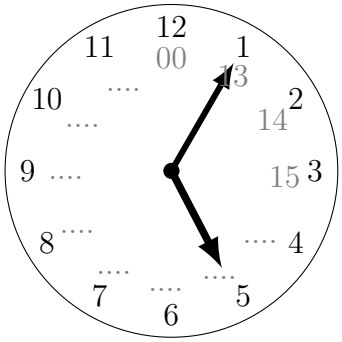

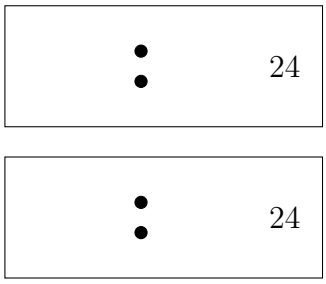

Write the two possible times this clock face shows on the 24 hour digital clocks.

2.

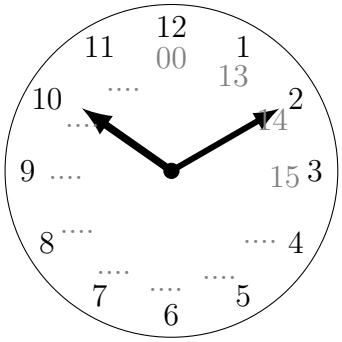

Write the two possible times this clock face shows on the 24 hour digital clocks.

24

24

3.

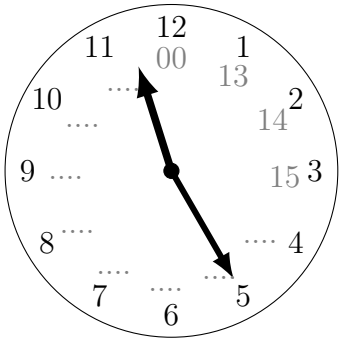

Write the two possible times this clock face shows on the 24 hour digital clocks.

24

24

4.

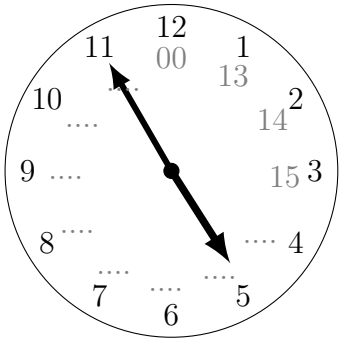

Write the two possible times this clock face shows on the 24 hour digital clocks.

24

24

5.

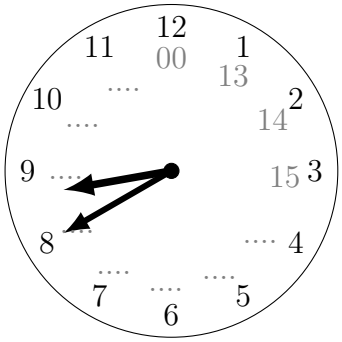

Write the two possible times this clock face shows on the 24 hour digital clocks.

24

24

Answers

1. 5:05 and 17:05
2. 10:10 and 22:10
3. 11:25 and 23:25
4. 4:55 and 16:55
5. 8:40 and 20:40