1. Write each time on the digital clock.

   (a)

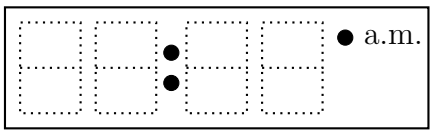

"Half past five"

   (b)

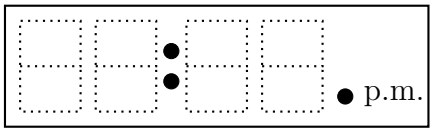

"Quarter past eight"

   (c)

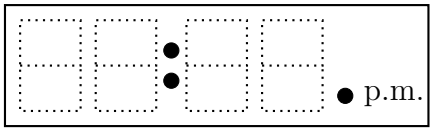

"Half past three"

   (d)

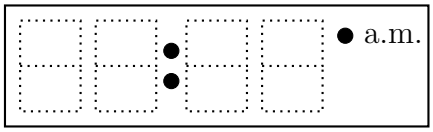

"Quarter past twelve"

   (e)

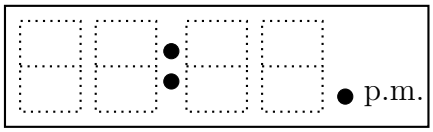

"Quarter past one"

---

timeRead (8) Q1: (a) 05:30, (b) 08:15, (c) 03:30, (d) 12:15, (e) 01:15

Q2: (a) 02:30, (b) 09:15, (c) 12:30, (d) 07:15, (e) 10:30

---

1. Write each time on the digital clock.

   (a)

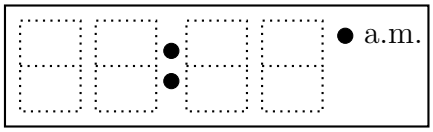

"Half past five"

   (b)

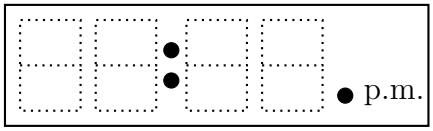

"Quarter past eight"

   (c)

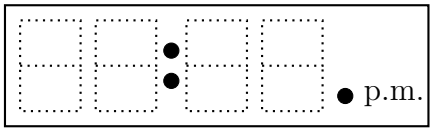

"Half past three"

   (d)

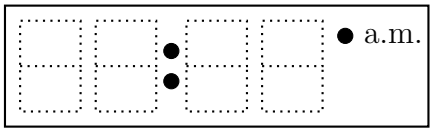

"Quarter past twelve"

   (e)

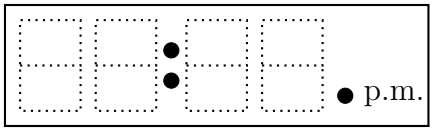

"Quarter past one"

2. Write each time on the digital clock.

(a)

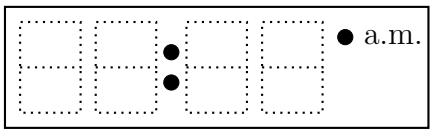

"Half past two"

(b)

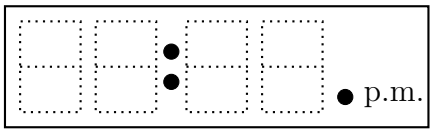

"Quarter past nine"

(c)

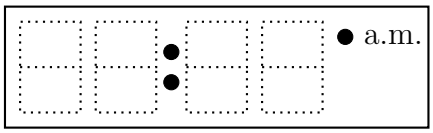

"Half past twelve"

(d)

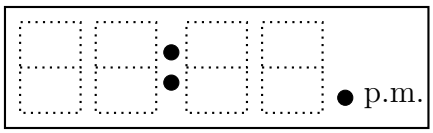

"Quarter past seven"

(e)

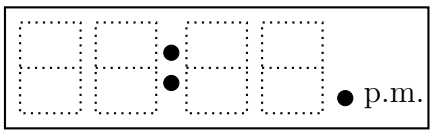

"Half past ten"

2. Write each time on the digital clock.

(a)

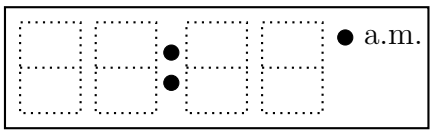

"Half past two"

(b)

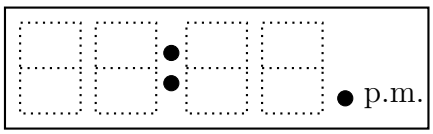

"Quarter past nine"

(c)

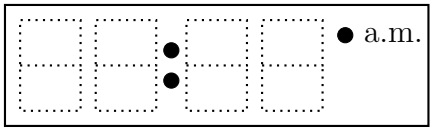

"Half past twelve"

(d)

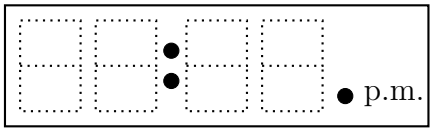

"Quarter past seven"

(e)

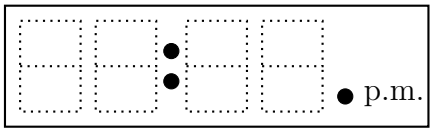

"Half past ten"