Complete the digital clock and draw the hands on the clock face

Time in words	Digital clock	Clock face
(a) Quarter to seven		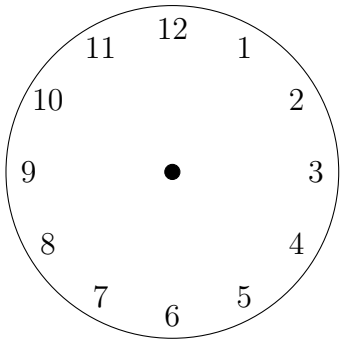
(b) Quarter to four		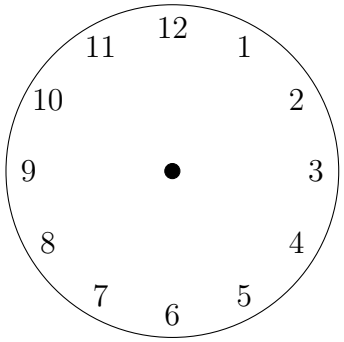
(c) Quarter to eight		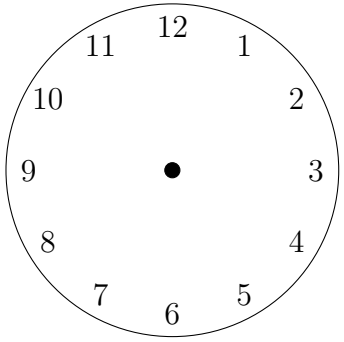

timeRead(14) practise-learn

Complete the digital clock and draw the hands on the clock face

Time in words	Digital clock	Clock face
(a) Quarter to seven		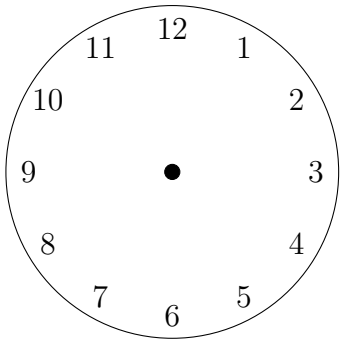
(b) Quarter to four		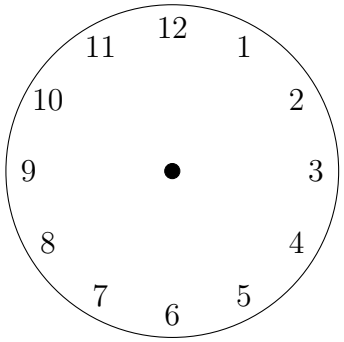
(c) Quarter to eight		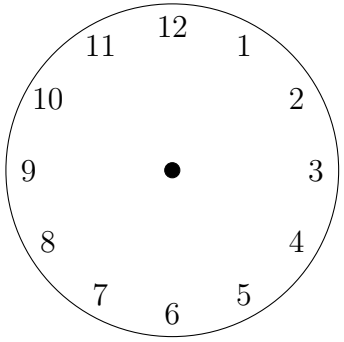

Complete the digital clock and draw the hands on the clock face

Time in words	Digital clock	Clock face
(d) Quarter to eleven		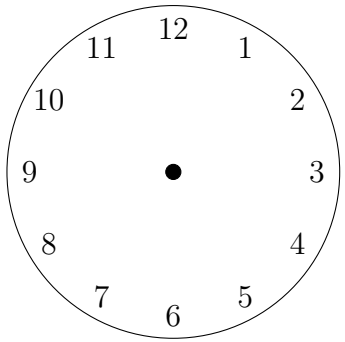
(e) Quarter to three		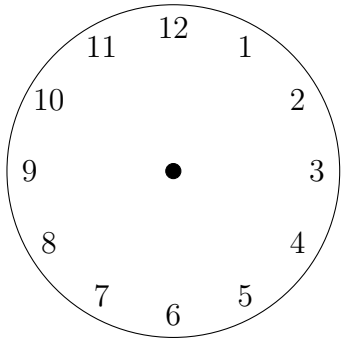
(f) Noon		
(g) Midnight		

timeRead(14) practise-learn

Complete the digital clock and draw the hands on the clock face

Time in words	Digital clock	Clock face
(d) Quarter to eleven		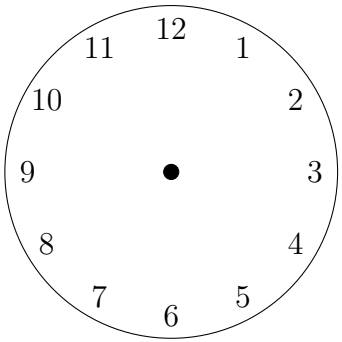
(e) Quarter to three		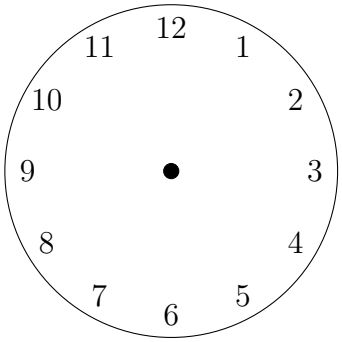
(f) Noon		
(g) Midnight		