Under each clock face write the time on the digital clock.

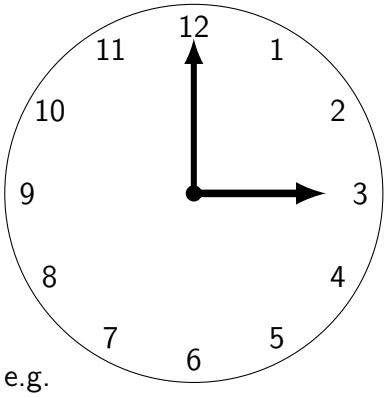

e.g.

03:00 ● p.m.

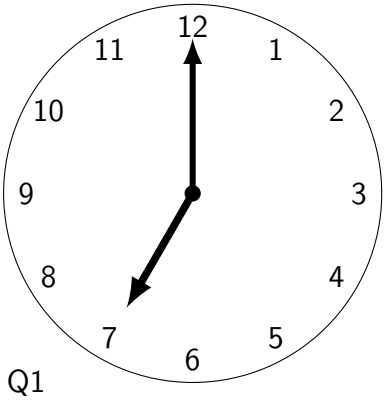

Q1

● p.m.

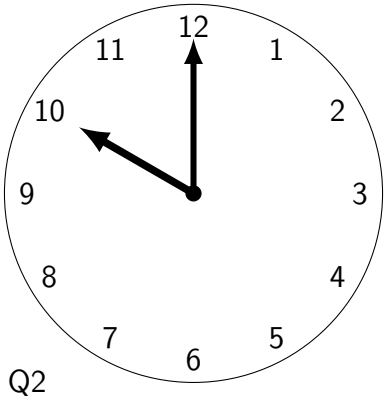

Q2

● a.m.

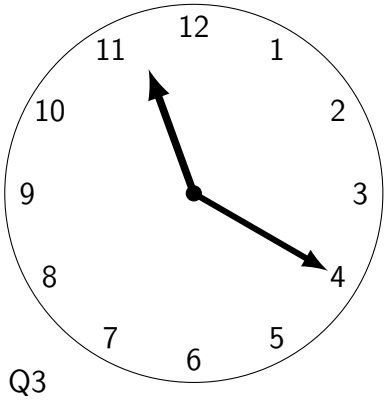

Q3

● a.m.

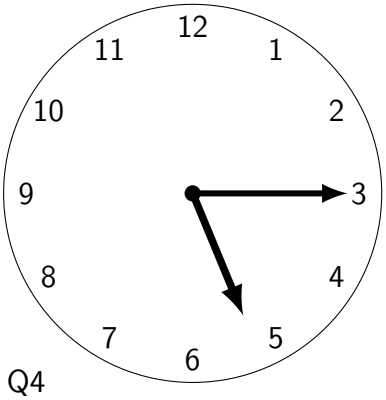

Q4

● p.m.

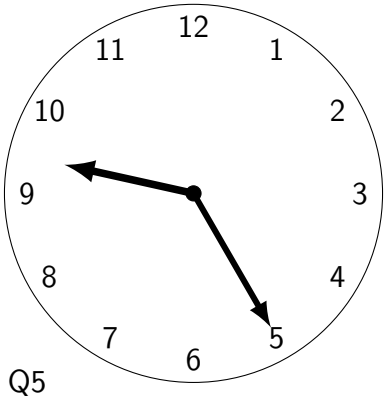

Q5

● p.m.

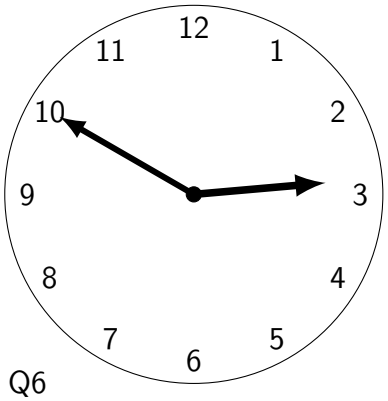

Q6

● a.m.

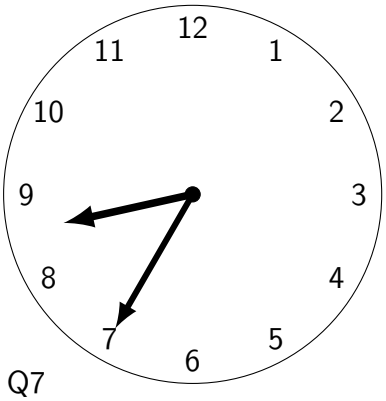

Q7

● p.m.

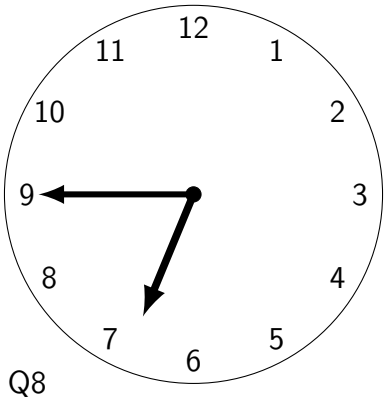

Q8

● a.m.

Turn over for more questions.

Write these times on the digital clocks.

Q9: Eleven o'clock 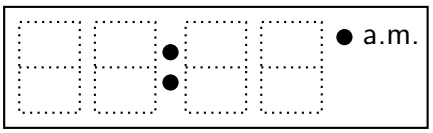

Q10: Half past two 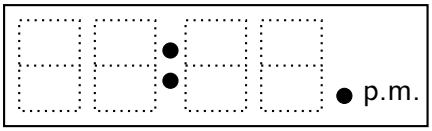

Q11: Quarter past eight 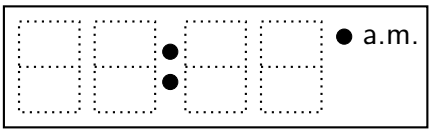

Q12: Write 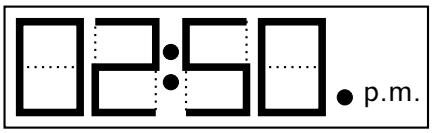

on this 24 hour clock 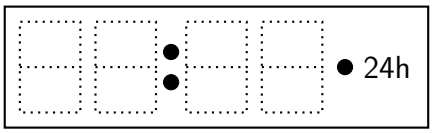

Q13: Write 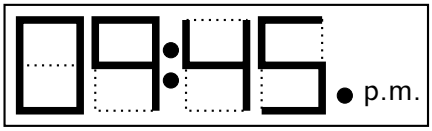

on this 24 hour clock 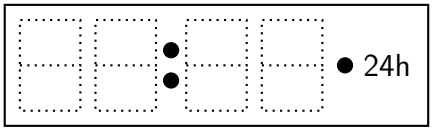

Q14: Write 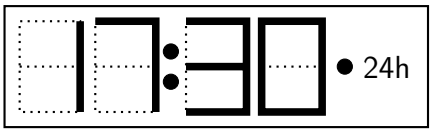

on this digital clock 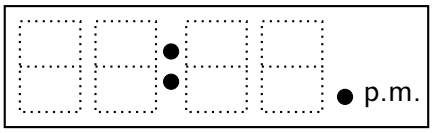

Q15: Write "Ten past eleven" on this digital clock 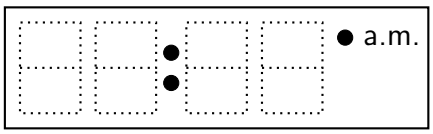

Q16: Write "Twenty five past three" on this digital clock 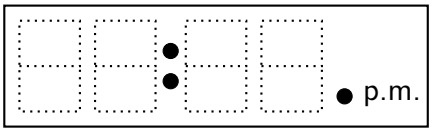

Q17: Write "Quarter to nine" on this digital clock 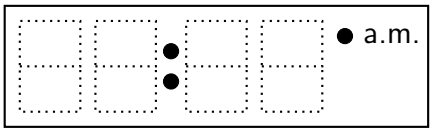

Q18: Write "Ten to six" on this digital clock 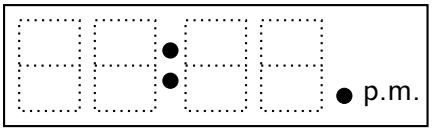