1.

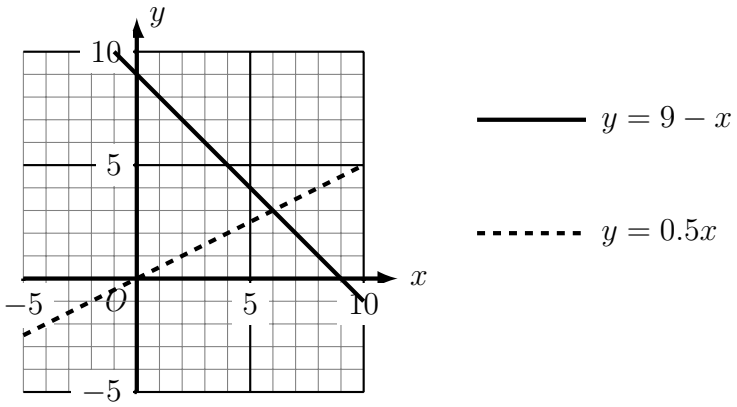

Solve these simultaneous equations graphically

x = ... y = ...

2.

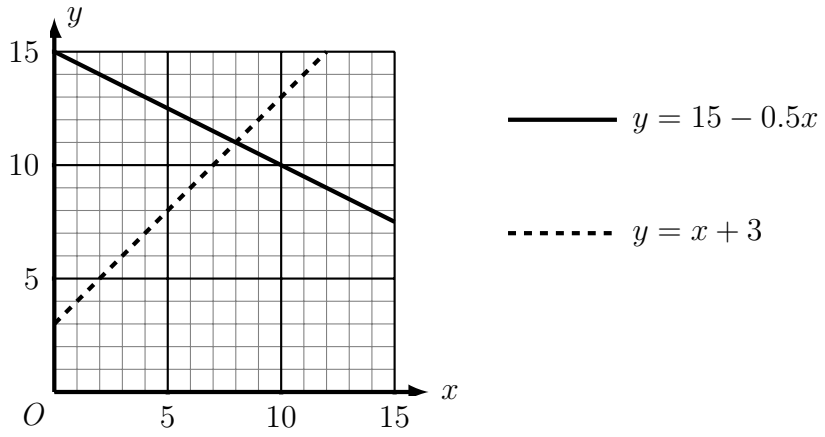

Solve these simultaneous equations graphically

x = ... y = ...

3.

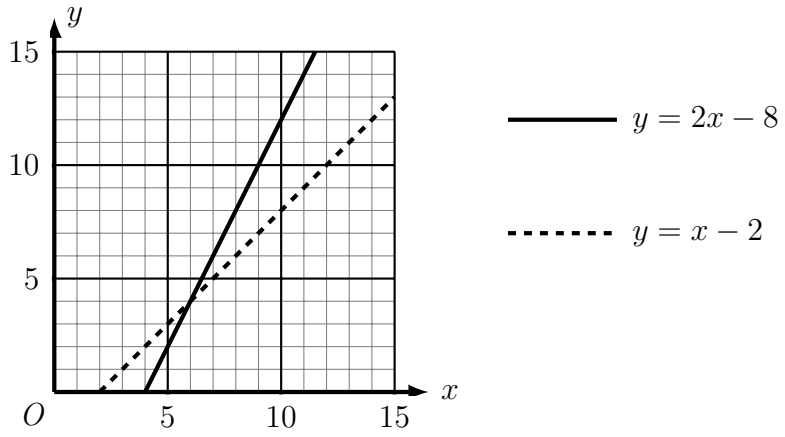

Solve these simultaneous equations graphically

x = ... y = ...

4.

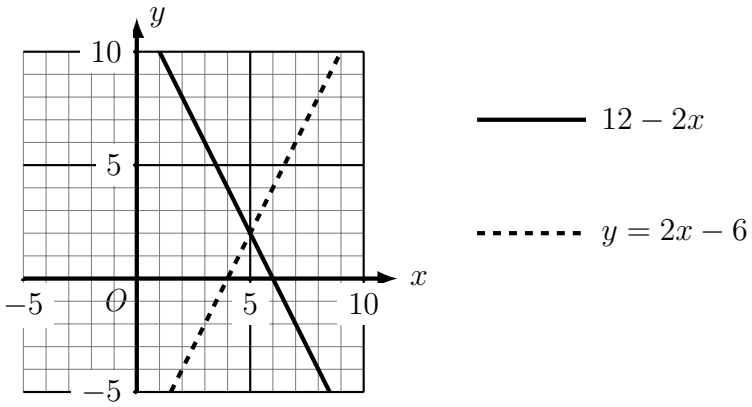

Solve these simultaneous equations graphically

x = ... y = ...

Answers

1. x = 6, y = 3
2. x = 8, y = 11
3. x = 6, y = 4
4. x = 2, y = 5