1.

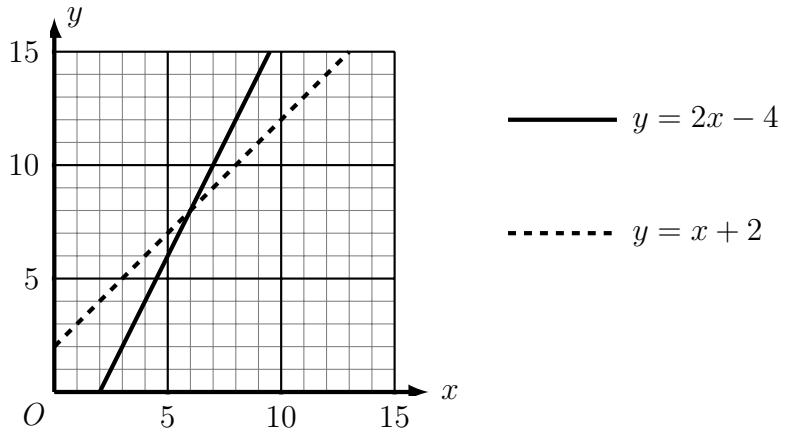

Solve these simultaneous equations graphically

x = ... y = ...

2.

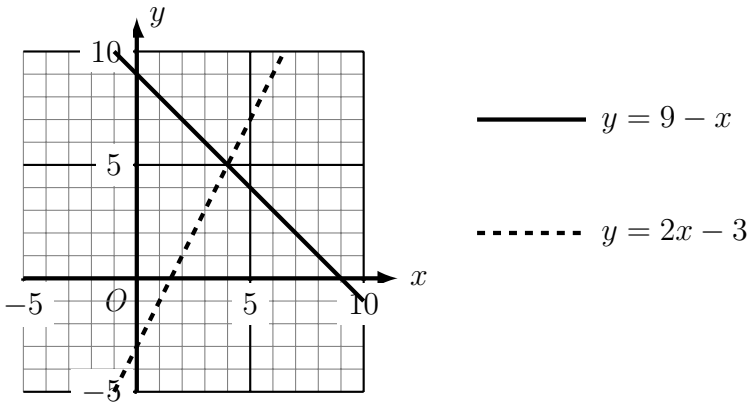

Solve these simultaneous equations graphically

x = ... y = ...

3.

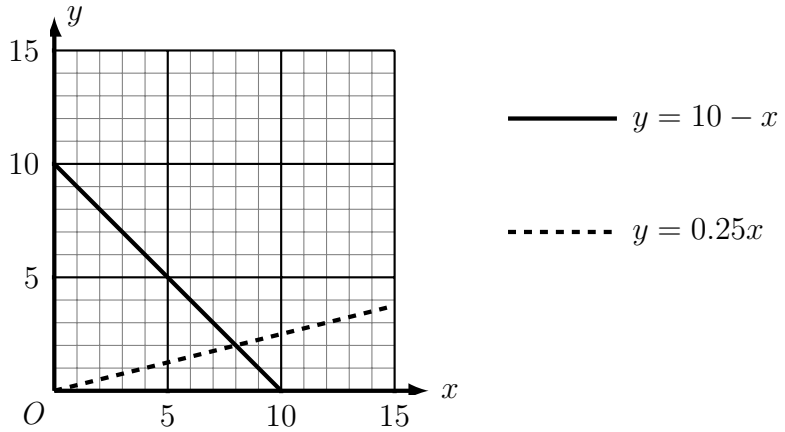

Solve these simultaneous equations graphically

x = ... y = ...

Turn over for more questions and answers.

4.

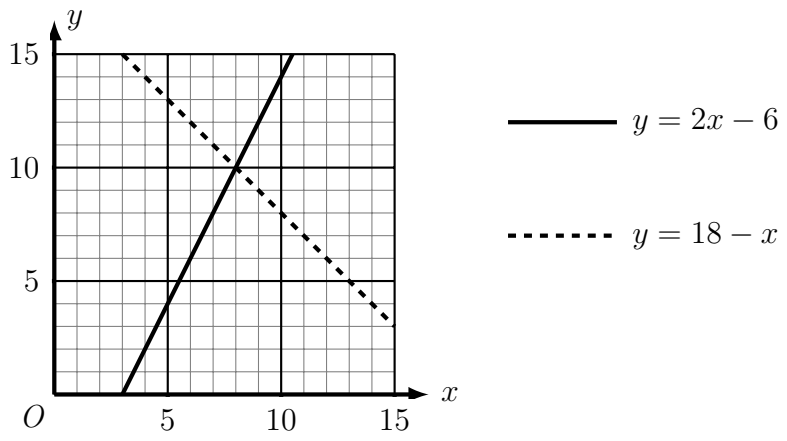

Solve these simultaneous equations graphically

x = ... y = ...

5.

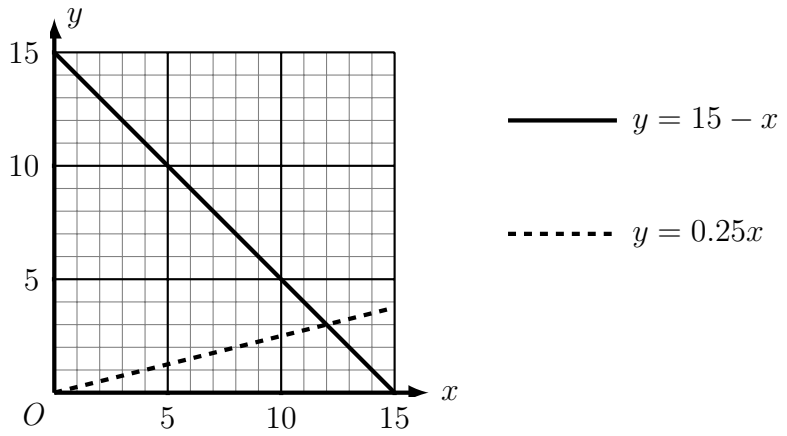

Solve these simultaneous equations graphically

x = ... y = ...

6.

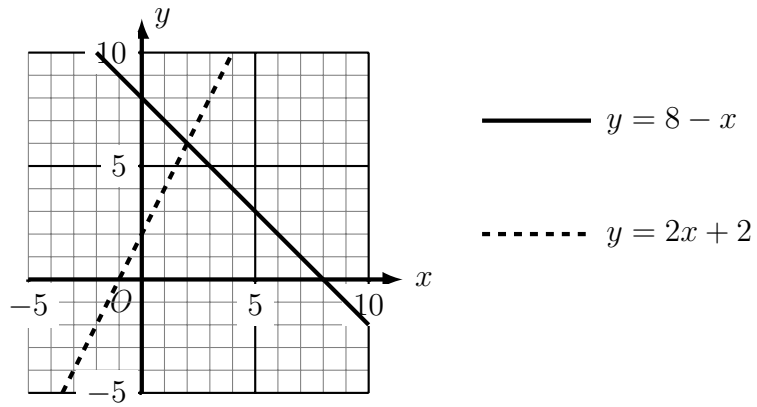

Solve these simultaneous equations graphically

x = ... y = ...

Q1: x = 6, y = 8 Q2: x = 4, y = 5 Q3: x = 8, y = 2
Q4: x = 8, y = 10 Q5: x = 12, y = 3 Q6: x = 2, y = 6