1.

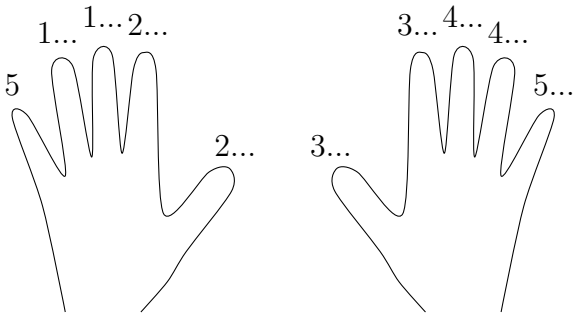

Some people like to use their fingers and thumbs to count on in multiples of 5.

Complete $3 \times 5 = ...$

2.

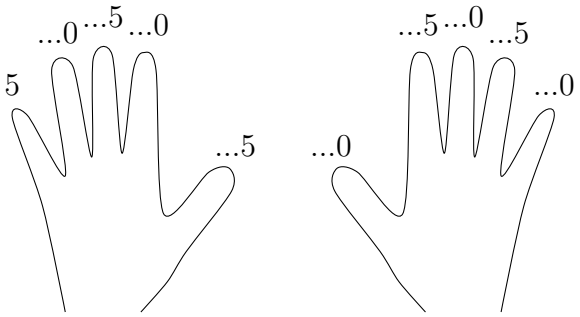

Some people like to use their fingers and thumbs to count on in multiples of 5.

Complete $4 \times 5 = ...$

3.

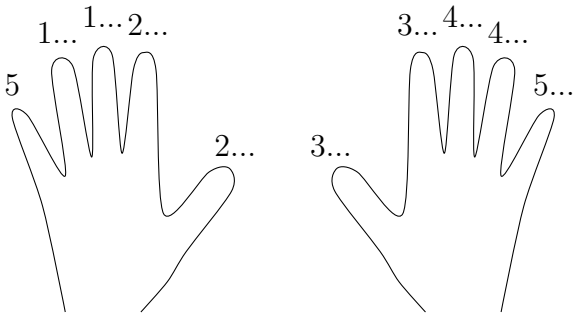

Some people like to use their fingers and thumbs to count on in multiples of 5.

Complete $8 \times 5 = ...$

4.

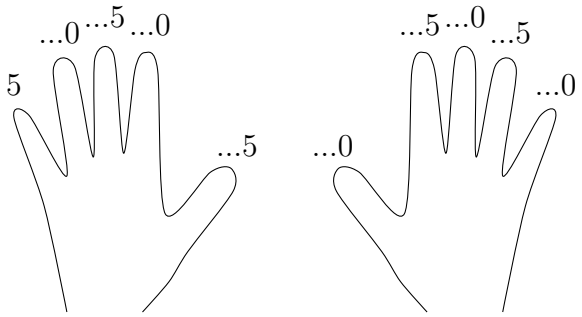

Some people like to use their fingers and thumbs to count on in multiples of 5.

Complete $10 \times 5 = ...$

Answers

1. 15
2. 20
3. 40
4. 50