1. (i) The teacher says write down the coordinate of A.

Khaleesi wrote (-1, -3)

Liberty wrote (-3, -1)

Who is correct?

(i) .....

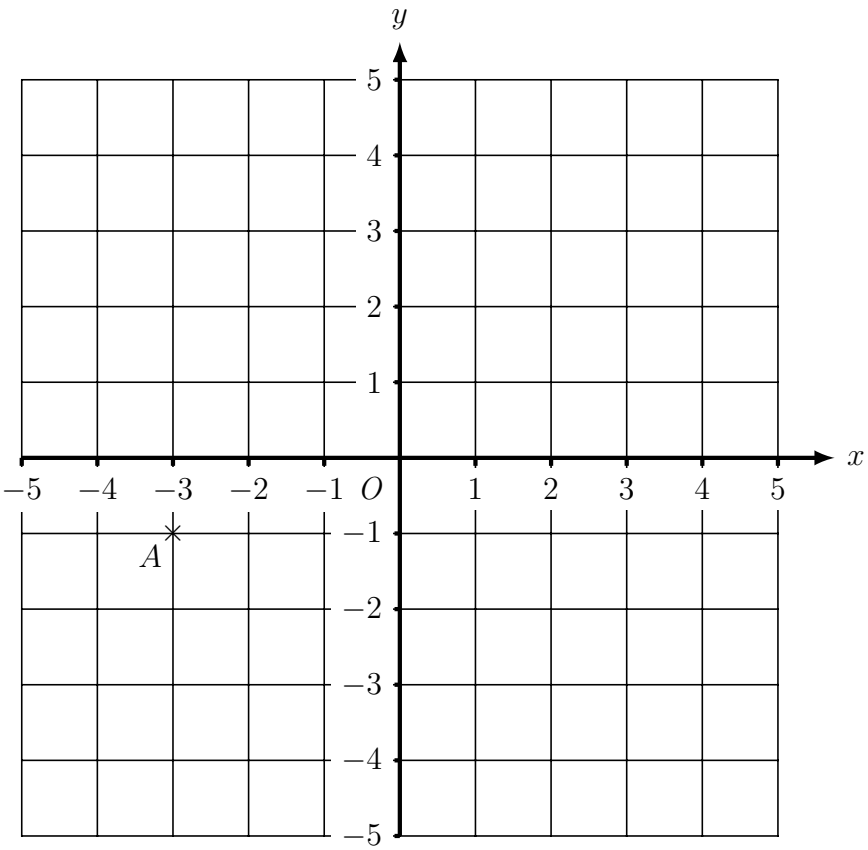

(ii) On the grid, mark with a cross (×) the point (-4, -3) and label it B

2. (i) The teacher says write down the coordinate of C.

Fenuku wrote (-4, -1)

Ganya wrote (-1, -4)

Who is correct?

(i) .....

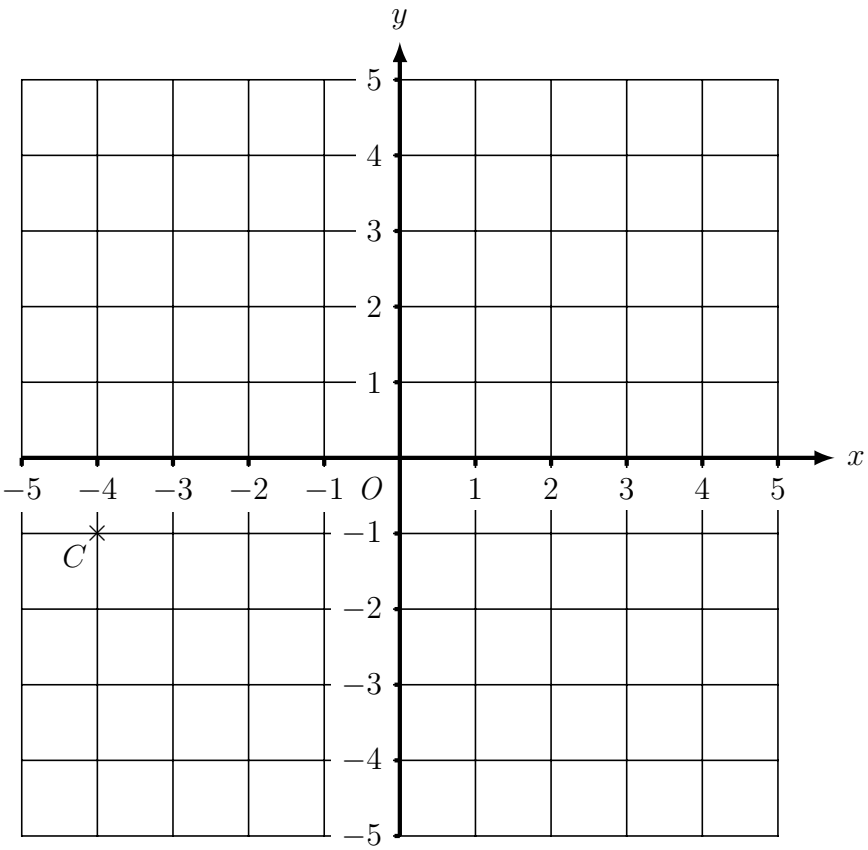

(ii) On the grid, mark with a cross (×) the point (-2, -3) and label it D

3.

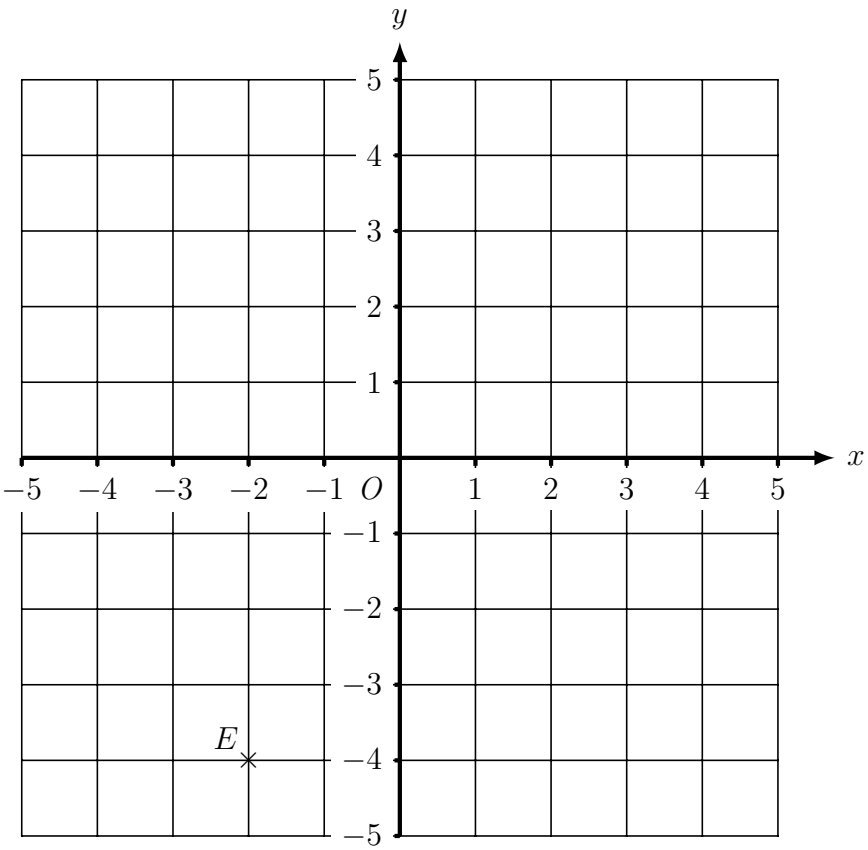

(i) The teacher says write down the coordinate of E.

Lola wrote (-2, -4)

Manha wrote (-4, -2)

Who is correct?

(i) .....

(ii) On the grid, mark with a cross (×) the point (-3, -1) and label it F

4. (i) The teacher says write down the coordinate of G.

Braxton wrote (-1, -2)

Darius wrote (-2, -1)

Who is correct?

(i) .....

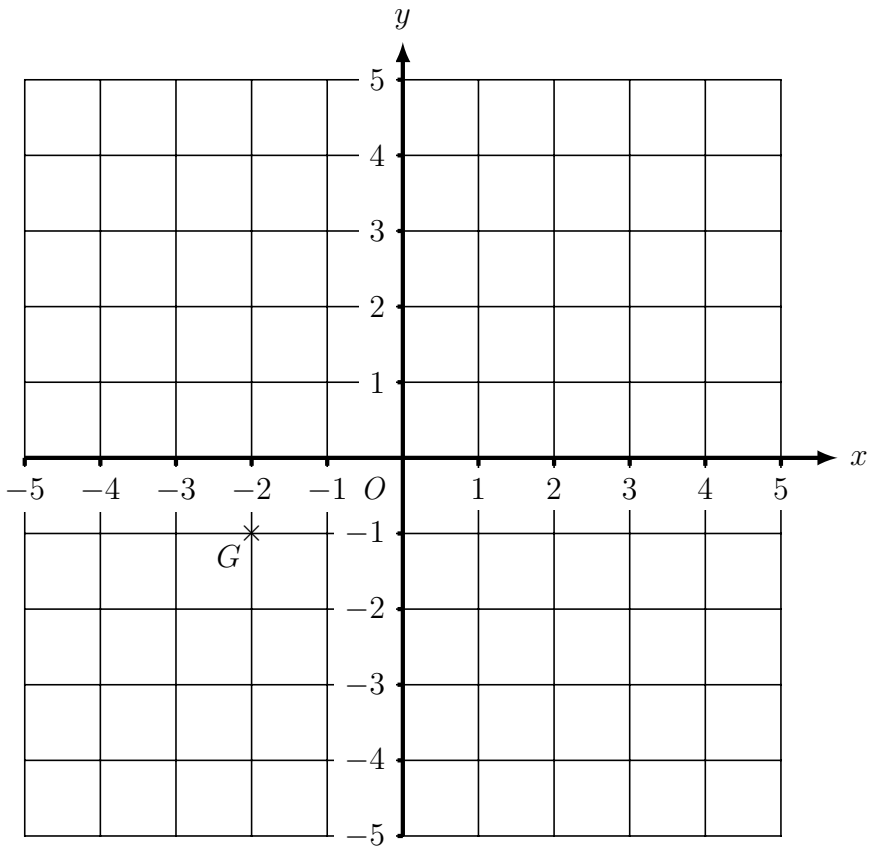

(ii) On the grid, mark with a cross (×) the point (-1, -4) and label it H

Answers

1.

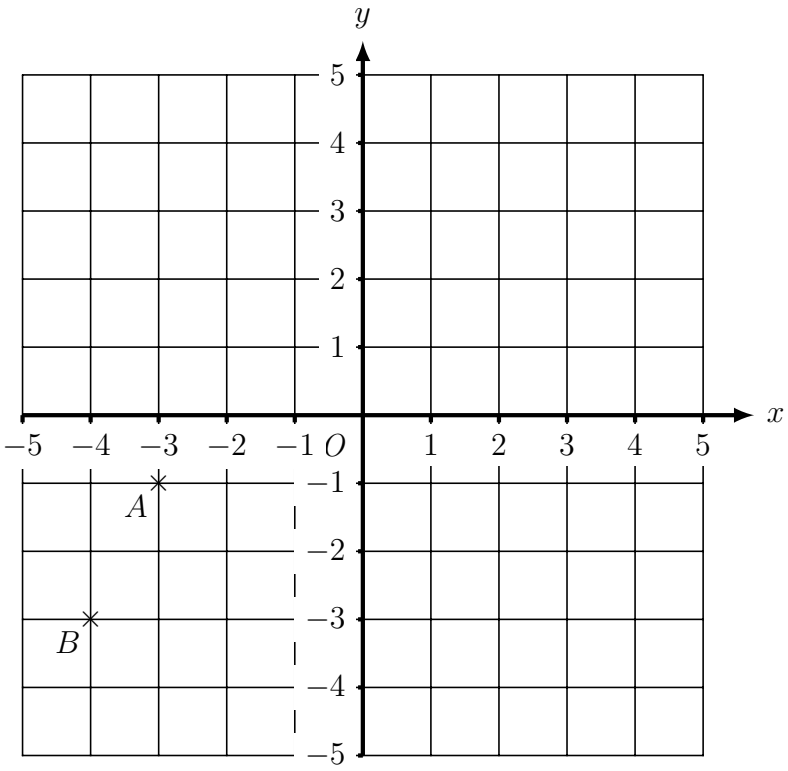

(i) Liberty (ii) (-4, -3) plotted

Khaleesi wrote (-1, -3)

Liberty wrote (-3, -1)

(-4, -3) is B

2.

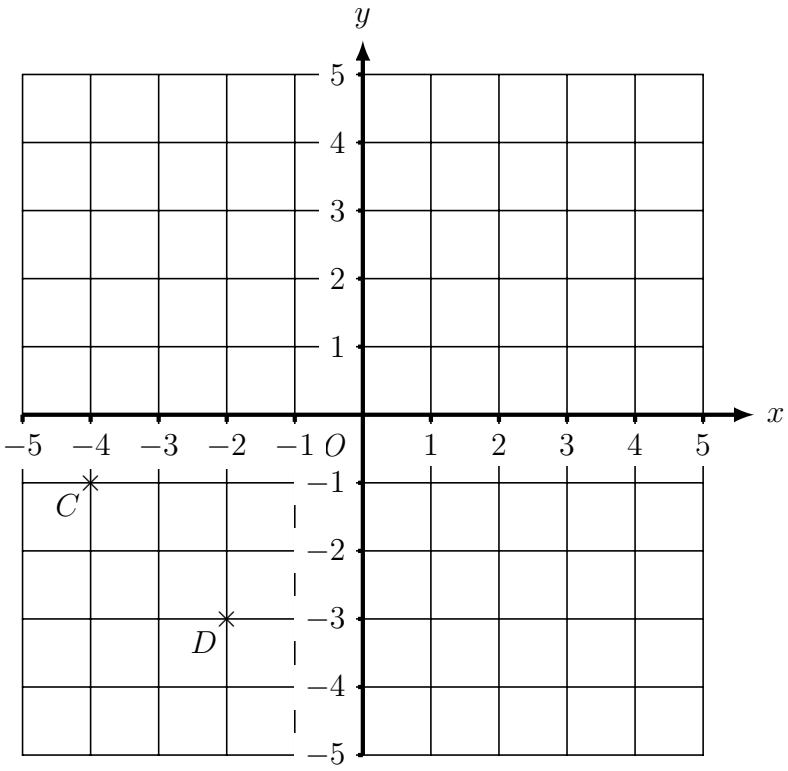

(i) Fenuku (ii) (-2, -3) plotted

Fenuku wrote (-4, -1)

Ganya wrote (-1, -4)

(-2, -3) is D

3.

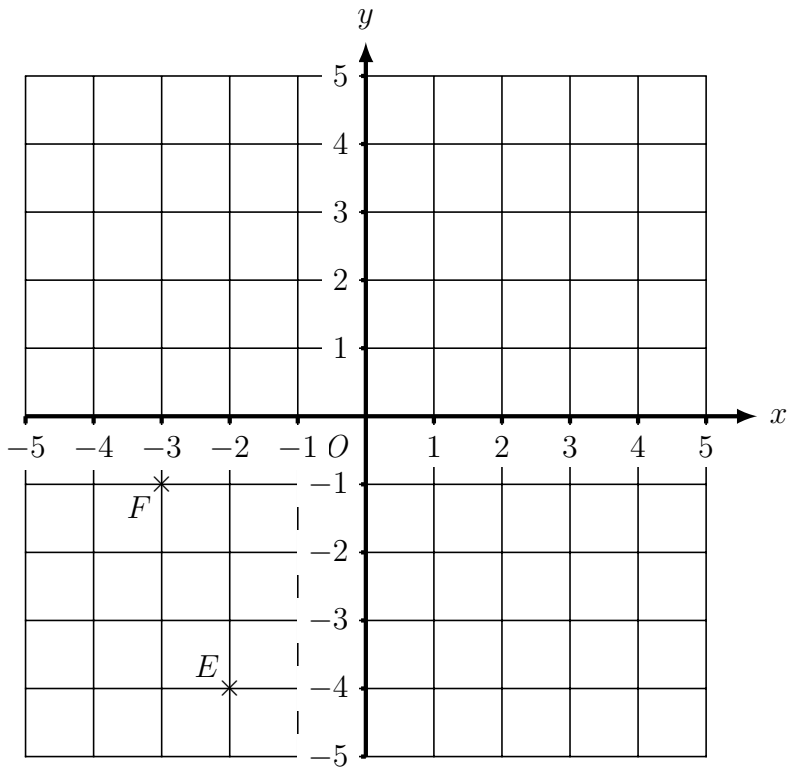

(i) Lola (ii) (-3, -1) plotted

Lola wrote (-2, -4)

Manha wrote (-4, -2)

(-3, -1) is F

4.

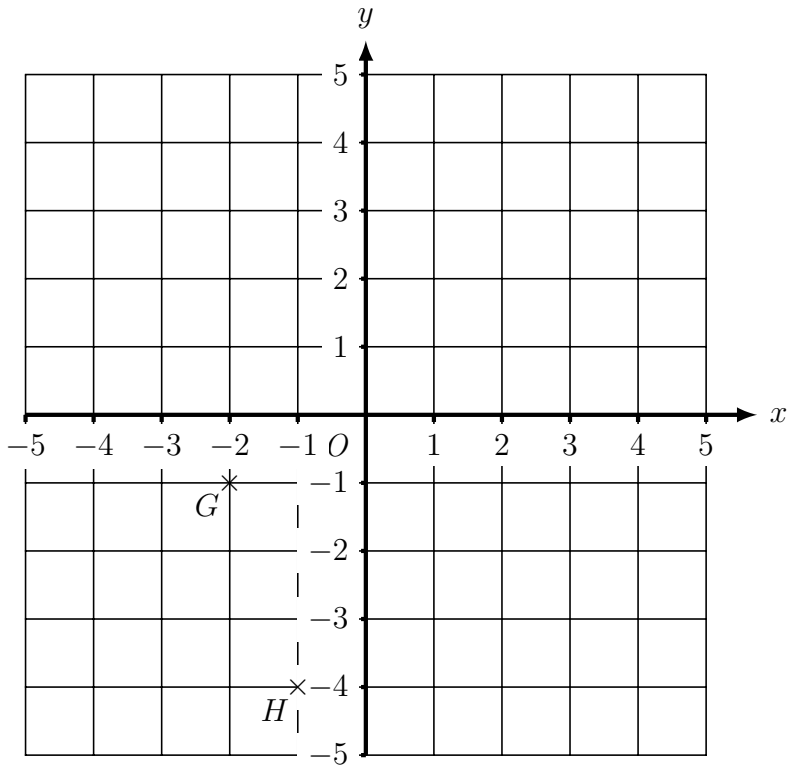

(i) Darius (ii) (-1, -4) plotted

Braxton wrote (-1, -2)

Darius wrote (-2, -1)

(-1, -4) is H