1.

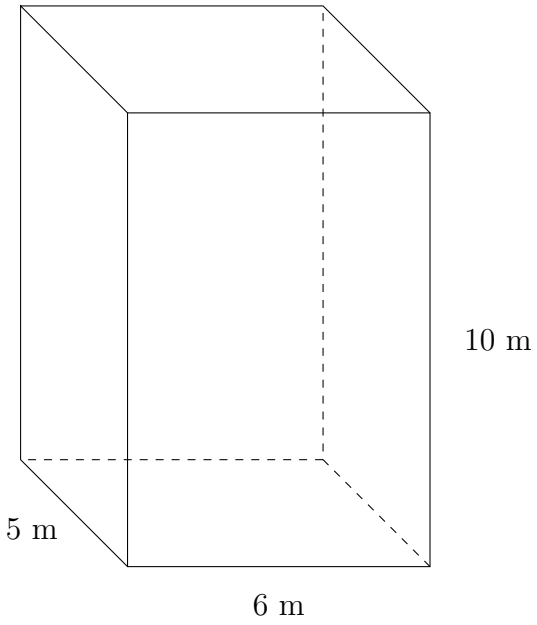

Diagram NOT accurately drawn

This diagram shows a cuboid.

Work out the volume of the cuboid.

..... m^3

2.

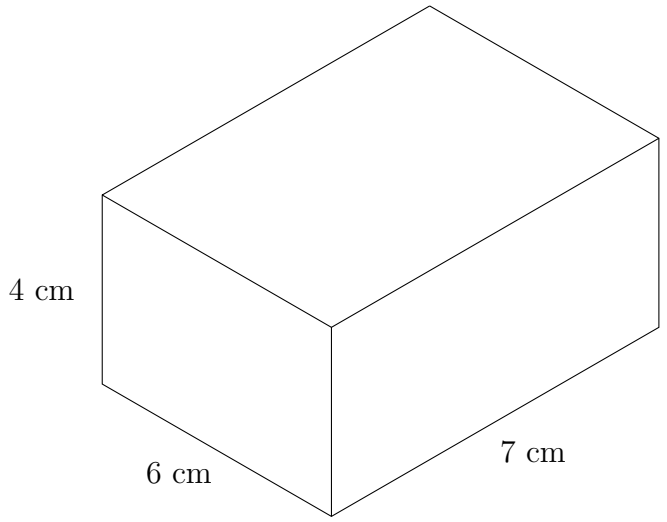

Diagram NOT accurately drawn

This diagram shows a cuboid.

Work out the volume of the cuboid.

..... cm^3

3.

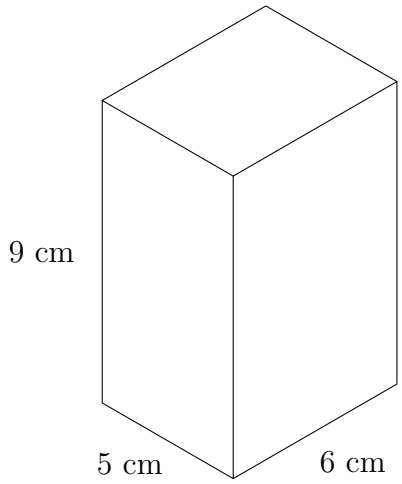

Diagram NOT accurately drawn

This diagram shows a cuboid.

Work out the volume of the cuboid.

..... cm^3

4.

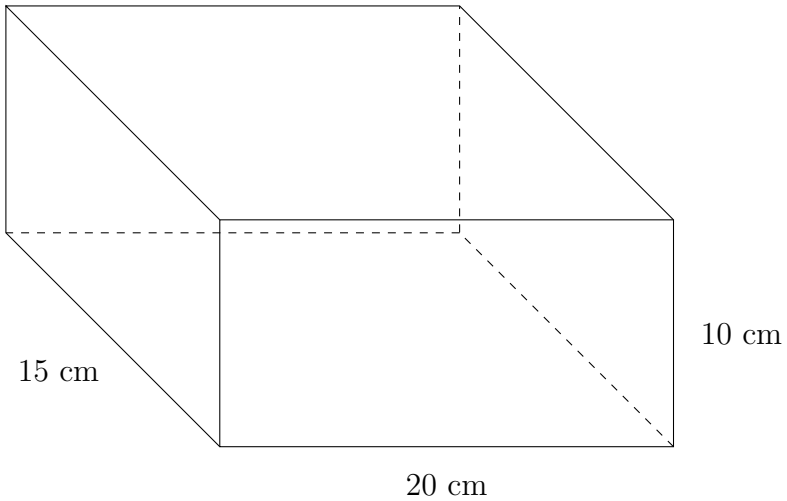

Diagram NOT accurately drawn

This diagram shows a cuboid.

Work out the volume of the cuboid.

..... cm^3

Answers

1. 300 m^3
2. 168 cm^3
3. 270 cm^3
4. 3000 cm^3