1.

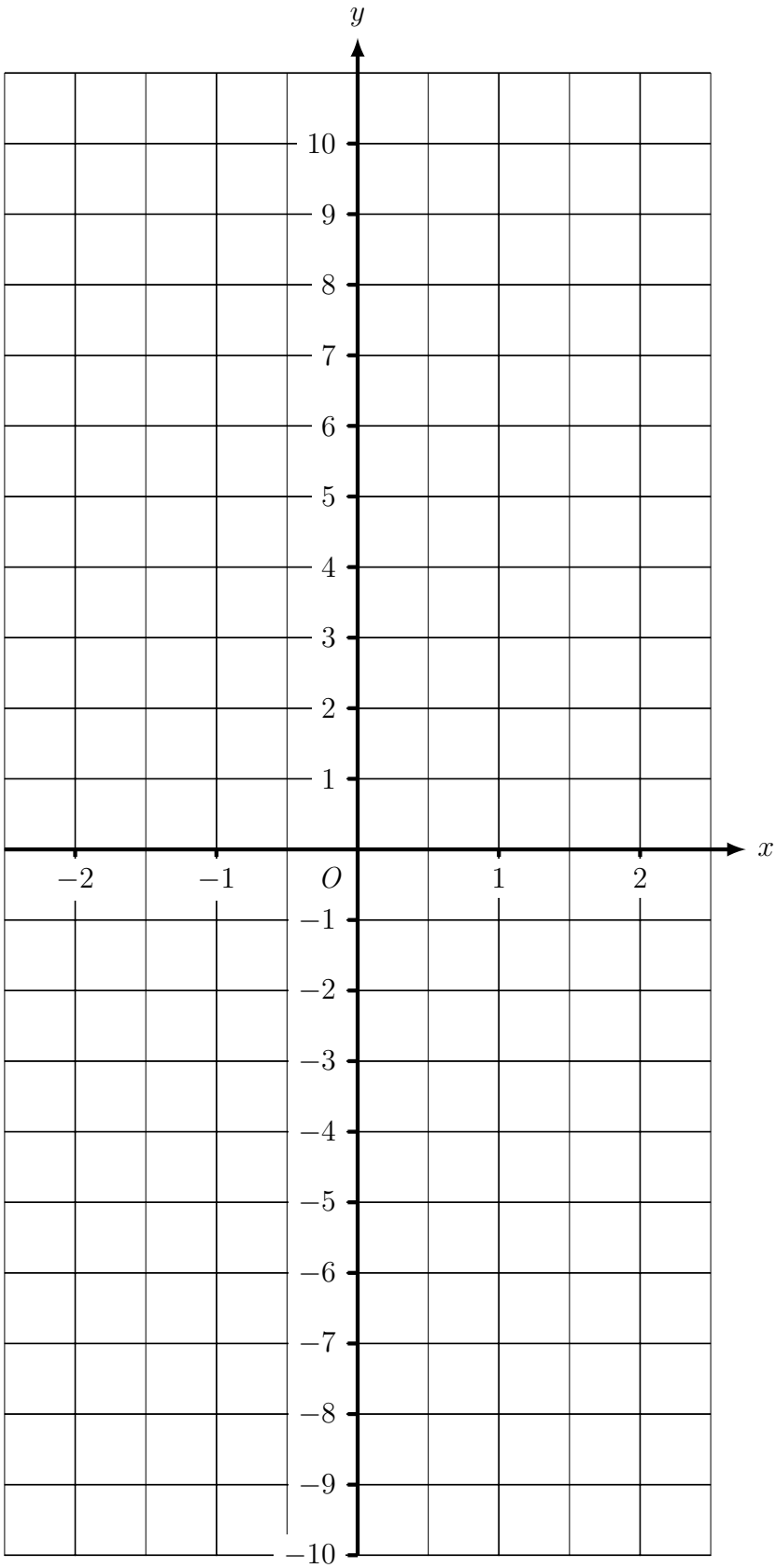

On the grid, draw the line y = 3x - 1, for values of x from -2 to 2.

2.

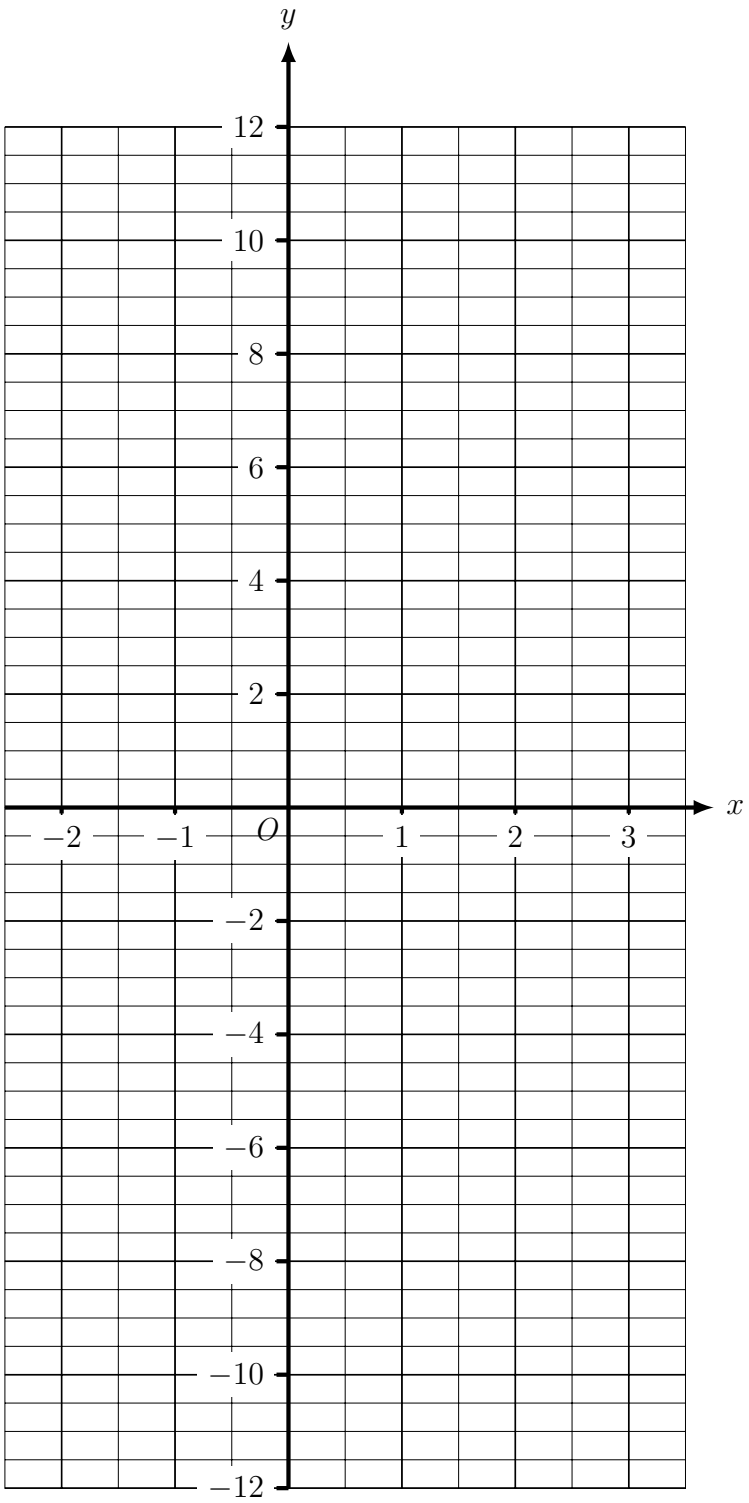

On the grid, draw the line y = 4x - 3, for values of x from -2 to 3.

3.

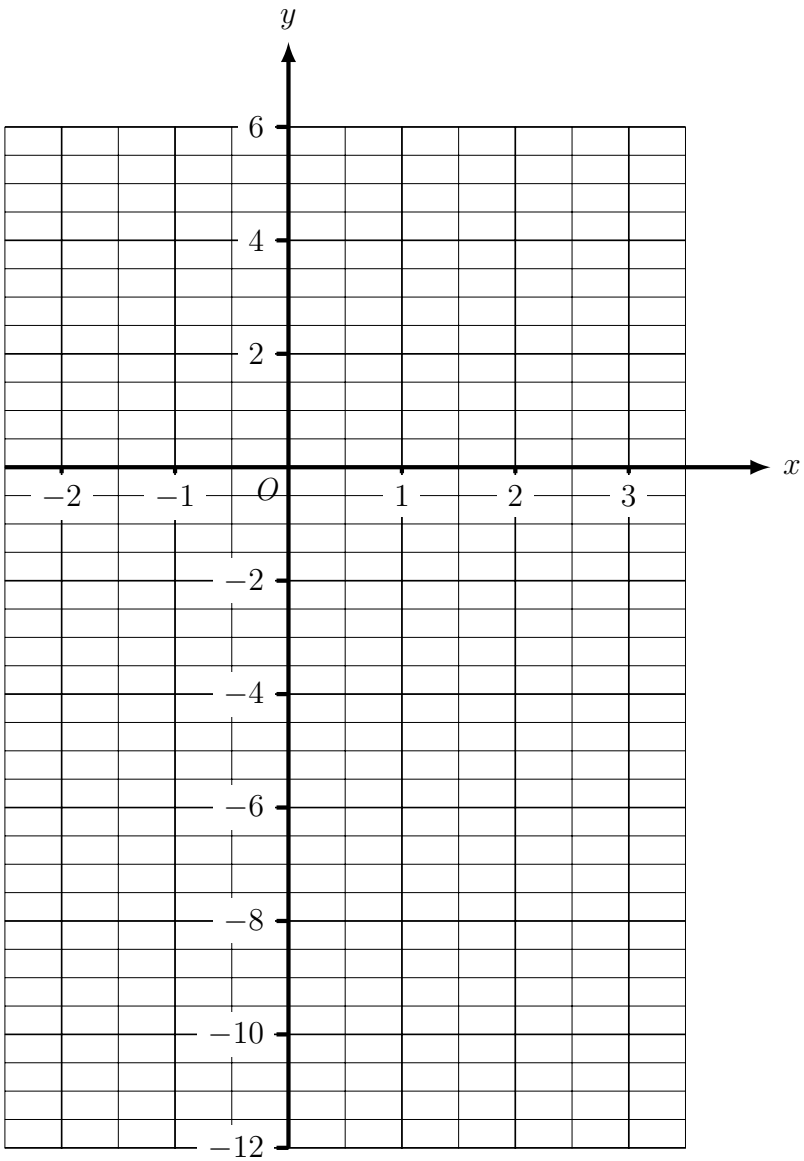

On the grid, draw the line y = 3x - 6, for values of x from -2 to 3.

Answers

1. Line y = 3x - 1 drawn from (-2, -7) to (2, 5)
2. Line y = 4x - 3 drawn from (-2, -11) to (3, 9)
3. Line y = 3x - 6 drawn from (-2, -12) to (3, 3)