1. (a) Complete the table of values for y = 2x + 3

Hint (a) continue this sequence →

x	-2	-1	0	1	2	3
y	-1	1	3	5		
	×	×	×	↑	↑	↑

Hint (b) ignore the 0 and negatives, . . . plot the easiest points first

(b)

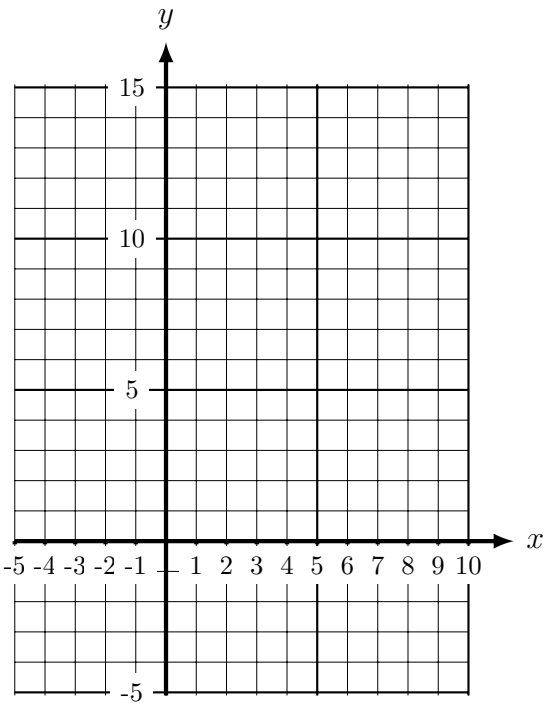

On the grid, draw the line y = 2x + 3, for values of x from -2 to 3.

2. (a) Complete the table of values for y = 3x + 4

Hint (a) continue this sequence →

x	-2	-1	0	1	2	3
y	-2	1	4	7		
	×	×	×	↑	↑	↑

Hint (b) ignore the 0 and negatives, . . . plot the easiest points first

(b)

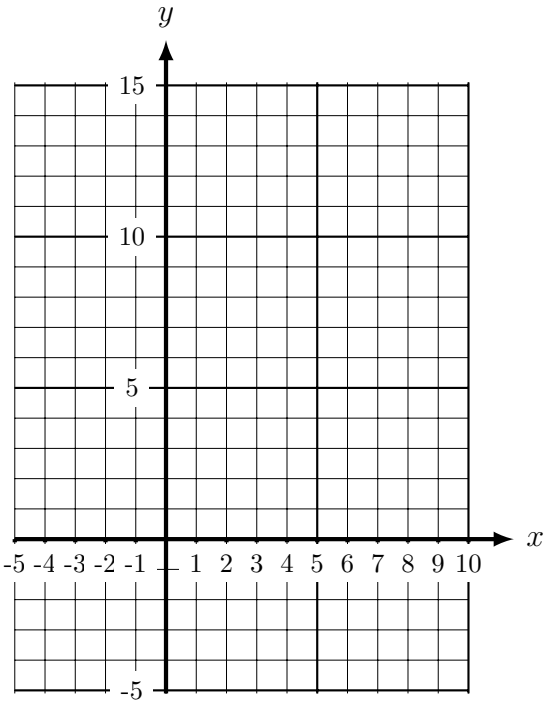

On the grid, draw the line y = 3x + 4, for values of x from -2 to 3.

3. (a) Complete the table of values for y = 6x - 4

Hint (a) continue this sequence →

x	-1	0	1	2	3	4
y	-10	-4	2	8	14	
	×	×	↑	↑	↑	↑

Hint (b) ignore the 0 and negatives, . . . plot the easiest points first

(b)

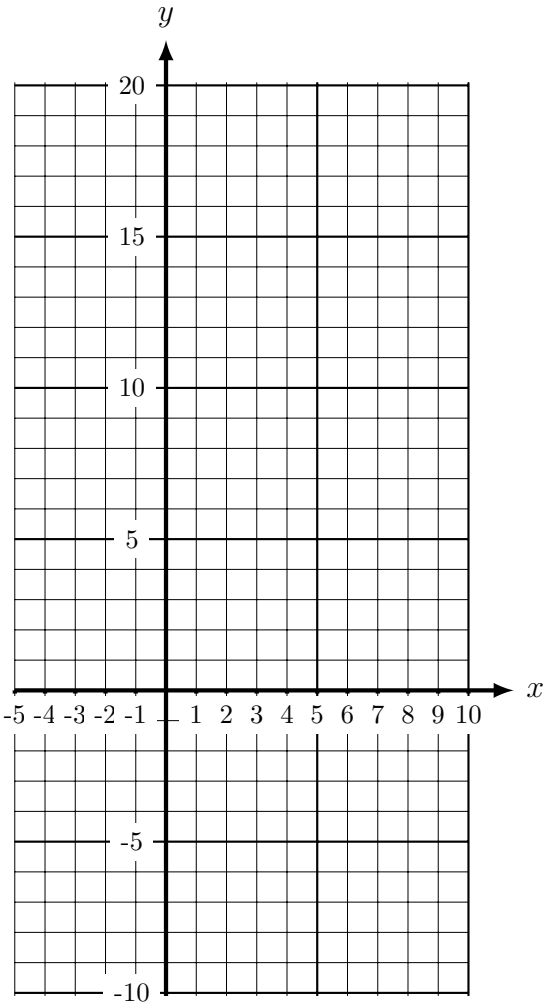

On the grid, draw the line y = 6x - 4, for values of x from -1 to 4.

Answers

1. (a) 7, 9
   (b) line y = 2x + 3 from (-2, -1) to (3, 9)
2. (a) 10, 13
   (b) line y = 3x + 4 from (-2, -2) to (3, 13)
3. (a) 20
   (b) line y = 6x - 4 from (-1, -10) to (4, 20)