1. Eli want to draw the line y = -3

   Help Eli by filling in **one** of these tables

x	1	2	3
y			

or

x			
y	1	2	3

2. (i) Complete this table for the line y = x (ii) Complete this table for the line y = - x

x	1	2	3
y			

and

x	1	2	3
y			

3. Falak want to draw the line x = 6

   Help Falak by filling in **one** of these tables

x	1	2	3
y			

or

x			
y	1	2	3

---

algebraGraph (7) answers: Q1 (i) 1st table y = -3, -3, -3 Q2 (i) 1, 2, 3 and (ii) -1, -2, -3

Q3 2nd table x = 6, 6, 6 Q4 (i) 2nd table x = -5, -5, -5 Q5 5, 4, 3 Q6 8, 7, 6

---

1. Eli want to draw the line y = -3

   Help Eli by filling in **one** of these tables

x	1	2	3
y			

or

x			
y	1	2	3

2. (i) Complete this table for the line y = x (ii) Complete this table for the line y = - x

x	1	2	3
y			

and

x	1	2	3
y			

3. Falak want to draw the line x = 6

   Help Falak by filling in **one** of these tables

x	1	2	3
y			

or

x			
y	1	2	3

4. Dua want to draw the line x = -5

   (i) Help Dua by filling in **one** of these tables

x	1	2	3
y			

or

x			
y	1	2	3

5. Complete this table for the line x + y = 6

x	1	2	3
y			

6. Complete this table for the line x + y = 9

x	1	2	3
y			

4. Dua want to draw the line x = -5

   (i) Help Dua by filling in **one** of these tables

x	1	2	3
y			

or

x			
y	1	2	3

5. Complete this table for the line x + y = 6

x	1	2	3
y			

6. Complete this table for the line x + y = 9

x	1	2	3
y			