1.

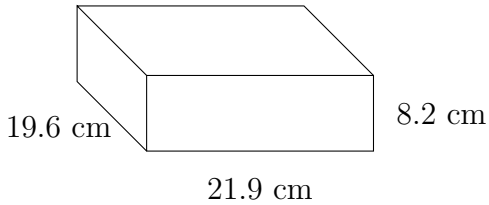

Diagram NOT accurately drawn

This diagram shows a cuboid.

Work out the volume of the cuboid.

Give your answer correct to the nearest 100 cm^3.

..... cm^3

2.

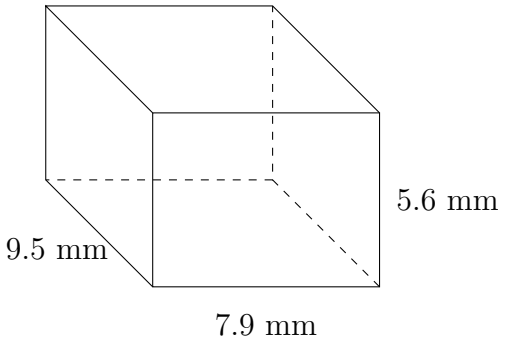

Diagram NOT accurately drawn

This diagram shows a cuboid.

Work out the volume of the cuboid.

Give your answer correct to 1 decimal place.

..... mm^3

3.

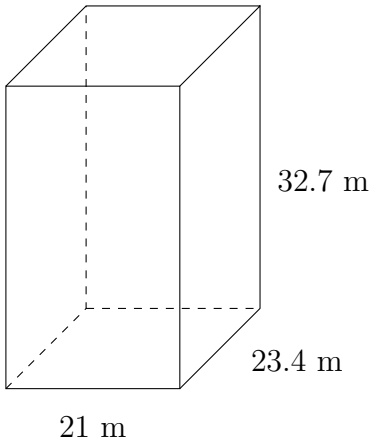

Diagram NOT accurately drawn

This diagram shows a cuboid.

Work out the volume of the cuboid.

Give your answer correct to the nearest metre cubed.

..... m^3

4.

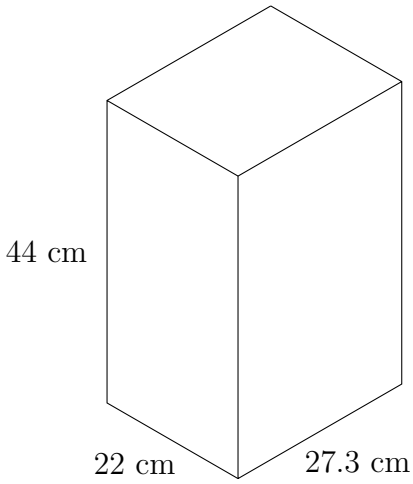

Diagram NOT accurately drawn

This diagram shows a cuboid.

Work out the volume of the cuboid.

Give your answer correct to the nearest 1000 centimetres cubed.

..... cm^3

Answers

1. 3500 cm^3
2. 420.3 mm^3
3. 16 069 m^3
4. 26 000 cm^3