1.

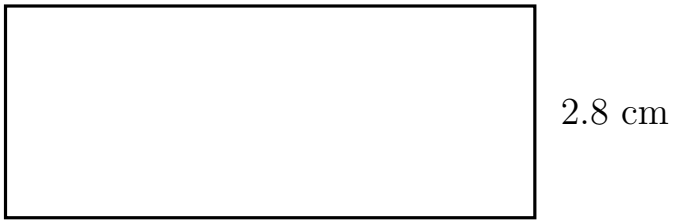

Diagram NOT accurately drawn

Here is a rectangle.

Work out the area of the rectangle.

..... cm^2

2.

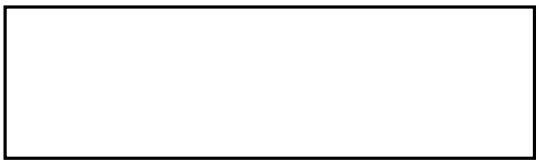

Diagram NOT accurately drawn

Here is diagram of a piece of forest land, which is in the shape of a rectangle.

Work out the area of the forest land.

..... km^2

3.

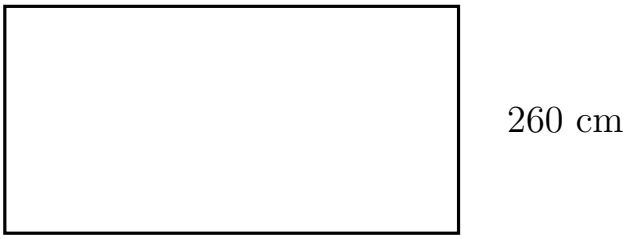

Diagram NOT accurately drawn

Work out the area of this rectangle.

..... cm^2

4.

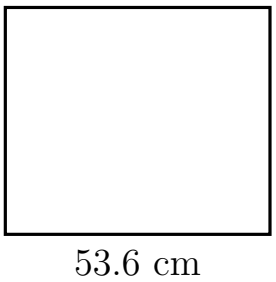

Diagram NOT accurately drawn

Here is a diagram of a fish pond.
The fish pond is in the shape of a rectangle.

Work out the area of the fish pond.

..... cm^2

Answers 1) 18.76 2) 61.23 3) 124 800 4) 3430.4