1. The table shows the manufacturers of cars in a rental company.

Manufacturer	Frequency
BMW	4
Citroen	2
Fiat	8
Ford	6
VW	4

Write down the mode manufacturer.

1. .....

2.

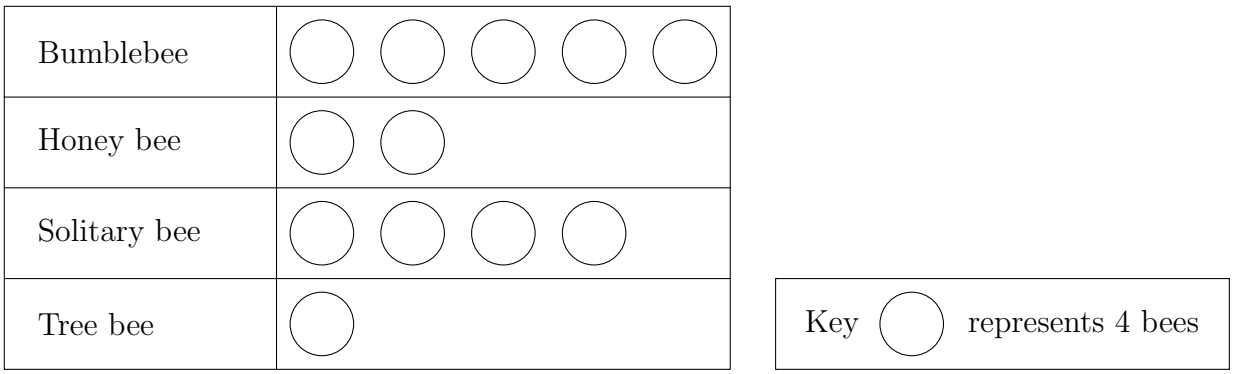

Aya is doing a bee survey in a park.

The pictogram shows information about the number of each type of bee she sees.

Which is the mode bee?

2. .....

3.

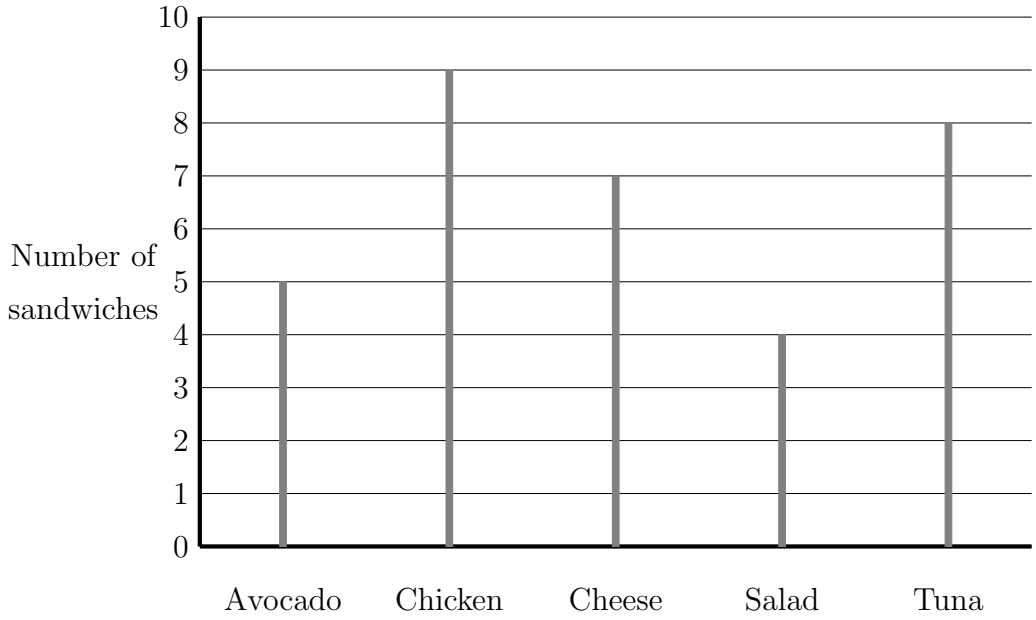

This line graph shows the sandwich filling chosen by some people at a “working lunch”.

Which is the mode sandwich filling?

3. .....

4.

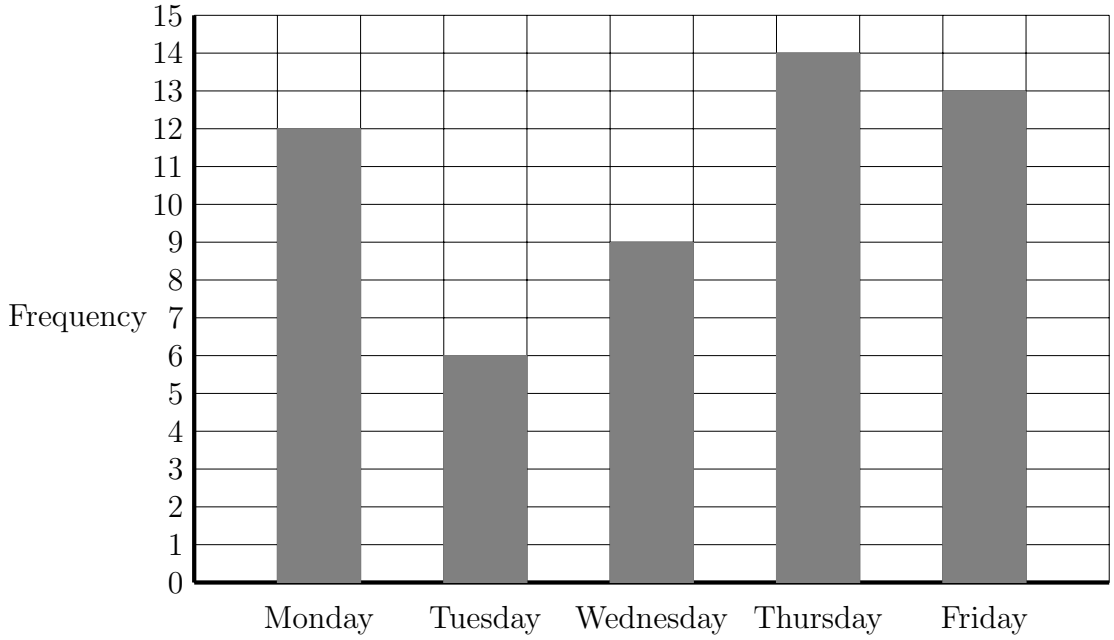

The bar chart gives information about customers booked into a garage last week.

Which day is the mode day.

4. .....

Q1: Fiat

Q2: bumblebee

Q3: chicken

Q4: Thursday