1.

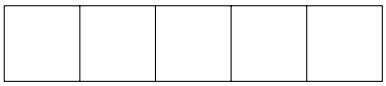

Shade in $\frac{4}{5}$ of this rectangle.

2.

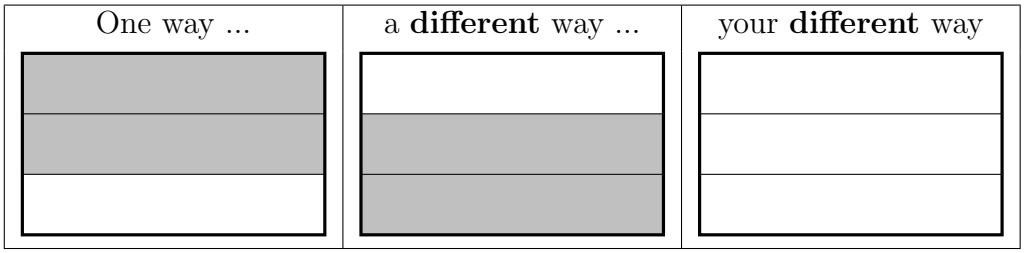

The teacher said "Shade $\frac{2}{3}$ of this shape in **different** ways."

   Here are two **different** ways.

   Complete another **different** way.

3. Part of this shape is shaded.

   (a)

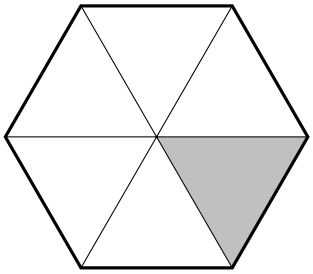

   (b)

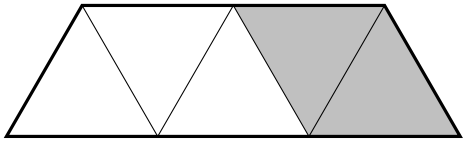

   Write down the fraction of the shape that is shaded.

4.

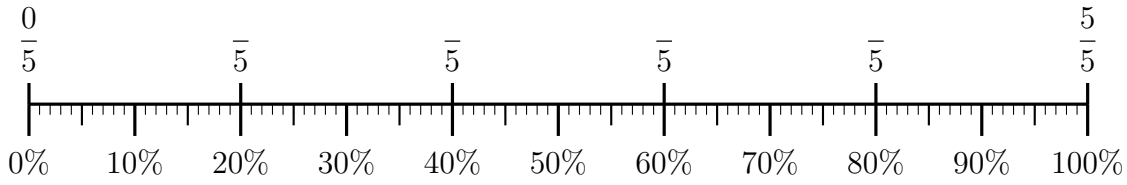

(i) Complete the labels on the number line.

   (ii) Complete $60\% = \frac{\ }{100} = \frac{\ }{5}$

5.

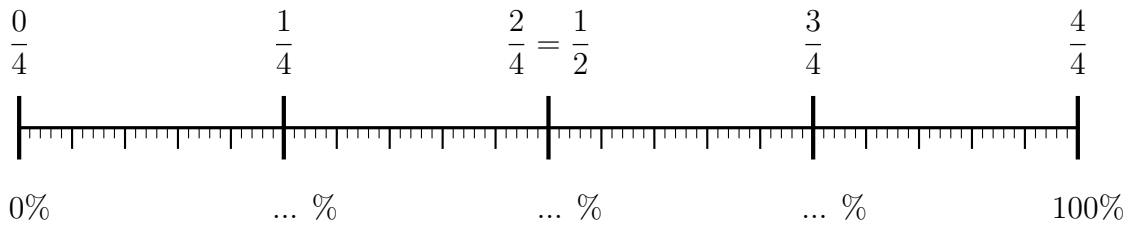

Complete the percentage labels.

6.

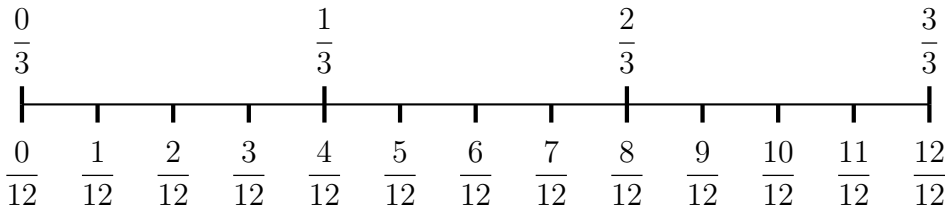

Complete these equivalent fractions

(i) $\frac{2}{3} = \frac{\quad}{12}$ (ii) $\frac{\quad}{3} = \frac{4}{12}$

You may use this number line.

7. (a) Complete $\frac{2}{3} = \frac{\quad}{18}$

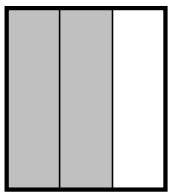

You may use these equivalent fraction diagrams

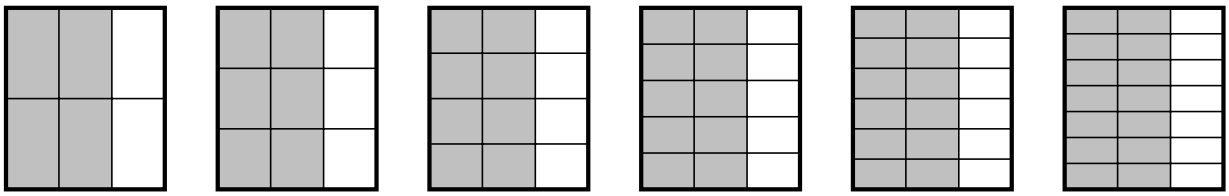

(b)

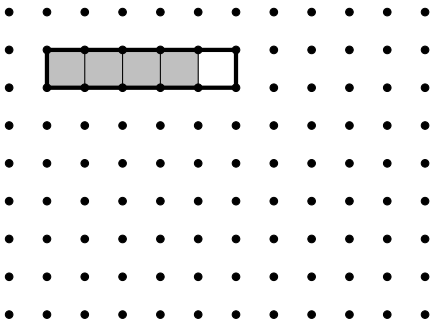

Complete $\frac{4}{5} = \frac{\quad}{15}$

You may draw another fraction on this dotted paper

8.

8. not written yet

9.

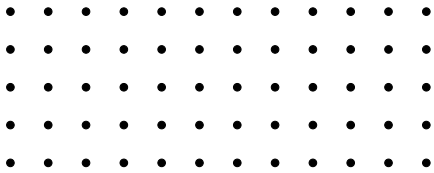

Complete $\frac{2}{3} = \frac{\quad}{12}$

You may use this dotted paper to draw fractions

10. Complete $\frac{3}{5} = \frac{\quad}{20}$

11.

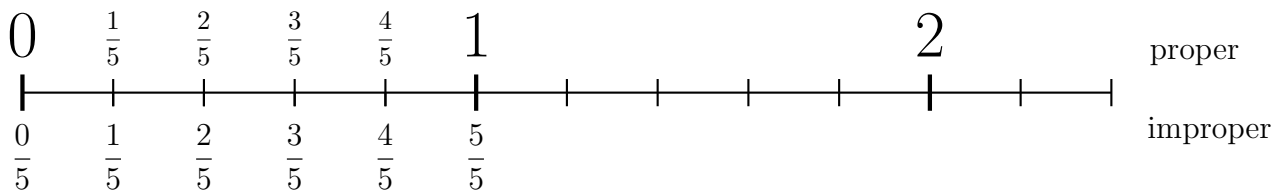

Here is an incomplete number line.

(a) Complete the labels on the number line.

(b) Write $\frac{11}{5}$ as a proper fraction .....

(c) Write $1\frac{2}{5}$ as an improper fraction .....

12.

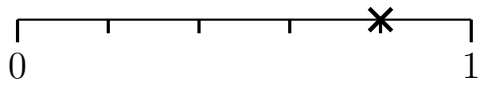

A probability is shown on this probability line with a cross.

Write down the probability shown as a fraction.