1. Complete the labels on each of these probability lines.

(a) $0 = \frac{0}{4}$ $\frac{1}{4}$ .... $\frac{4}{4} = 1$

(b) $0 = \frac{0}{4}$ $\frac{1}{7}$ $\frac{2}{7}$ .... $\frac{}{7} = 1$

(c) $0 = \frac{}{}$ $\frac{1}{}$ $\frac{2}{}$ $\frac{}{} = 1$

....

(d) $0 = \frac{}{}$ $\frac{}{} = 1$

....

(e) Write down the fraction marked with a cross in diagram (d) (e) . . . . . .

---

fractionINTRO (11) Answers Q1 (e) $\frac{5}{6}$, Q2 (a) $\frac{2}{3}$ (b) $\frac{5}{7}$ (c) $\frac{3}{8}$ Q3 $\frac{8}{9}$

---

1. Complete the labels on each of these probability lines.

(a) $0 = \frac{0}{4}$ $\frac{1}{4}$ .... $\frac{4}{4} = 1$

(b) $0 = \frac{0}{4}$ $\frac{1}{7}$ $\frac{2}{7}$ .... $\frac{}{7} = 1$

(c) $0 = \frac{}{}$ $\frac{1}{}$ $\frac{2}{}$ $\frac{}{} = 1$

....

(d) $0 = \frac{}{}$ $\frac{}{} = 1$

....

(e) Write down the fraction marked with a cross in diagram (d) (e) . . . . . .

2. Write down the probability the cross shows on these probability lines.

(a)

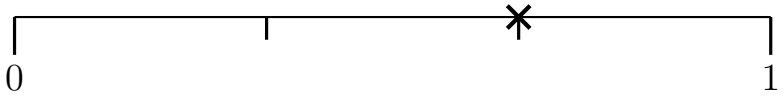

(a) . . . . . .

(b)

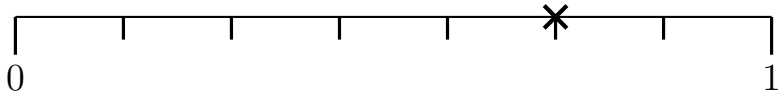

(b) . . . . . .

(c)

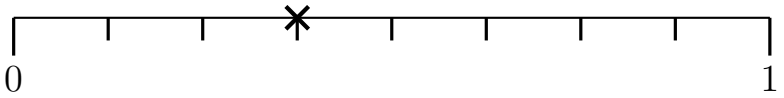

(c) . . . . . .

3.

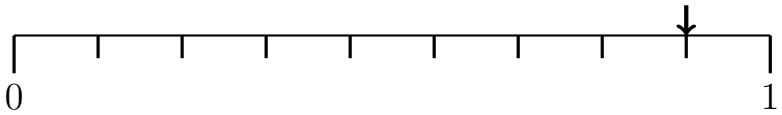

A probability is shown on this probability line with an arrow.

Write down the probability shown as a fraction. (3) . . . . . .

2. Write down the probability the cross shows on these probability lines.

(a)

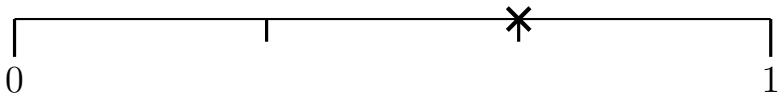

(a) . . . . . .

(b)

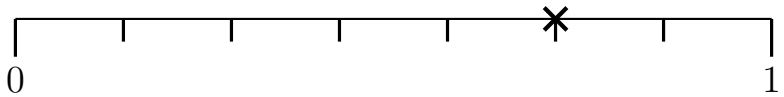

(b) . . . . . .

(c)

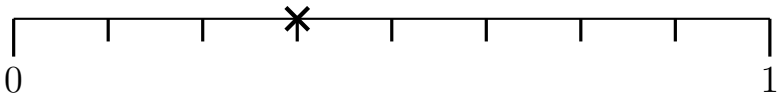

(c) . . . . . .

3.

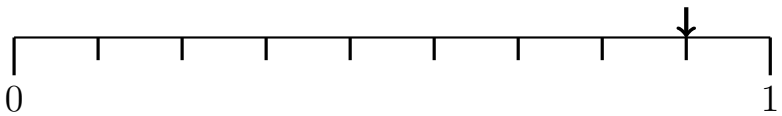

A probability is shown on this probability line with an arrow.

Write down the probability shown as a fraction. (3) . . . . . .