1.

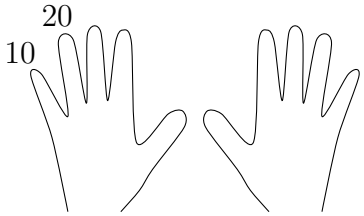

Complete the calculation

$20 \div 10 =$ ...

2.

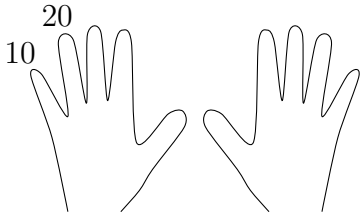

Complete the calculation

$40 \div 10 =$ ...

3.

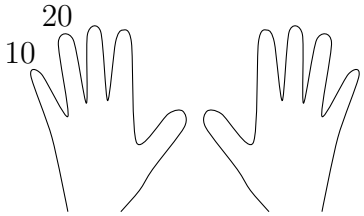

Complete the calculation

$80 \div 10 =$ ...

4.

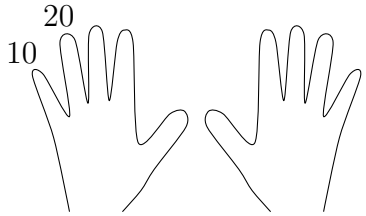

Complete the calculation

$100 \div 10 =$ ...

Answers

1. 2
2. 4
3. 8
4. 10