1. Complete these calculations.

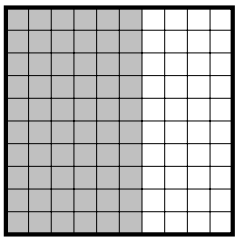

$6 \times 10 = ...$

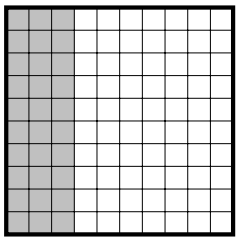

$3 \times 10 = ...$

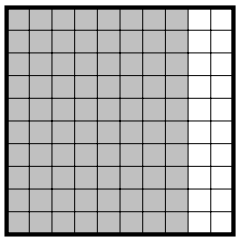

$8 \times 10 = ...$

2. Write down the value of 2×10

2. .....

3. Complete this calculation $9 \times 10 = ...$

4. Write down the value of 7×10

4. .....

Answers

1. 60, 30, 80
2. 20
3. 90
4. 70