1.

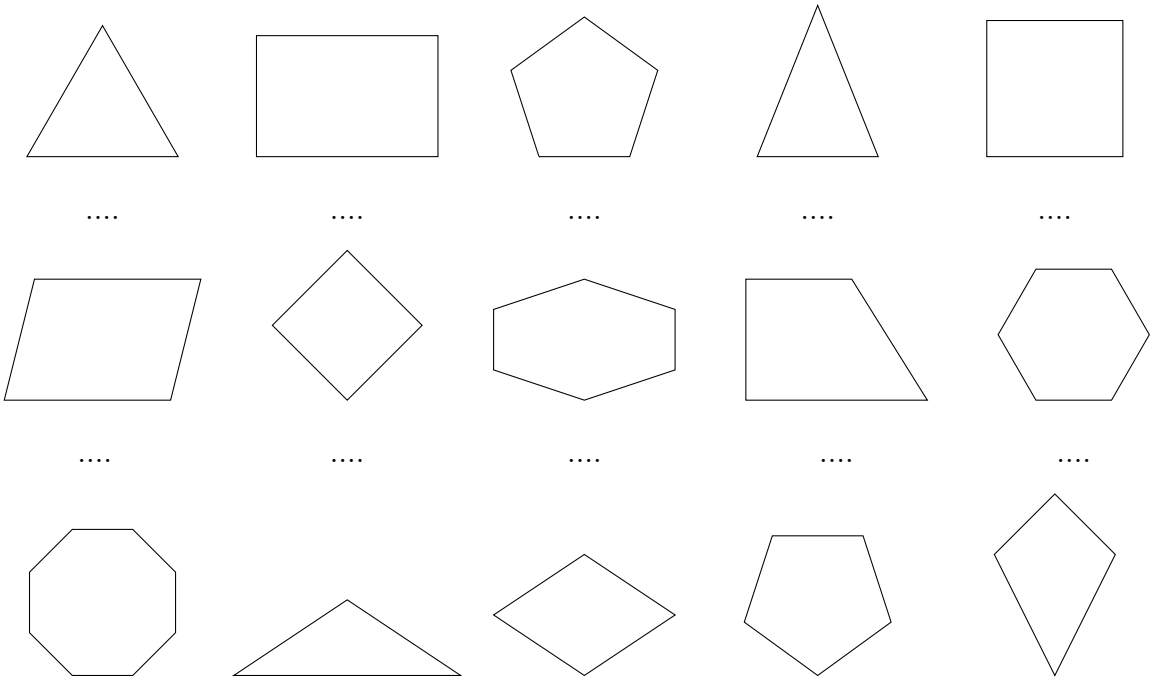

Write down the order of rotational symmetry below these shapes.

	3	2	5	1	4
rotate (5) answers	2	4	2	1	6
	8	1	2	5	1

1.

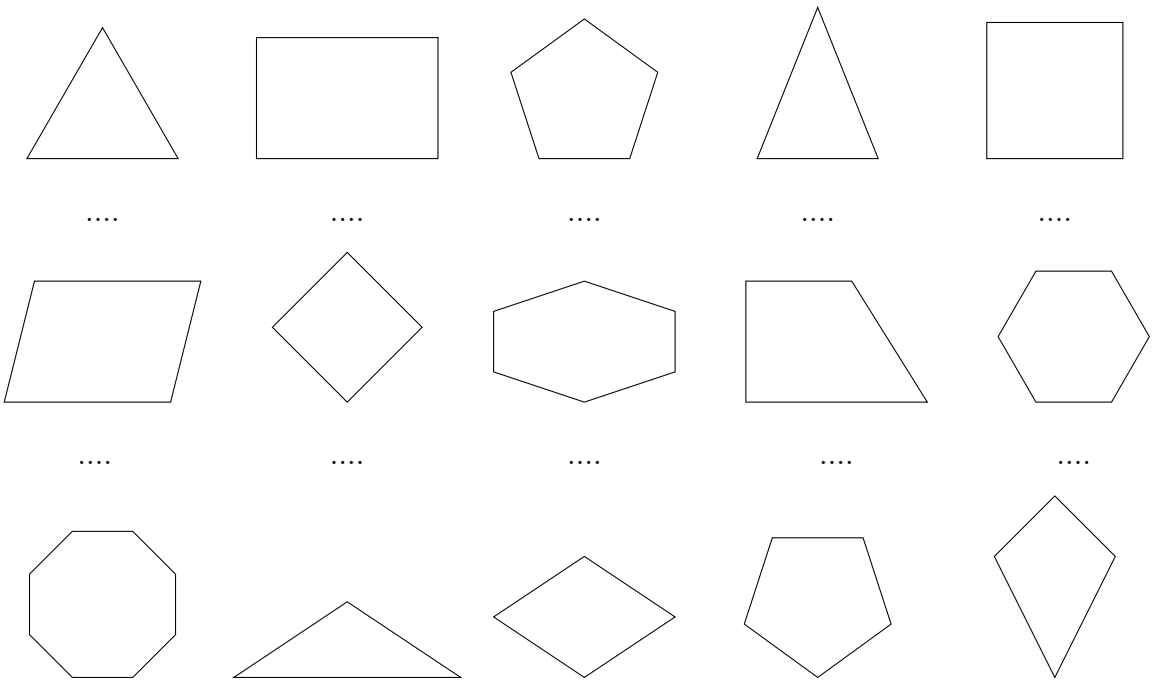

Write down the order of rotational symmetry below these shapes.