1.

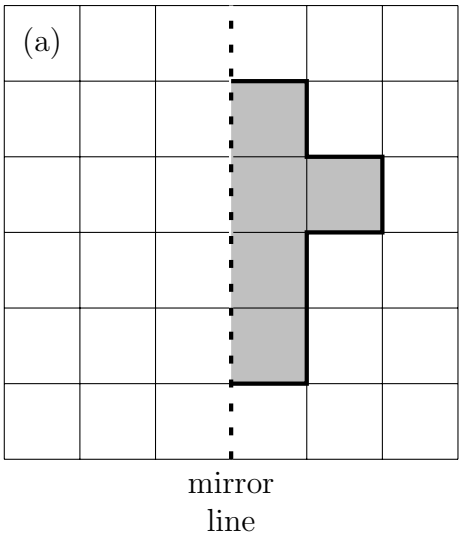

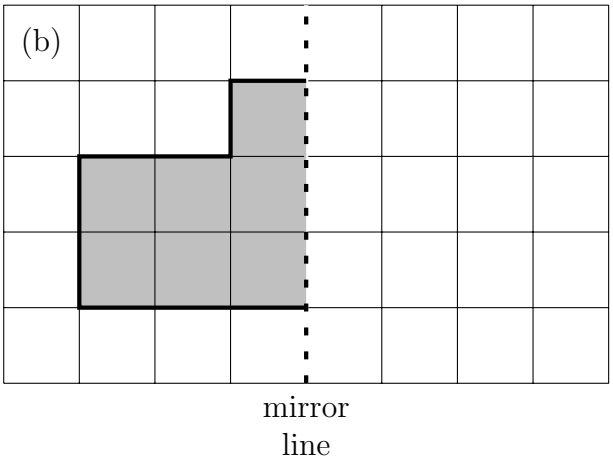

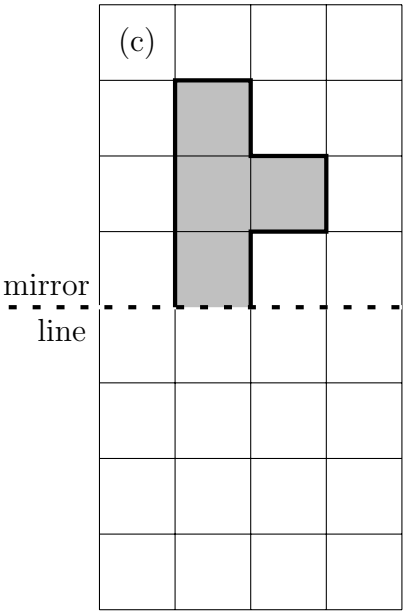

Reflect these shaded shapes in the mirror lines.

2.

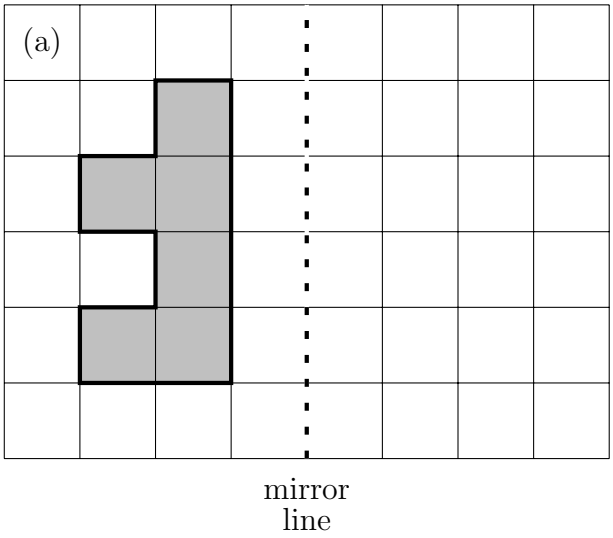

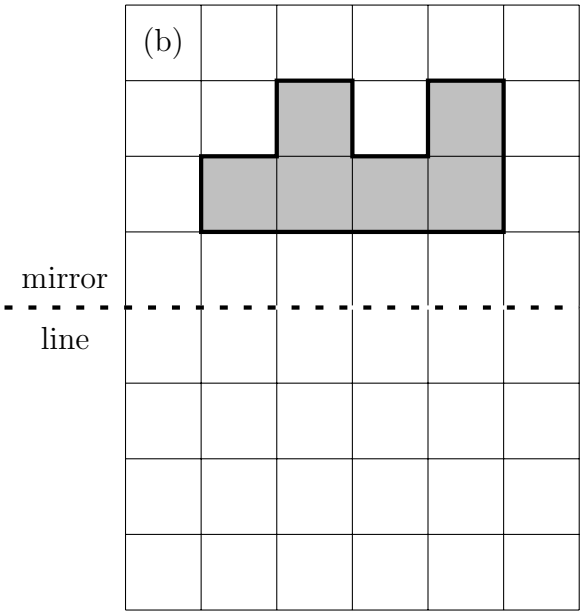

Reflect these shaded shapes in the mirror lines.

To see licence visit http://creativecommons.org/licenses/by-nc-nd/4.0/. SRS Learning Limited

3.

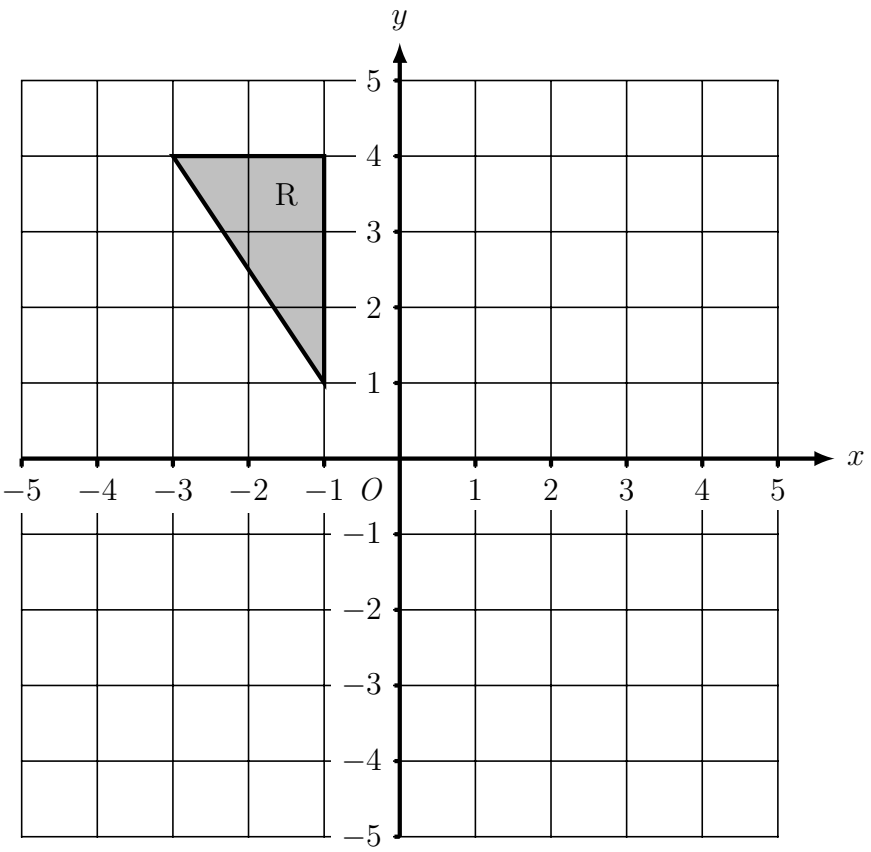

On the grid below, reflect triangle R in the x-axis.

4.

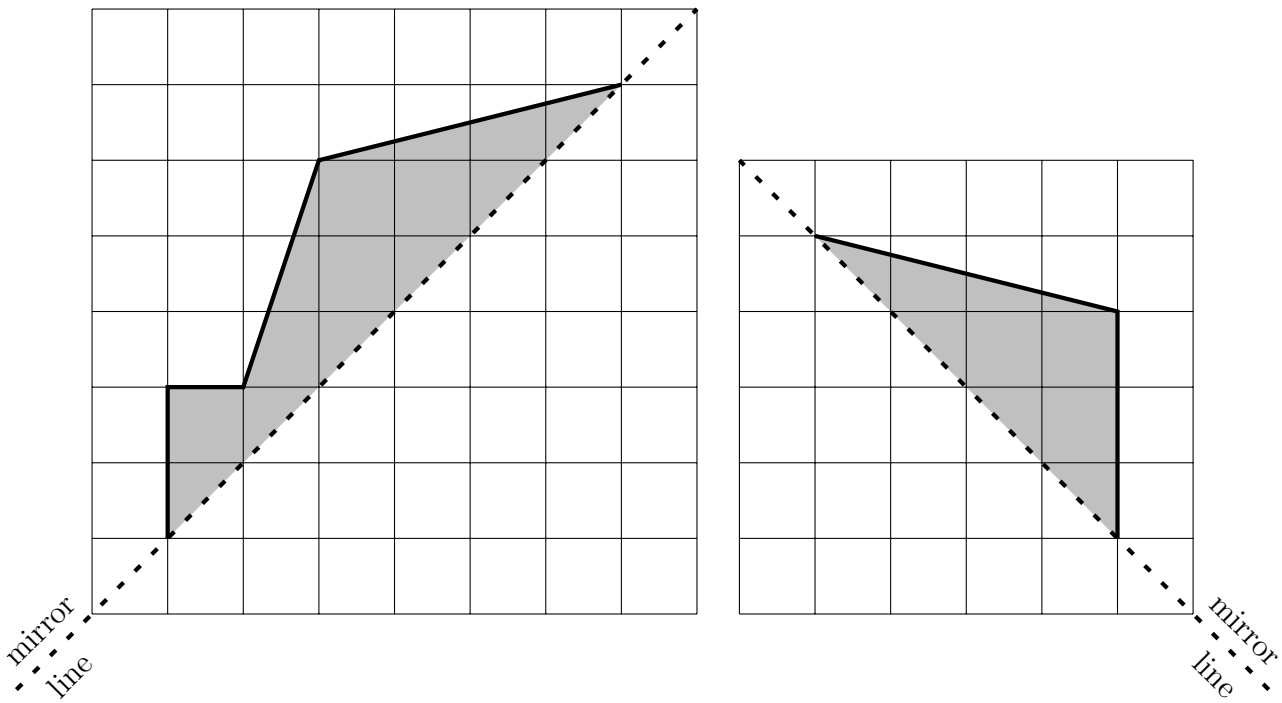

Reflect the shaded shape in the mirror line.

Get your teacher to check your work

Q1 is transformShape 1 Q2 is transformShape 2

Q3 is transformShape 5 Q4 is transformShape 9

To see licence visit http://creativecommons.org/licenses/by-nc-nd/4.0/. SRS Learning Limited